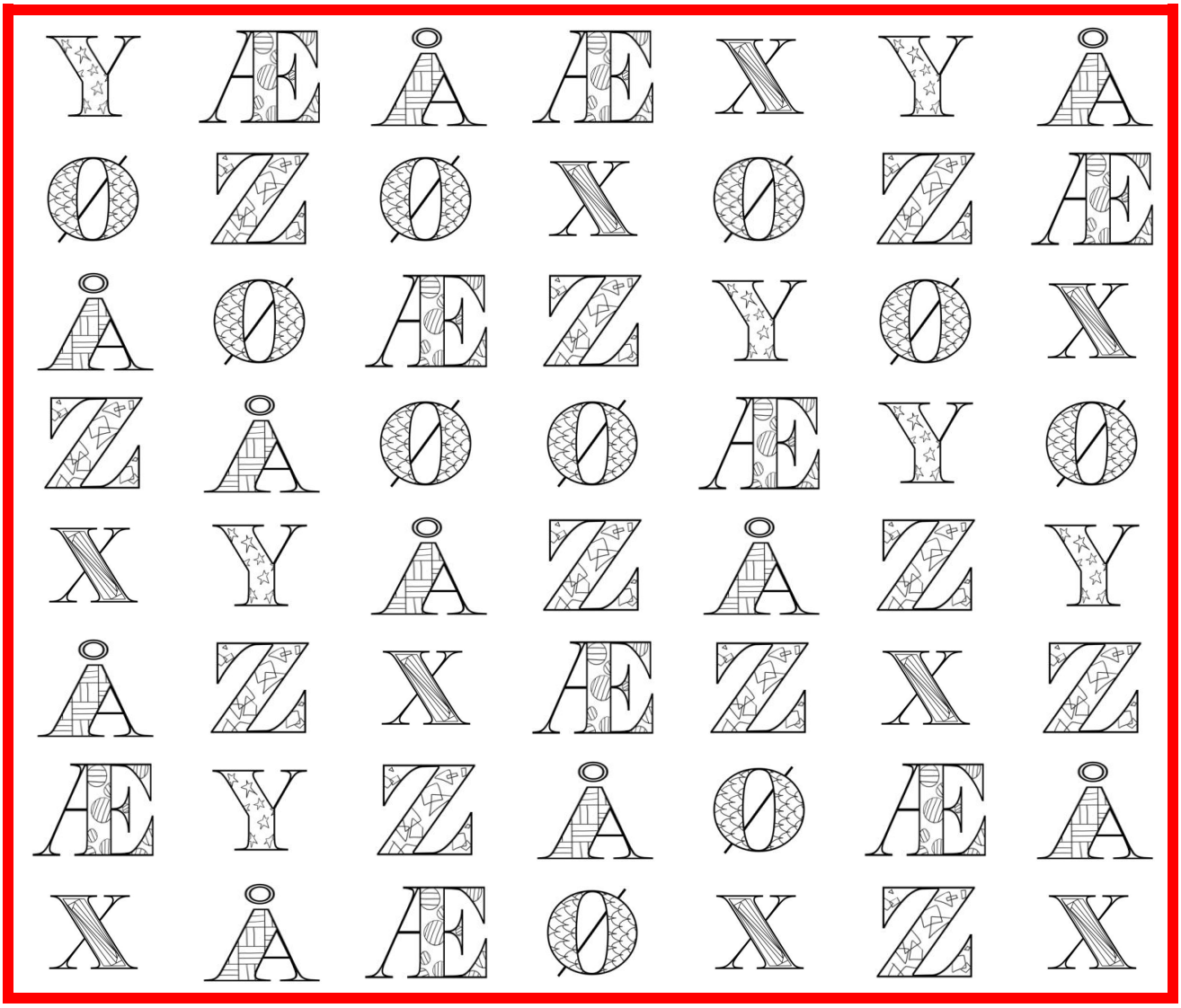

Kan du tælle hvor mange af hver figur?

Skriv det rigtige antal under billederne.

X	Y	Z	Æ	Ø	Å

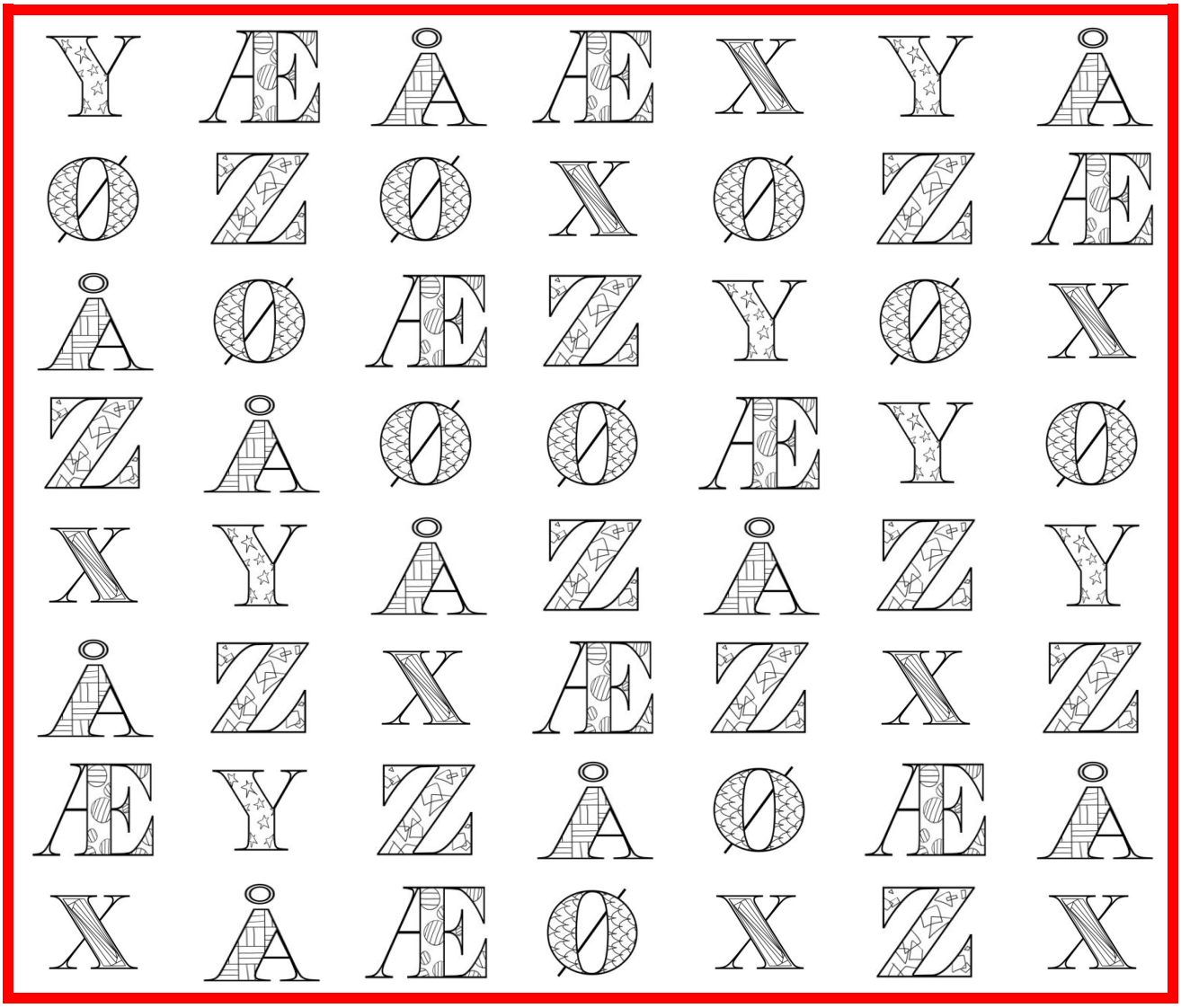

Kan du tælle hvor mange af hver figur? Løsning

Skriv det rigtige antal under billederne.

X	Y	Z	Æ	Ø	Å
10	7	11	9	10	10