Mal det rigtige antal

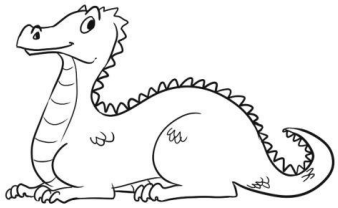

Mal det rigtige antal firkanter i rammen.

8

5

14

7

10

Mal det rigtige antal LØSNING

Mal det rigtige antal firkanter i rammen.

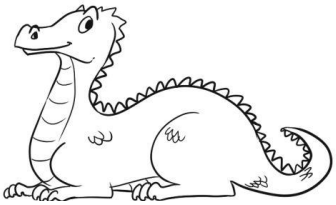

8

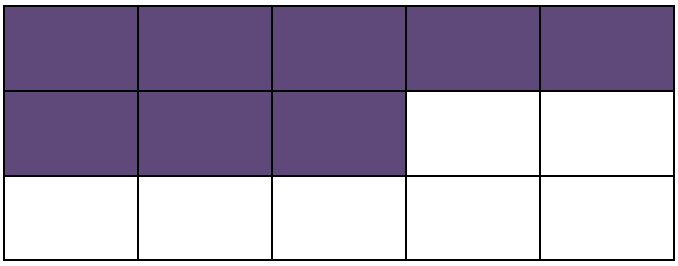

5

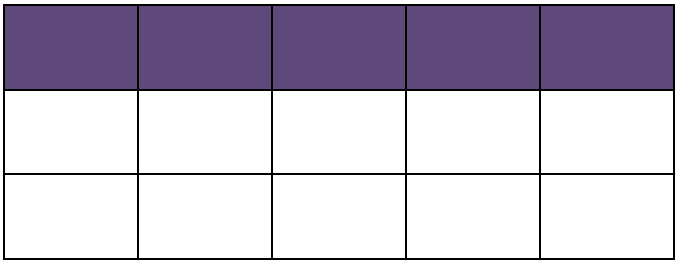

14

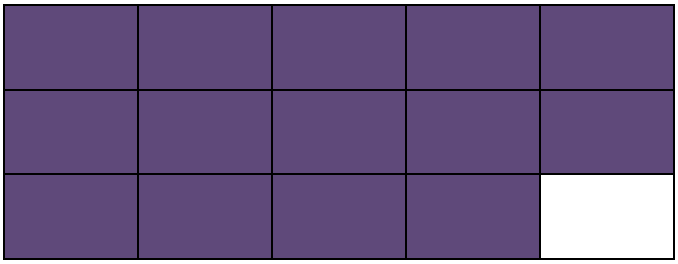

7

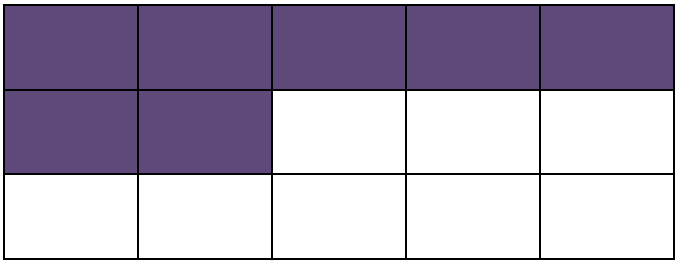

10

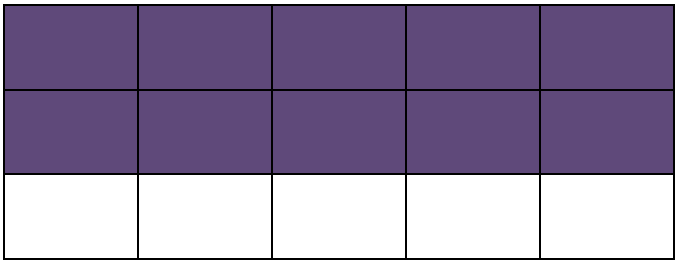