Kan du tælle hvor mange af hver figur? 3

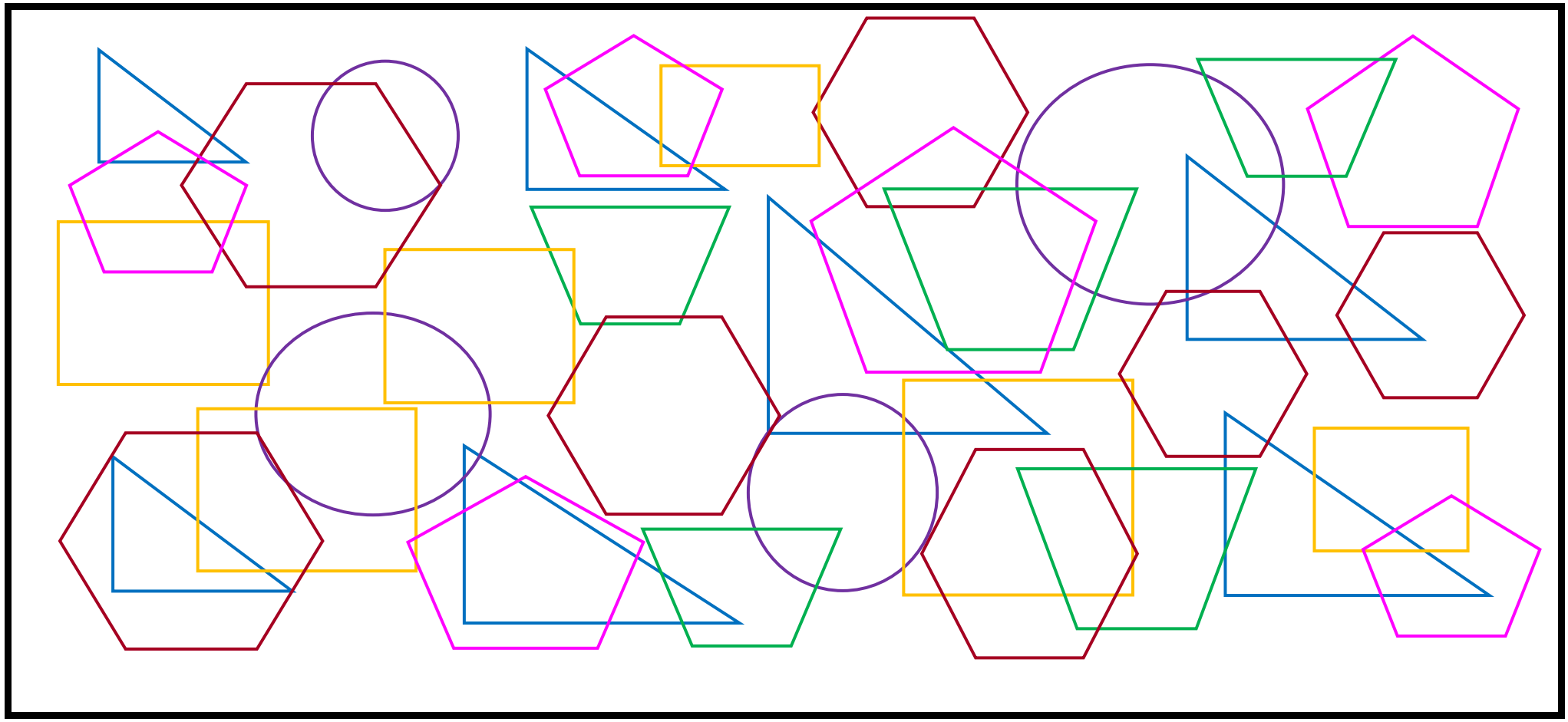

Skriv det rigtige antal i figuren.

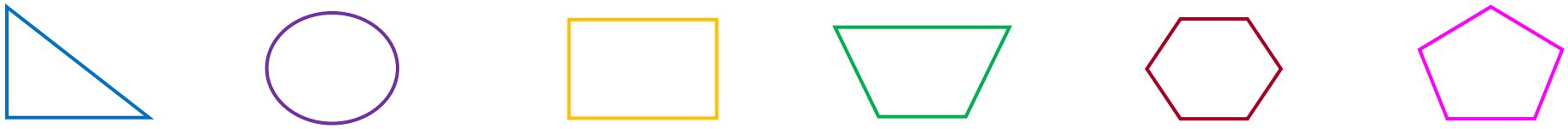

Kan du tælle hvor mange af hver figur? LØSNING 3

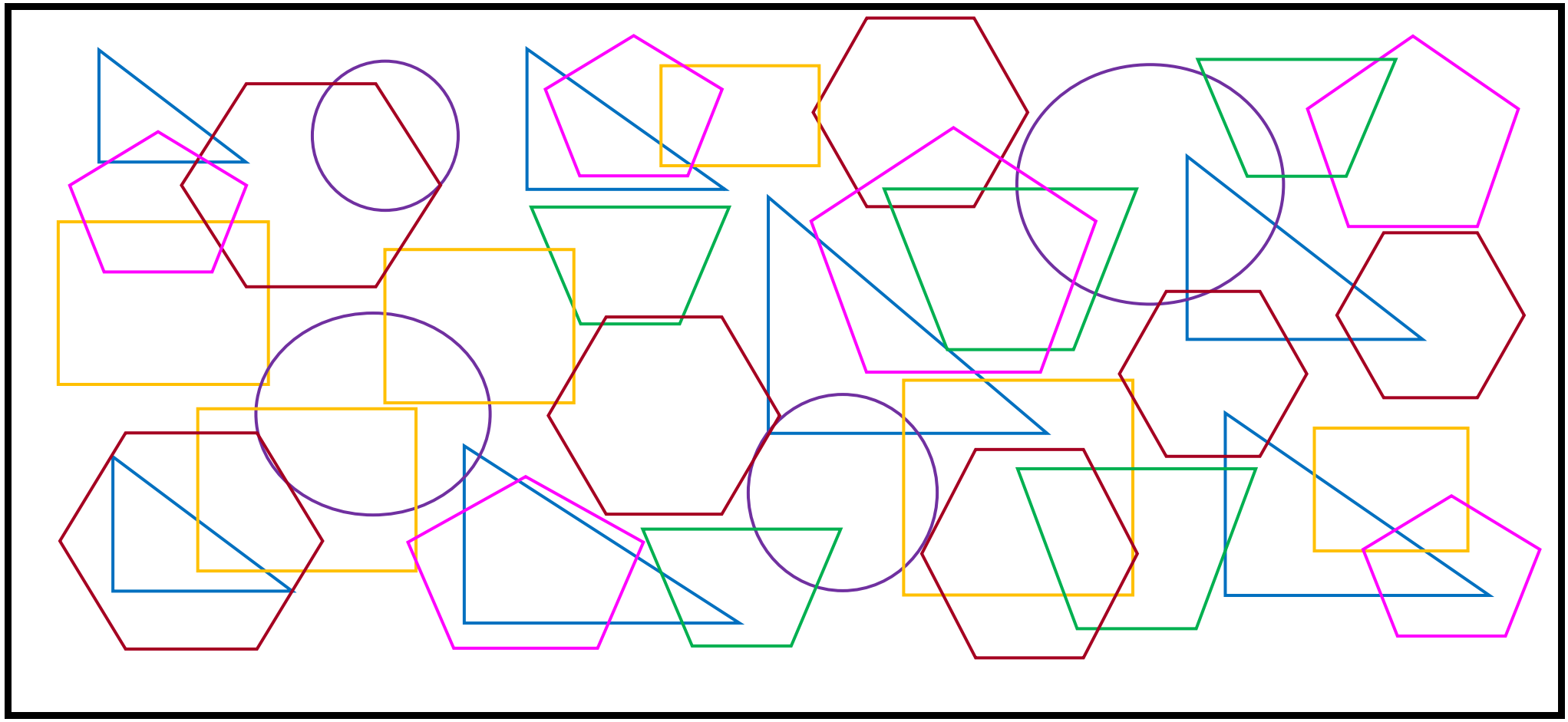

Skriv det rigtige antal i figuren.

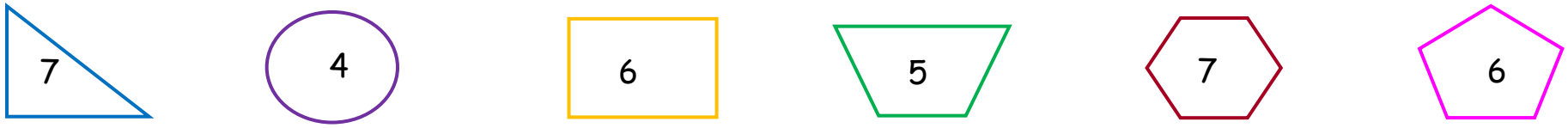