Større eller mindre end

En pirat er større end en sabel

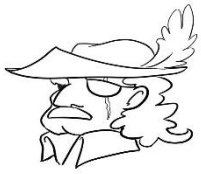

>

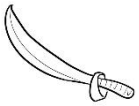

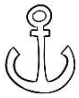

<

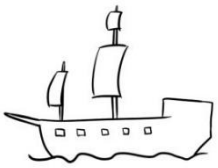

Et anker er mindre end et skib

8		9
7		4
6		8
9		3
2		7
3		5

6		2
5		1
1		4
9		7
0		6
3		1

Større eller mindre end LØSNING

En pirat er større end en sabel

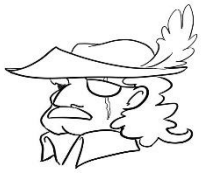

>

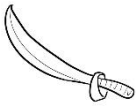

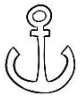

<

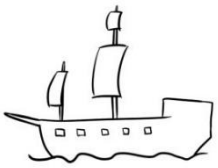

Et anker er mindre end et skib

8	<	9
7	>	4
6	<	8
9	>	3
2	<	7
3	<	5

6	>	2
5	>	1
1	<	4
9	>	7
0	<	6
3	>	1