Minus

Sæt streg over figurerne og skriv det rigtige tal.

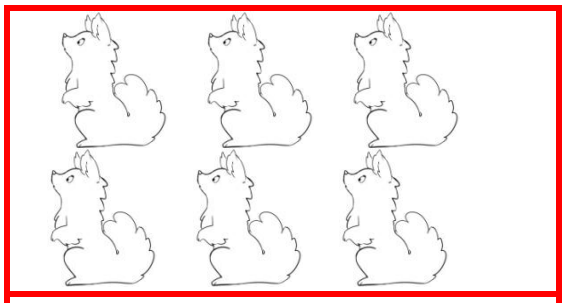

6 - 2 =

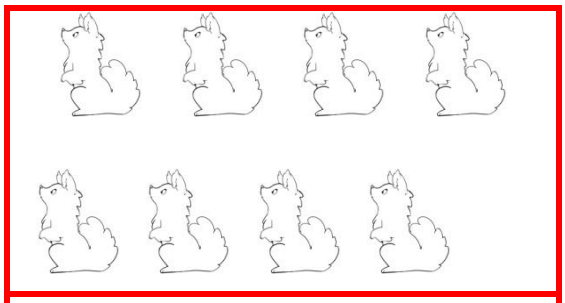

8 - 4 =

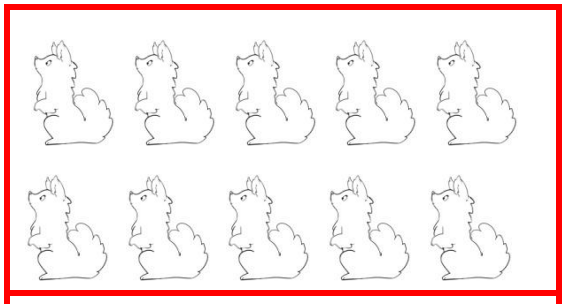

10 - 3 =

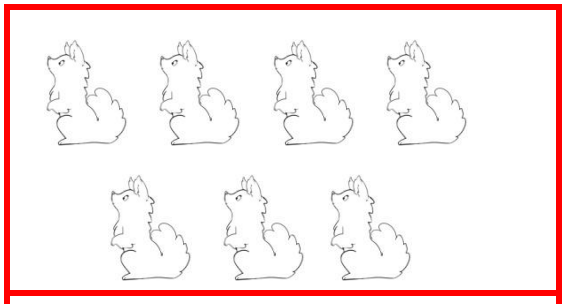

7 - 3 =

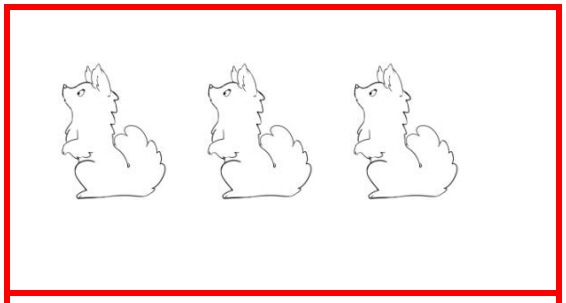

3 - 1 =

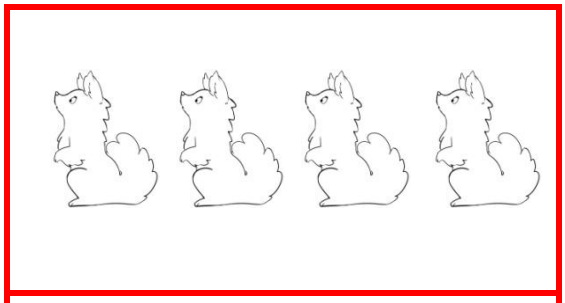

4 - 3 =

Minus LØSNING

Sæt streg over figurerne og skriv det rigtige tal.

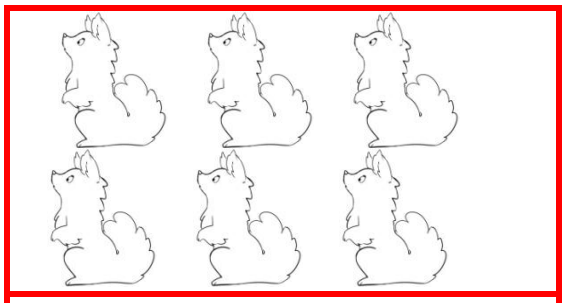

6 - 2 = 4

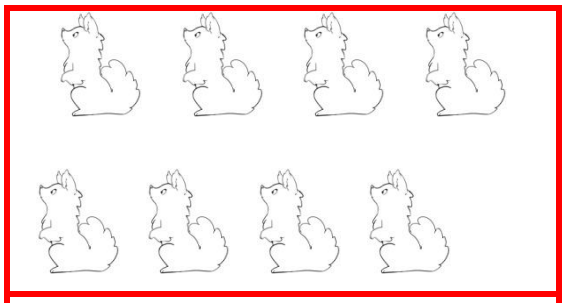

8 - 4 = 4

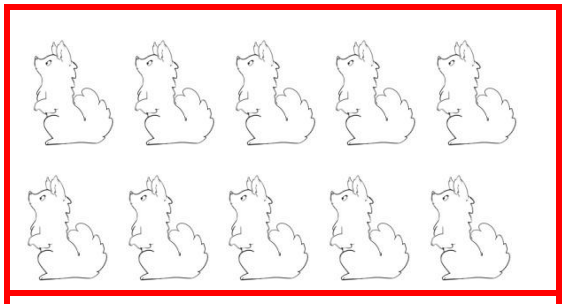

10 - 3 = 7

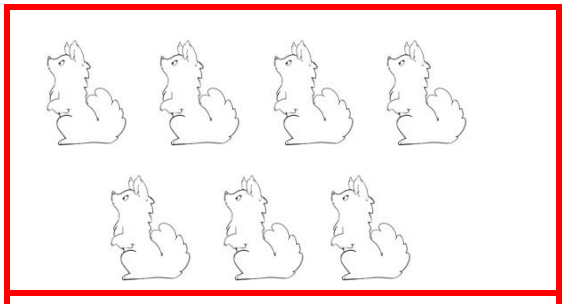

7 - 3 = 4

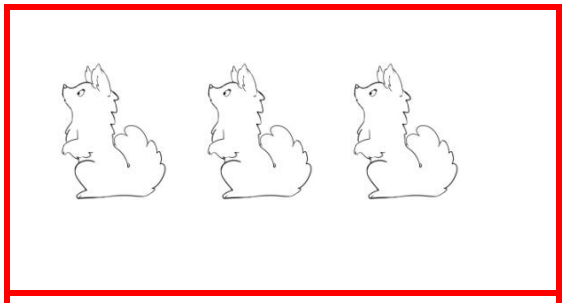

3 - 1 = 2

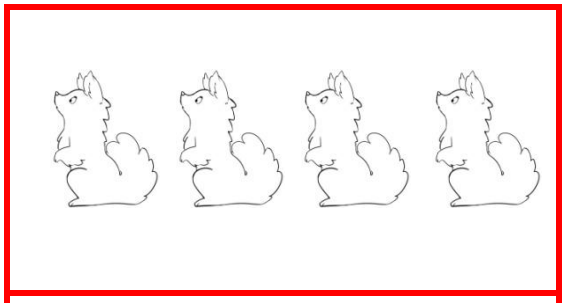

4 - 3 = 1

Minus

Sæt streg over figurerne og skriv det rigtige tal.

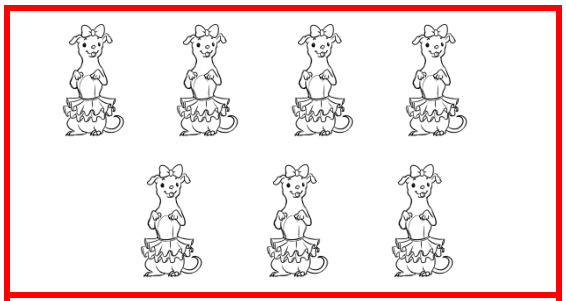

7 - 4 =

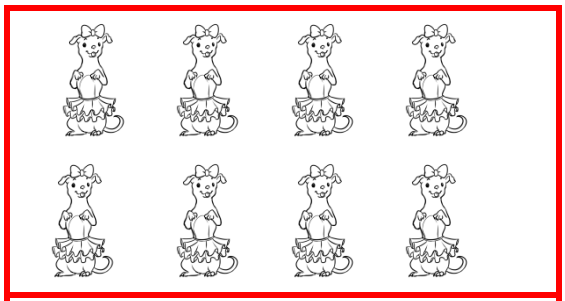

8 - 5 =

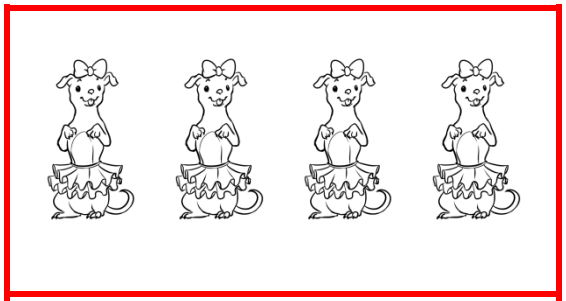

4 - 3 =

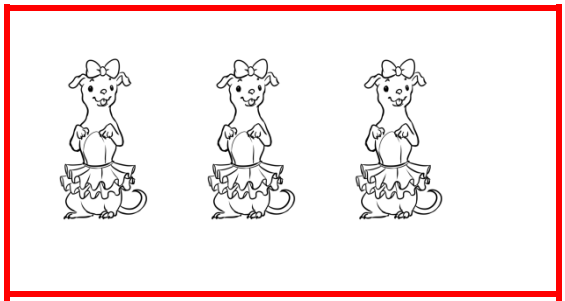

3 - 1 =

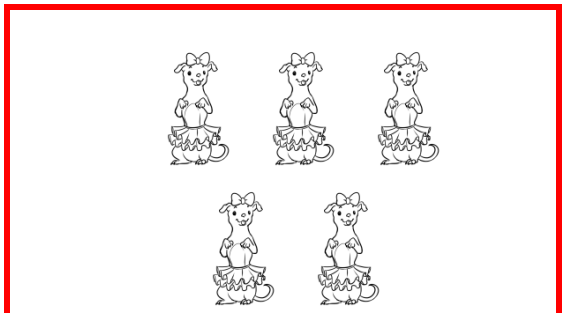

5 - 3 =

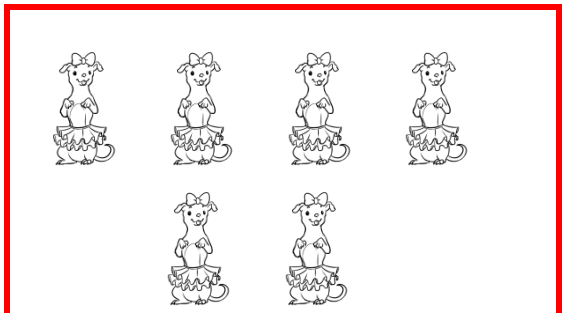

6 - 3 =

Minus LØSNING

Sæt streg over figurerne og skriv det rigtige tal.

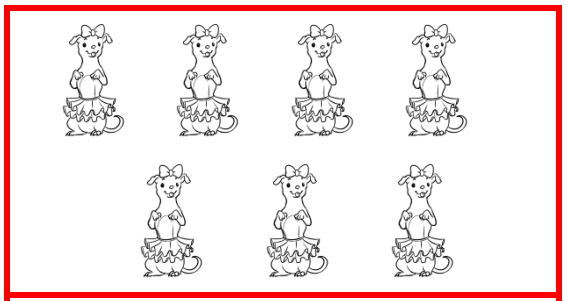

7 - 4 = 3

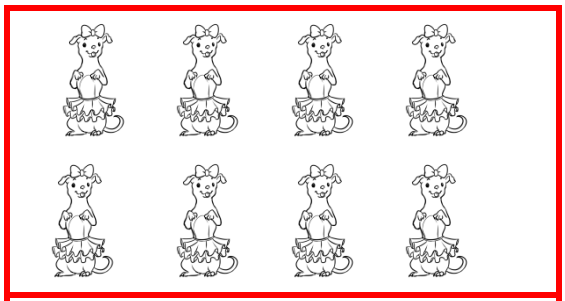

8 - 5 = 3

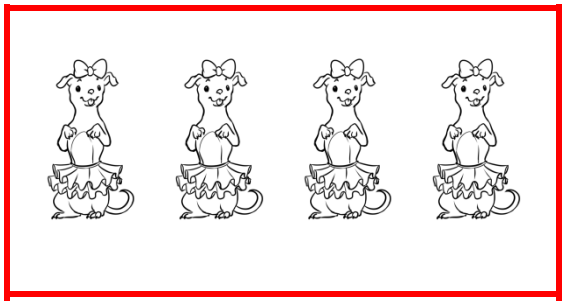

4 - 3 = 1

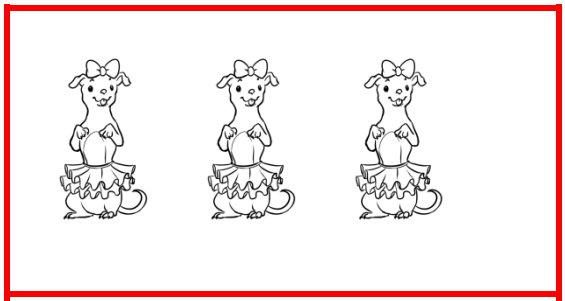

3 - 1 = 2

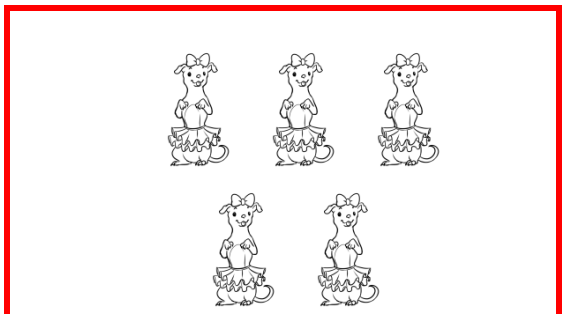

5 - 3 = 2

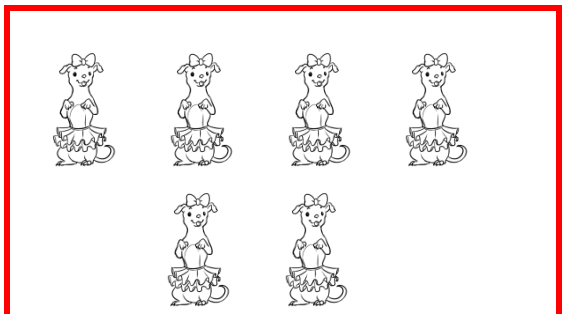

6 - 3 = 3

Minus

Sæt streg over figurerne og skriv det rigtige tal.

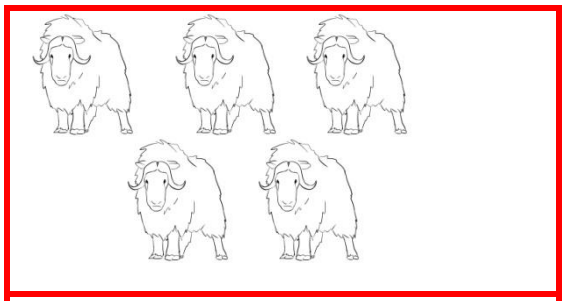

5 - 4 =

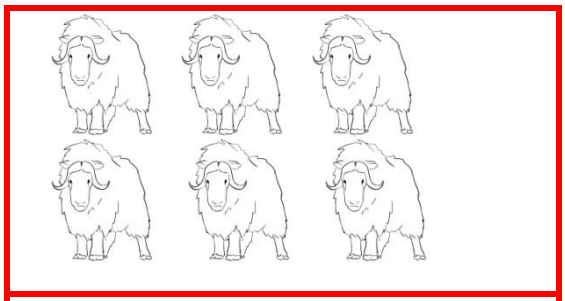

6 - 4 =

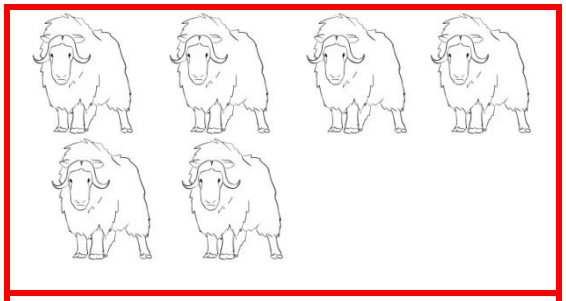

6 - 3 =

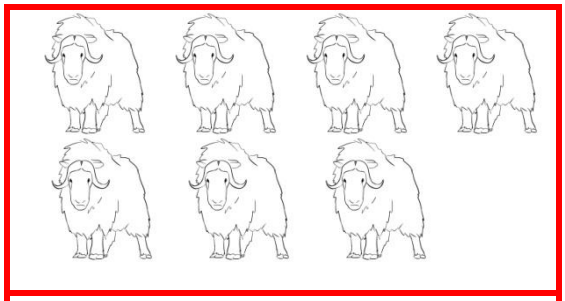

7 - 2 =

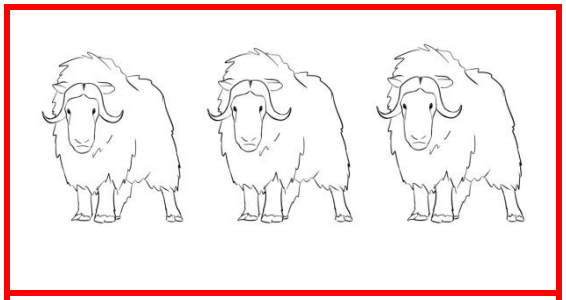

3 - 2 =

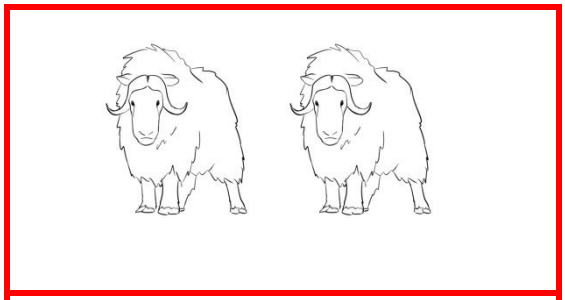

2 - 2 =

Minus LØSNING

Sæt streg over figurerne og skriv det rigtige tal.

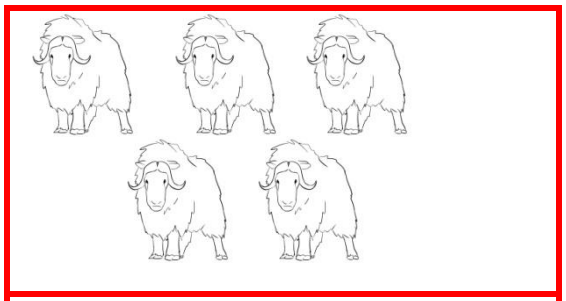

5 - 4 = 1

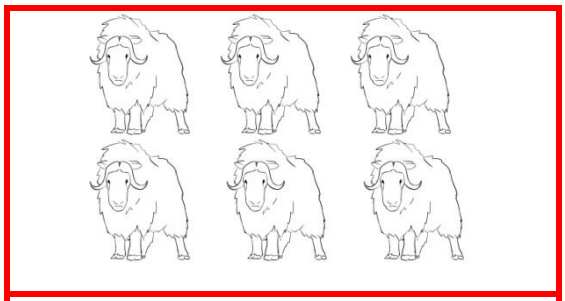

6 - 4 = 2

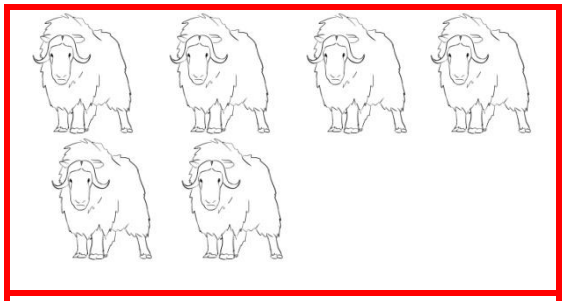

6 - 3 = 3

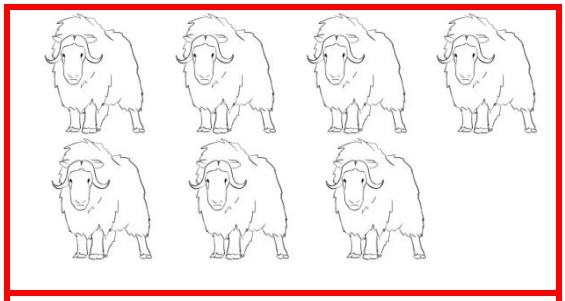

7 - 2 = 5

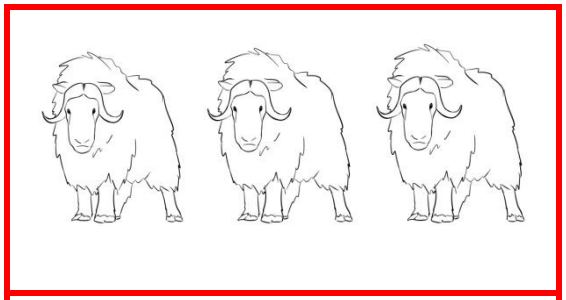

3 - 2 = 1

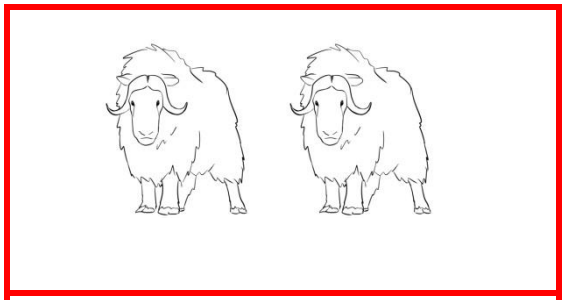

2 - 2 = 0

Minus

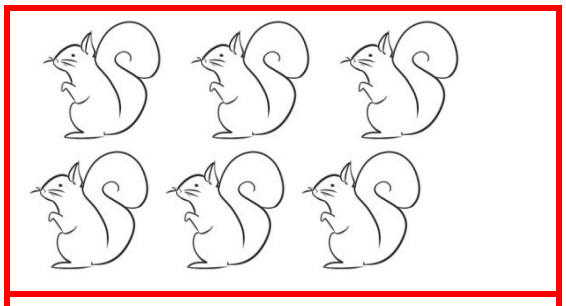

Sæt streg over figurerne og skriv det rigtige tal.

6 - 4 =

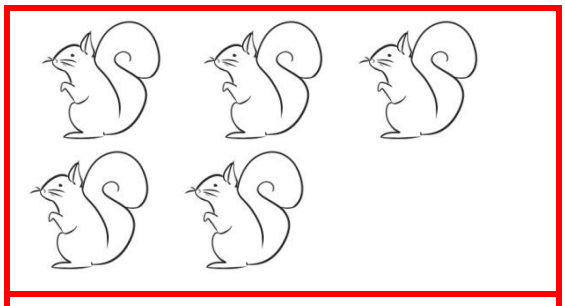

5 - 2 =

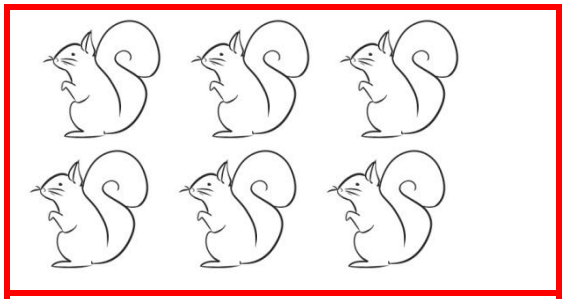

6 - 2 =

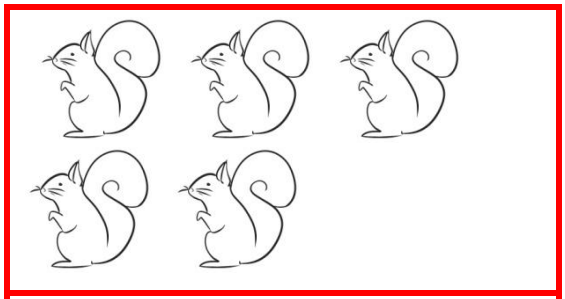

5 - 4 =

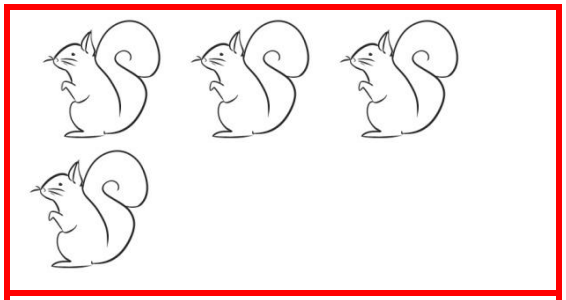

4 - 1 =

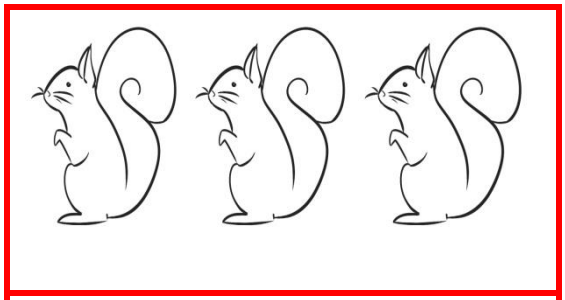

3 - 2 =

Minus LØSNING

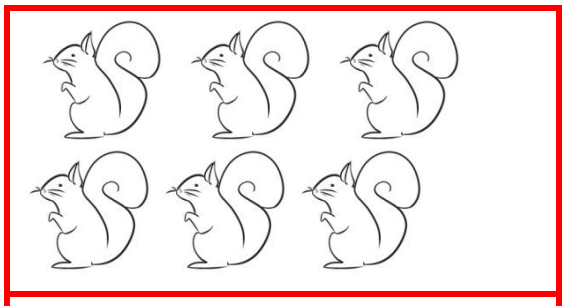

Sæt streg over figurerne og skriv det rigtige tal.

6 - 4 = 2

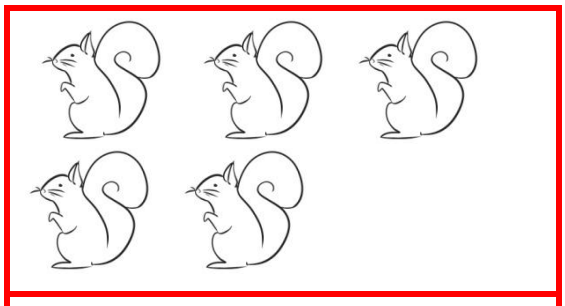

5 - 2 = 3

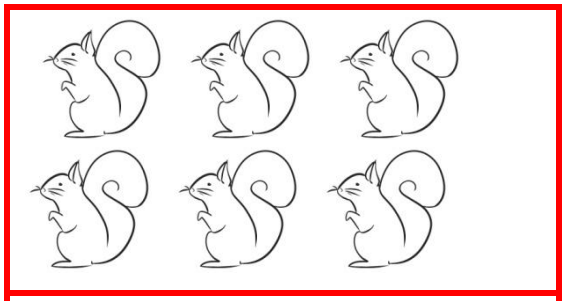

6 - 2 = 4

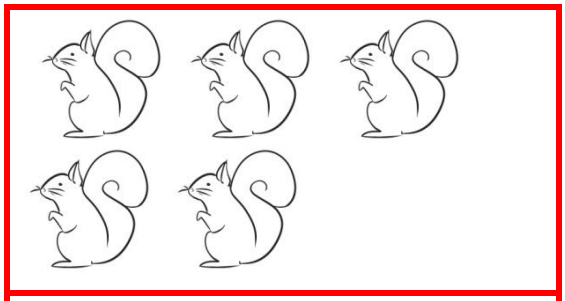

5 - 4 = 1

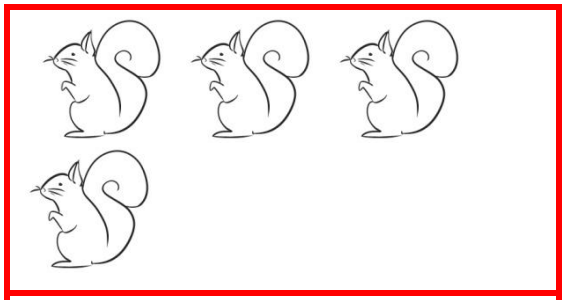

4 - 1 = 3

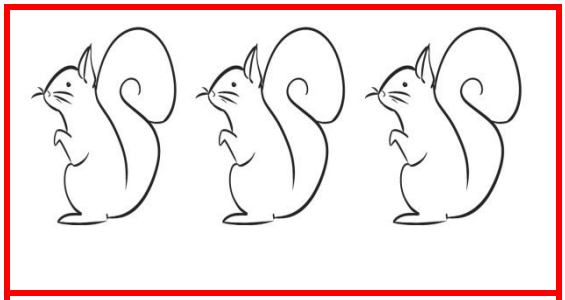

3 - 2 = 1

Minus

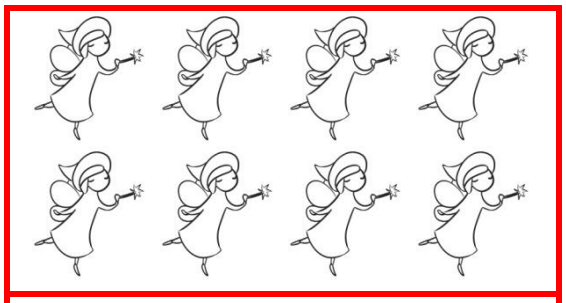

Sæt streg over figurerne og skriv det rigtige tal.

8 - 3 =

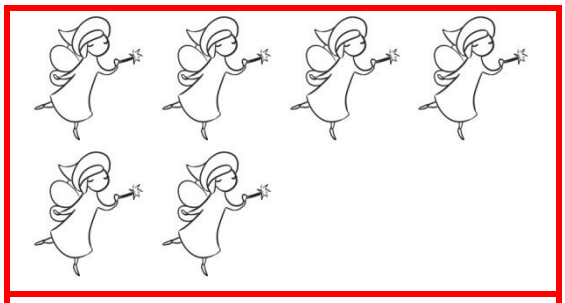

6 - 3 =

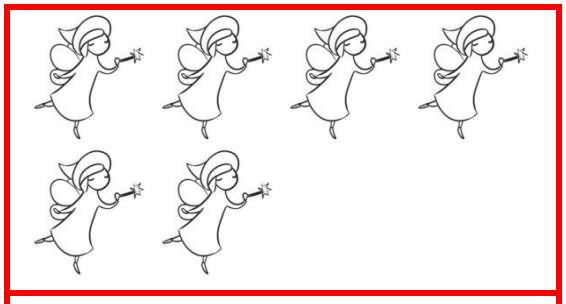

6 - 2 =

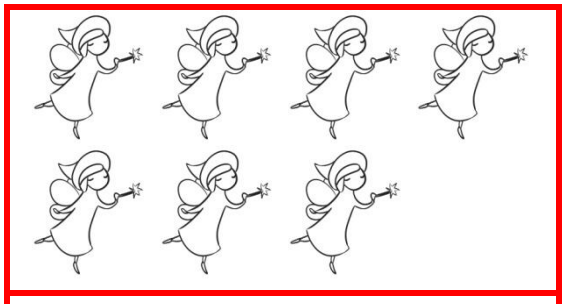

7 - 5 =

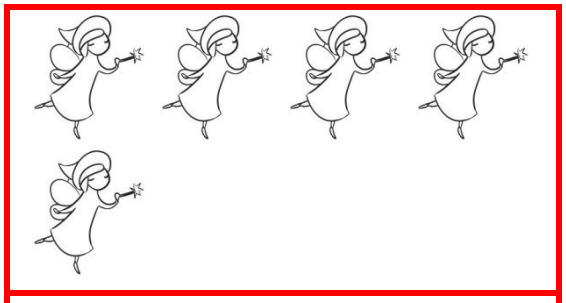

5 - 4 =

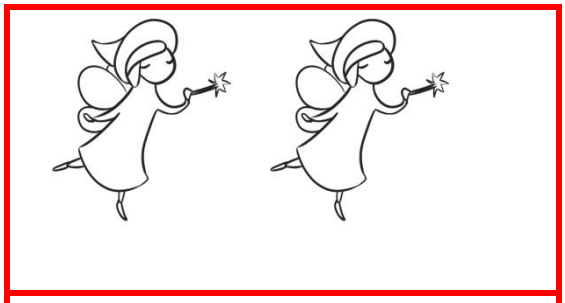

2 - 1 =

Minus LØSNING

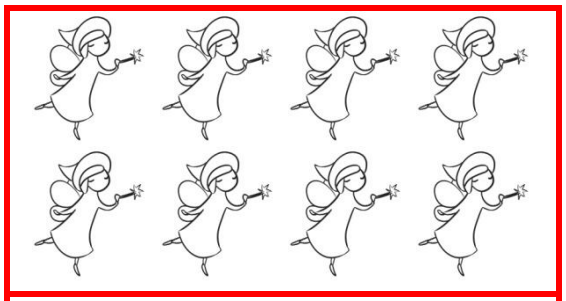

Sæt streg over figurerne og skriv det rigtige tal.

8 - 3 = 5

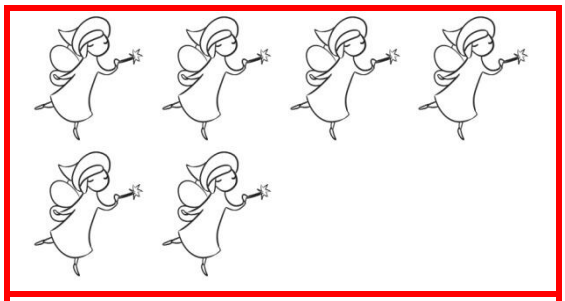

6 - 3 = 3

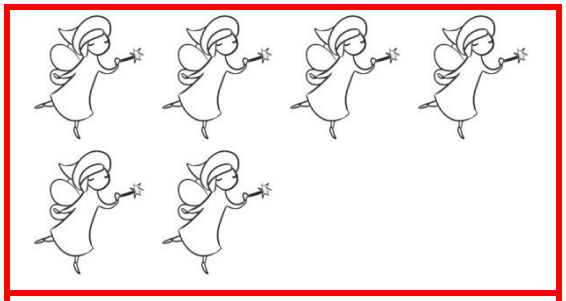

6 - 2 = 4

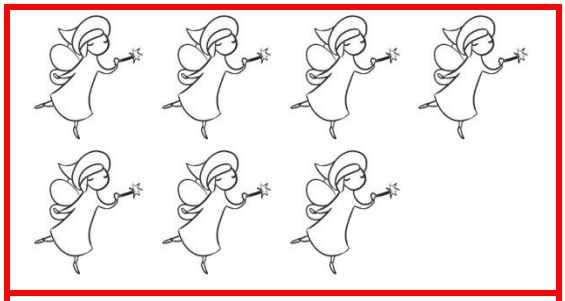

7 - 5 = 2

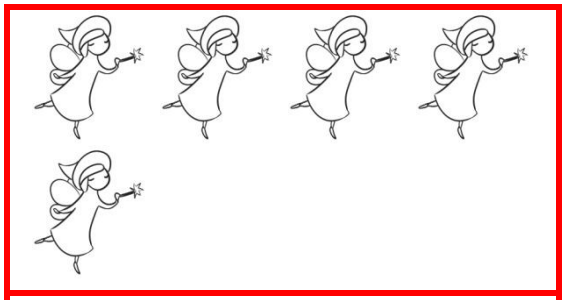

5 - 4 = 1

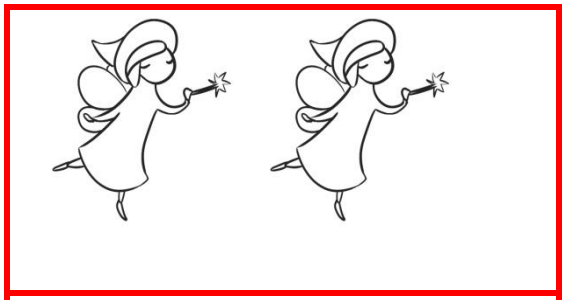

2 - 1 = 1

Minus

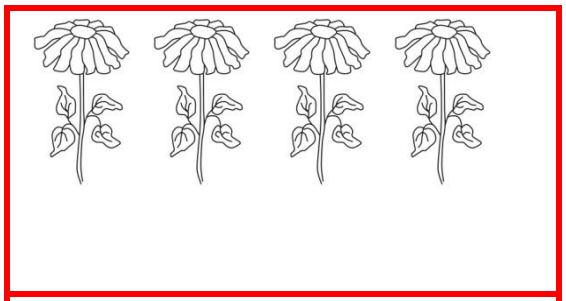

Sæt streg over figurerne og skriv det rigtige tal.

4 - 1 =

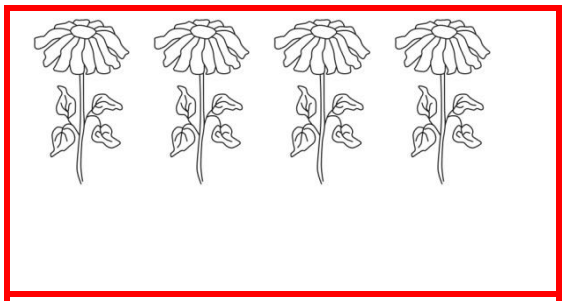

4 - 2 =

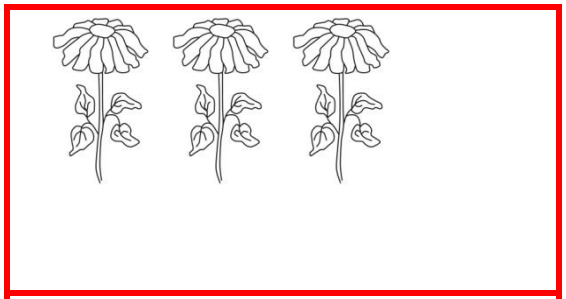

3 - 2 =

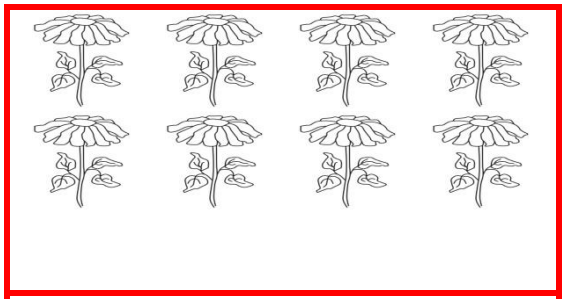

8 - 5 =

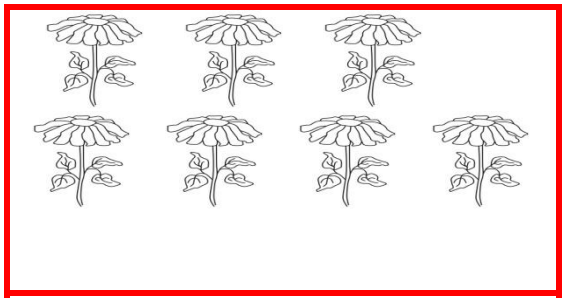

7 - 5 =

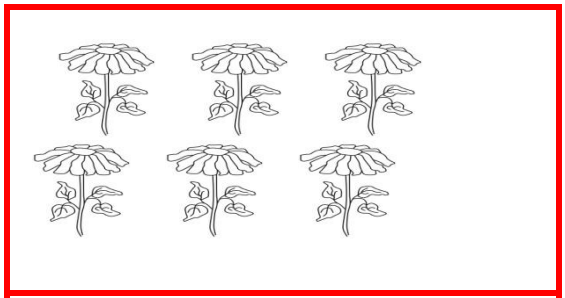

6 - 4 =

Minus LØSNING

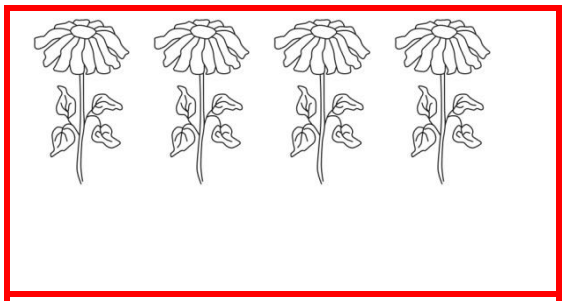

Sæt streg over figurerne og skriv det rigtige tal.

4 - 1 = 3

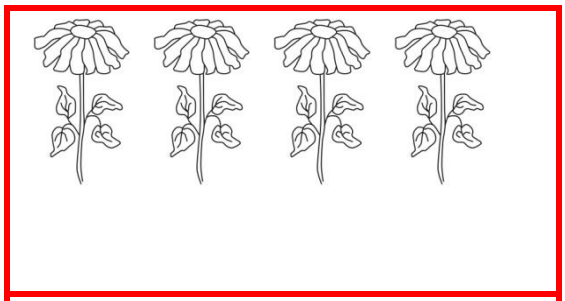

4 - 2 = 2

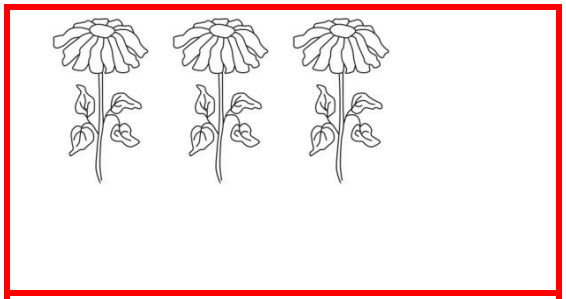

3 - 2 = 1

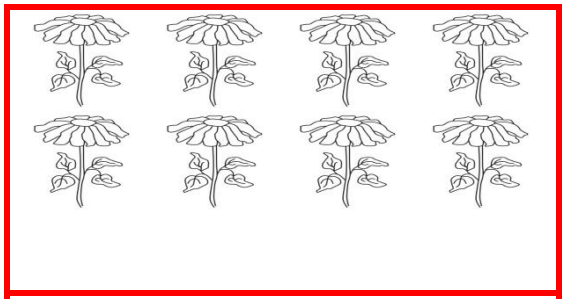

8 - 5 = 3

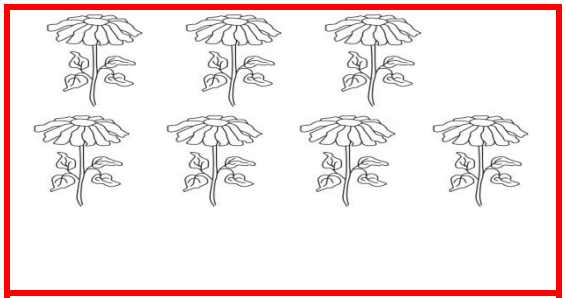

7 - 5 = 2

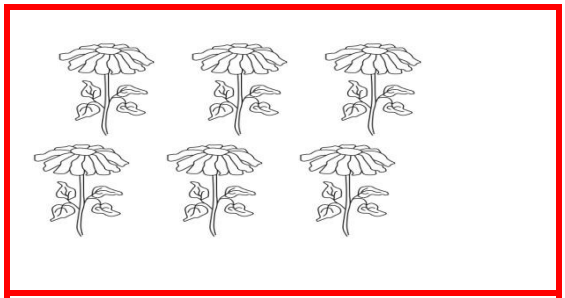

6 - 4 = 2

Minus

Sæt streg over figurerne og skriv det rigtige tal.

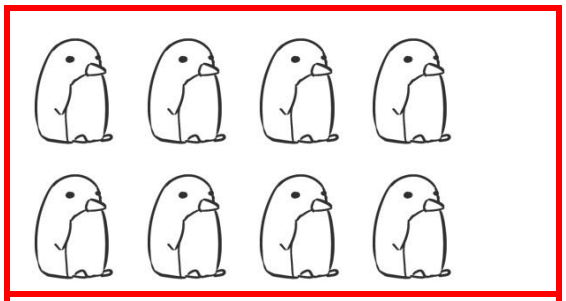

8 - 6 =

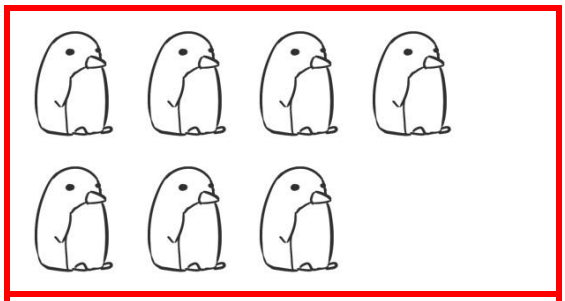

7 - 3 =

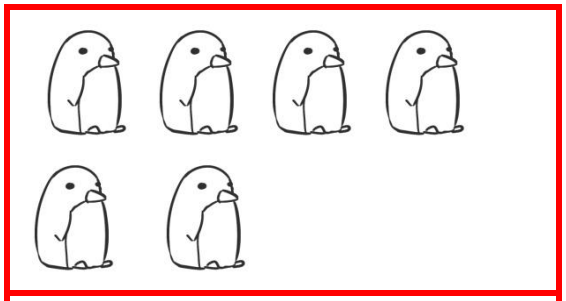

6 - 1 =

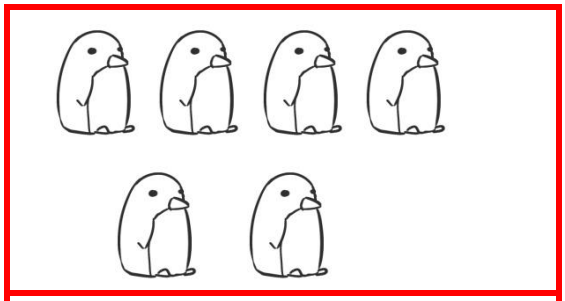

6 - 4 =

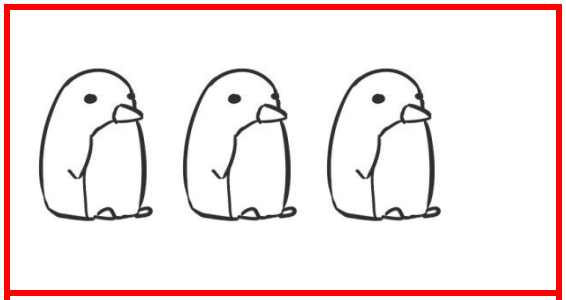

3 - 2 =

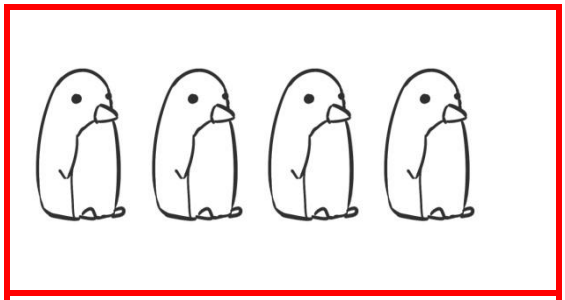

4 - 3 =

Minus LØSNING

Sæt streg over figurerne og skriv det rigtige tal.

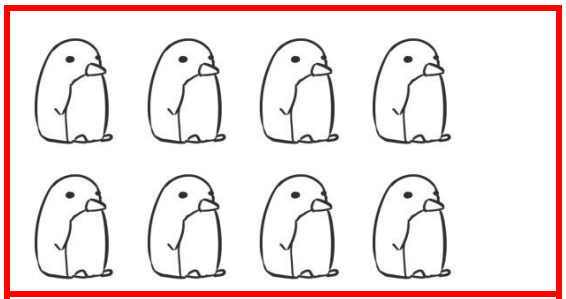

8 - 6 = 2

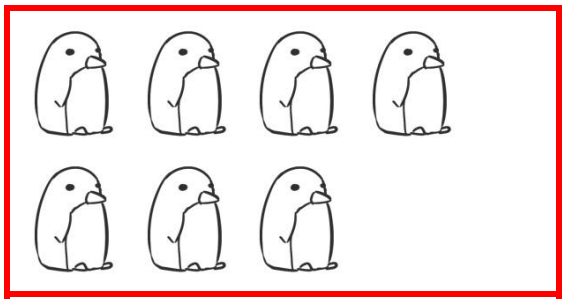

7 - 3 = 4

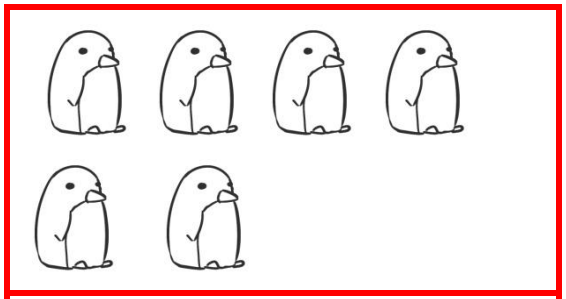

6 - 1 = 4

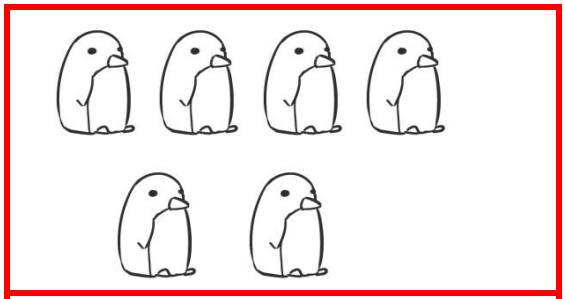

6 - 4 = 2

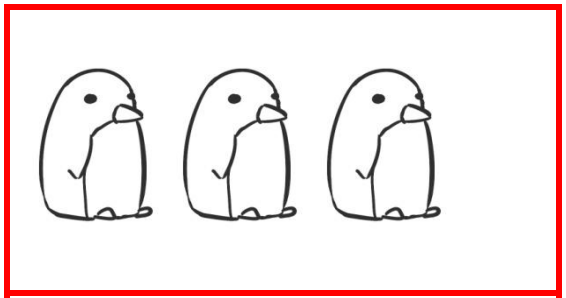

3 - 2 = 1

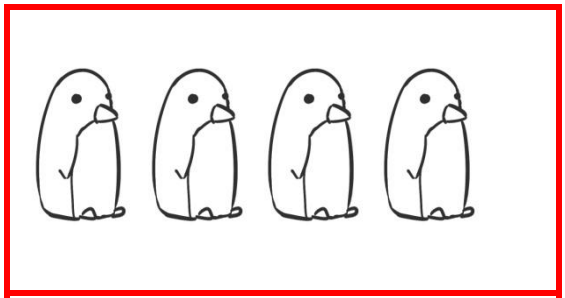

4 - 3 = 1

Minus

Sæt streg over figurerne og skriv det rigtige tal.

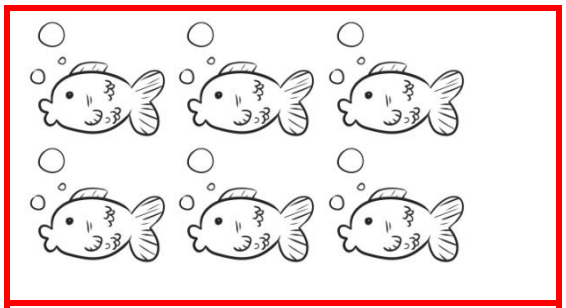

6 - 4 =

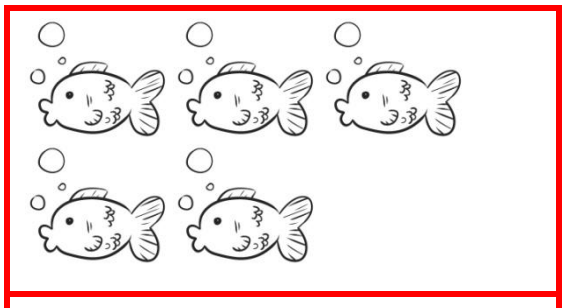

5 - 5 =

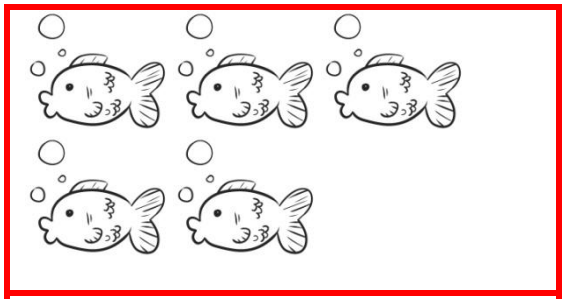

5 - 2 =

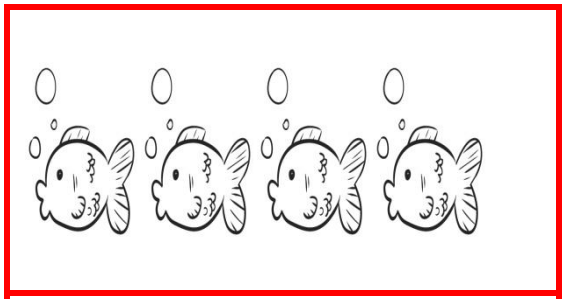

4 - 3 =

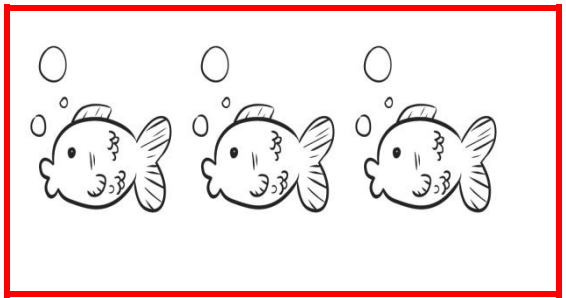

3 - 1 =

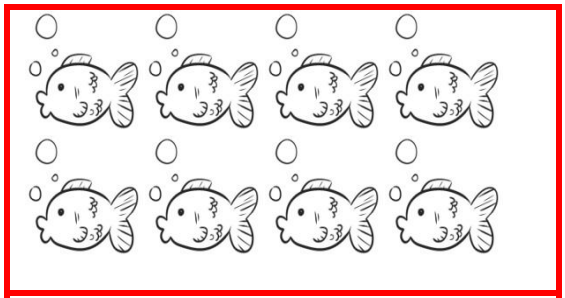

8 - 3 =

Minus

Sæt streg over figurerne og skriv det rigtige tal.

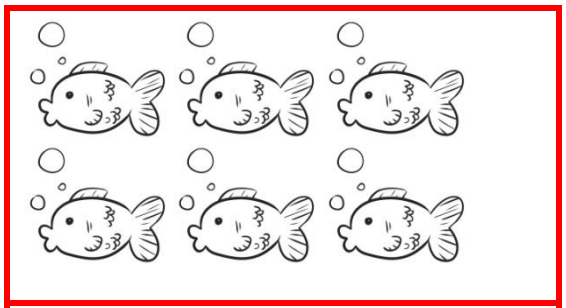

6 - 4 = 2

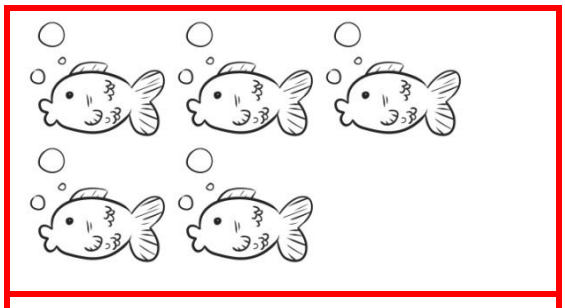

5 - 5 = 0

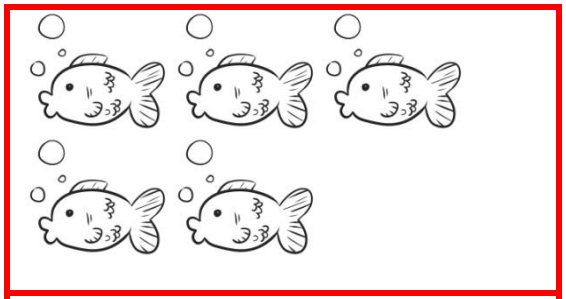

5 - 2 = 3

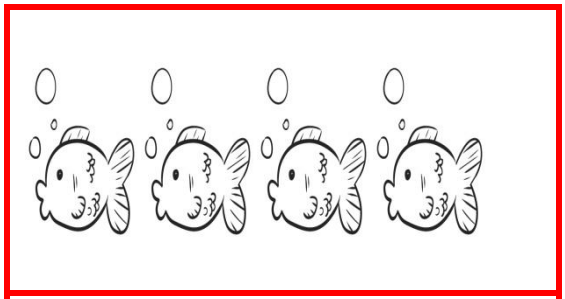

4 - 3 = 1

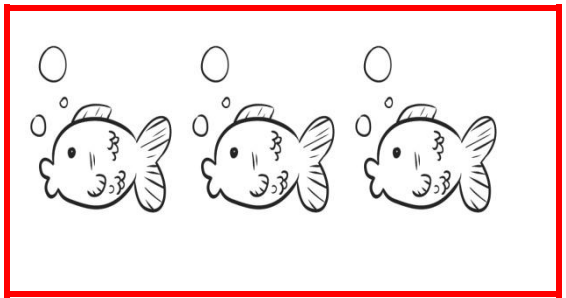

3 - 1 = 2

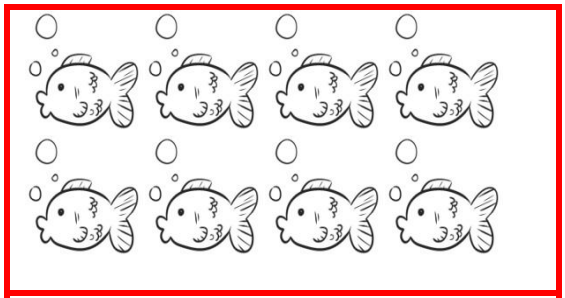

8 - 3 = 5

Minus

Sæt streg over figurerne og skriv det rigtige tal.

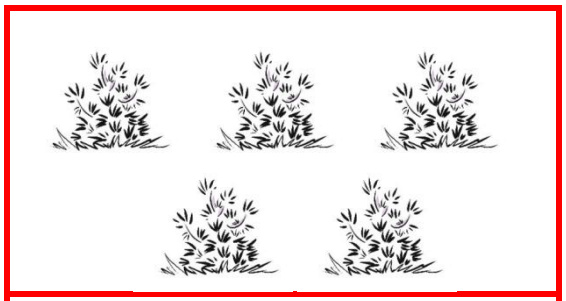

5 - 2 =

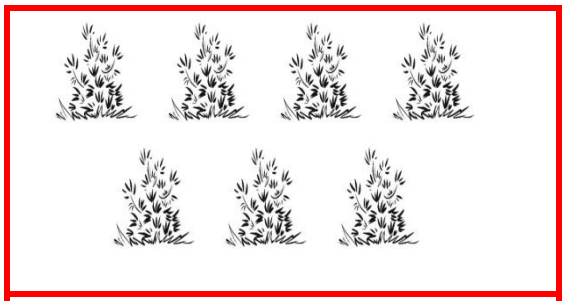

7 - 4 =

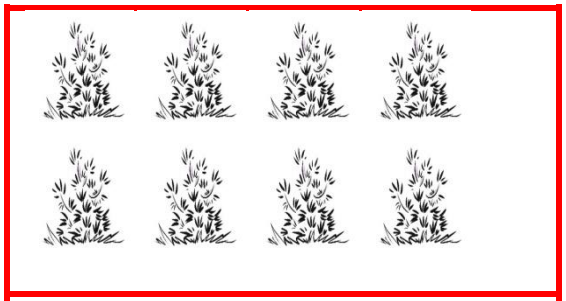

8 - 4 =

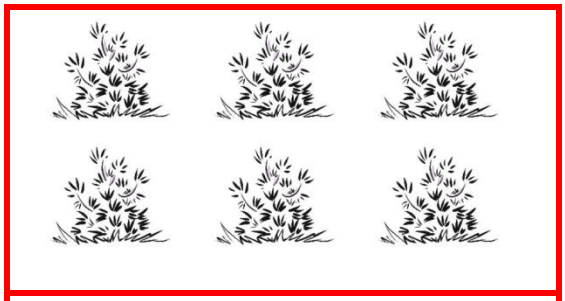

6 - 4 =

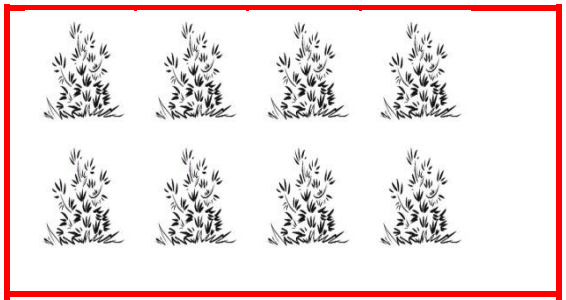

8 - 3 =

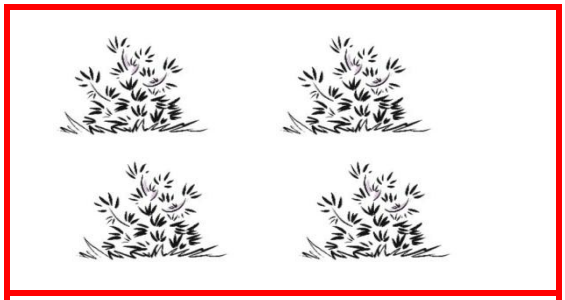

4 - 1 =

Minus LØSNING

Sæt streg over figurerne og skriv det rigtige tal.

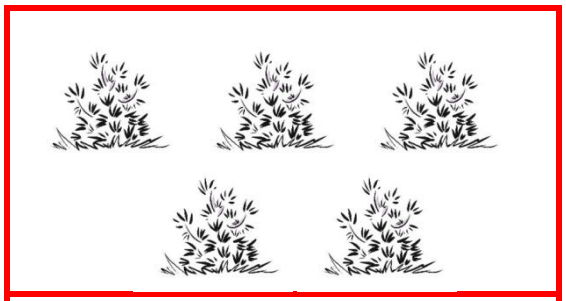

5 - 2 = 3

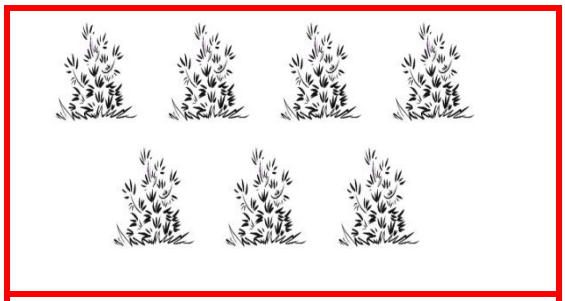

7 - 4 = 3

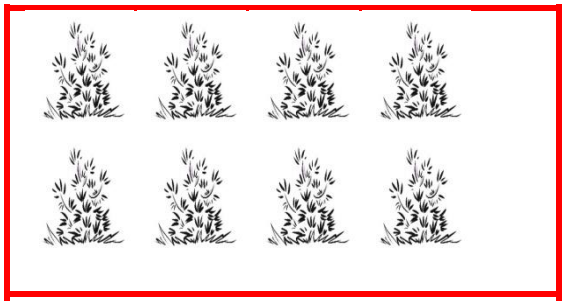

8 - 4 = 4

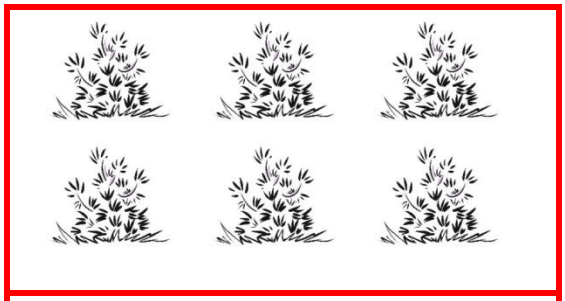

6 - 4 = 2

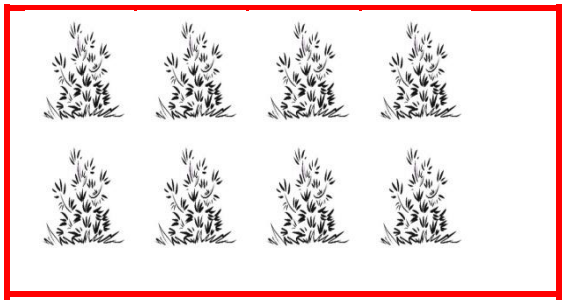

8 - 3 = 5

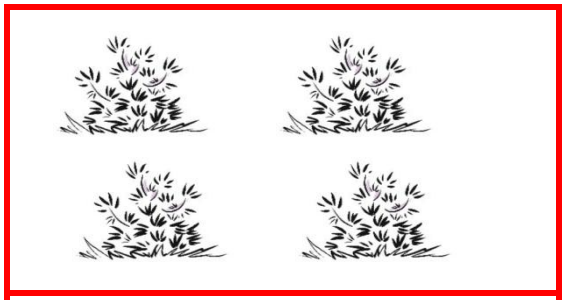

4 - 1 = 3

Minus

Sæt streg over figurerne og skriv det rigtige tal.

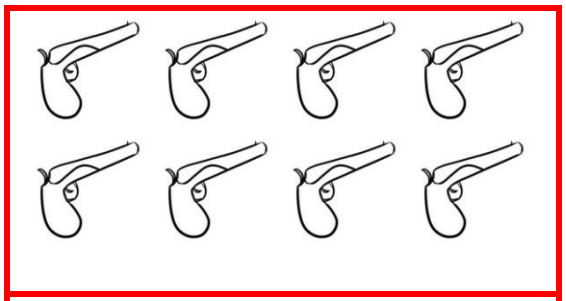

8 - 7 =

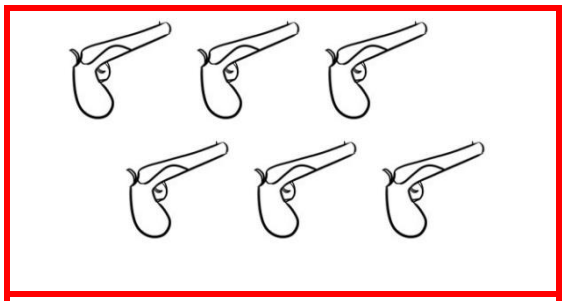

6 - 4 =

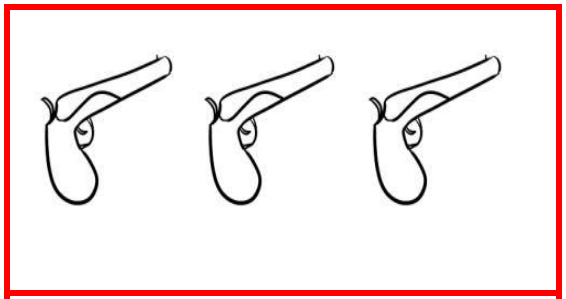

3 - 1 =

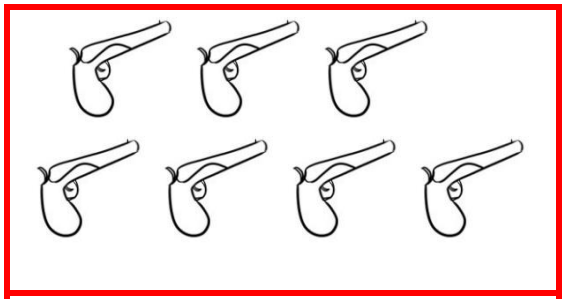

7 - 2 =

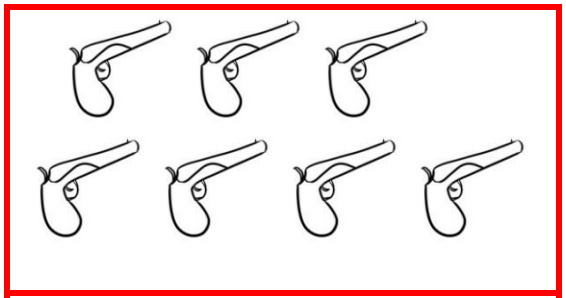

7 - 3 =

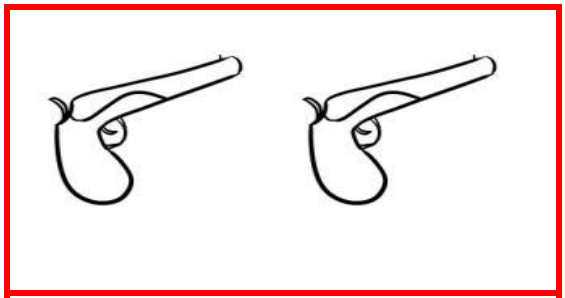

2 - 2 =

Minus LØSNING

Sæt streg over figurerne og skriv det rigtige tal.

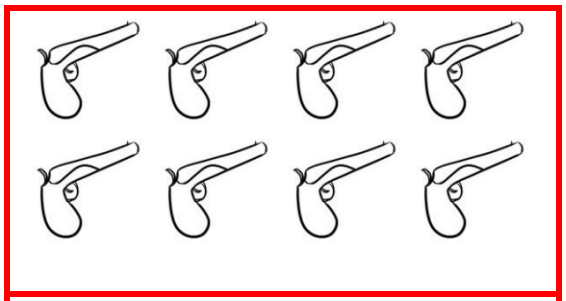

8 - 7 = 1

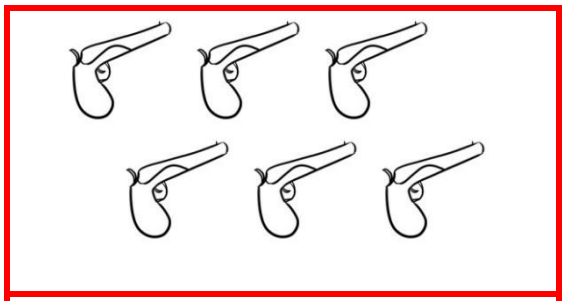

6 - 4 = 2

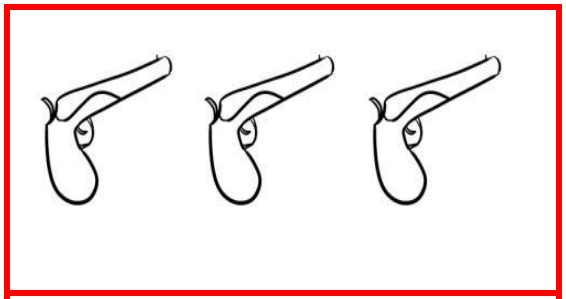

3 - 1 = 2

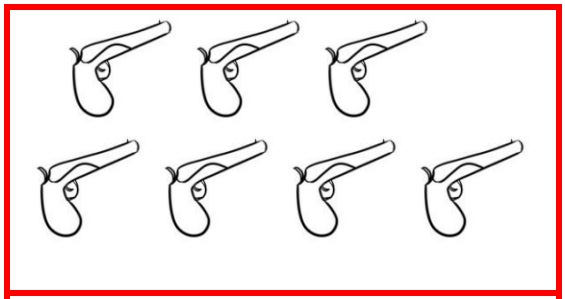

7 - 2 = 5

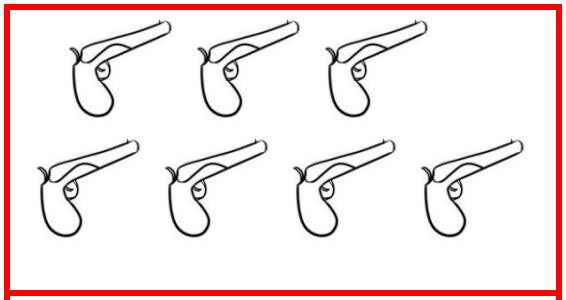

7 - 3 = 4

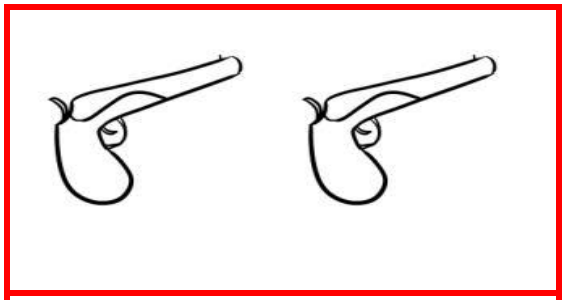

2 - 2 = 0

Minus

Sæt streg over figurerne og skriv det rigtige tal.

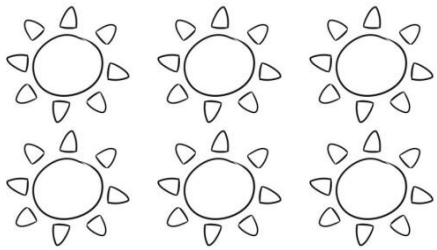

6 - 1 =

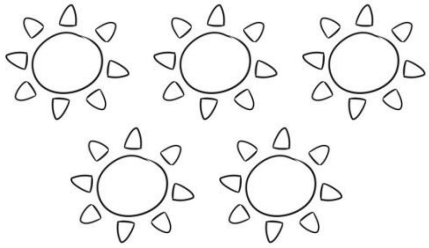

5 - 4 =

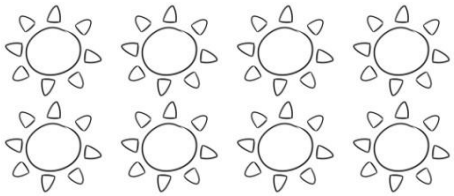

8 - 3 =

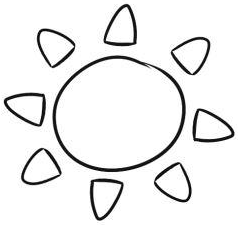

1 - 0 =

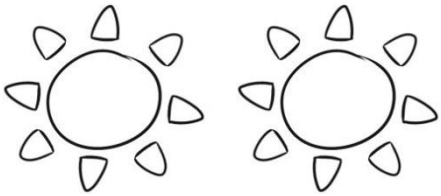

2 - 2 =

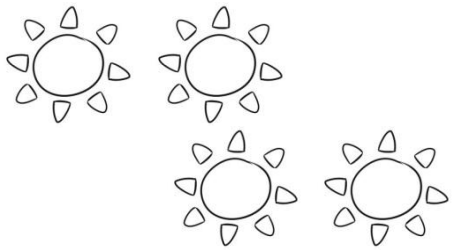

4 - 3 =

Minus LØSNING

Sæt streg over figurerne og skriv det rigtige tal.

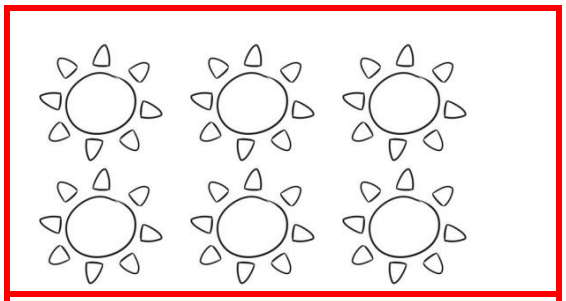

6 - 1 = 5

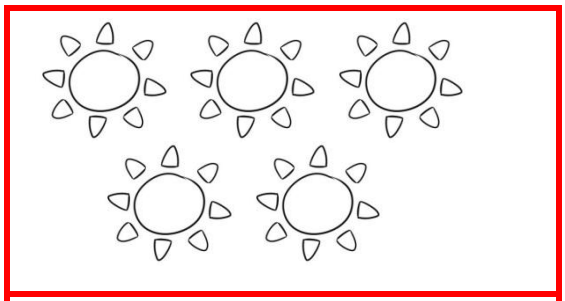

5 - 4 = 1

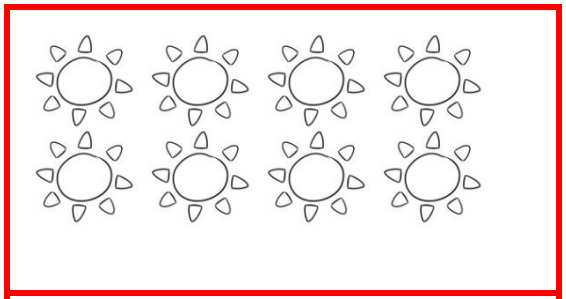

8 - 3 = 5

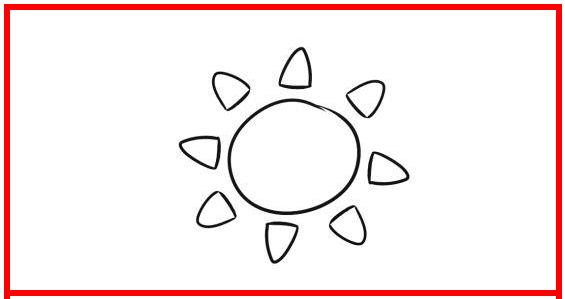

1 - 0 = 1

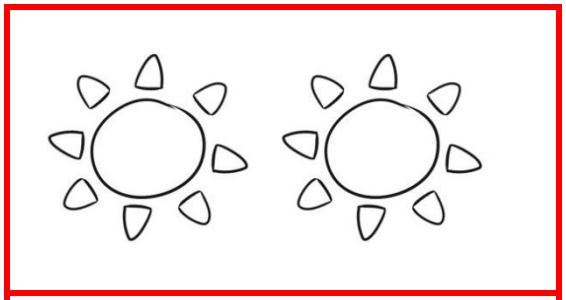

2 - 2 = 0

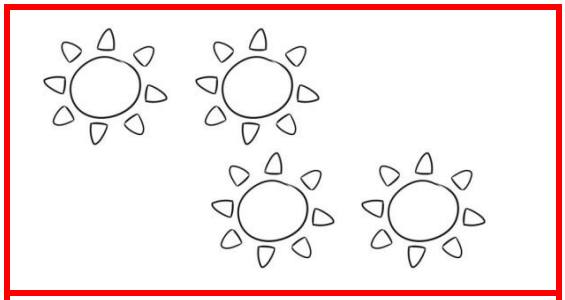

4 - 3 = 1

Minus

Sæt streg over figurerne og skriv det rigtige tal.

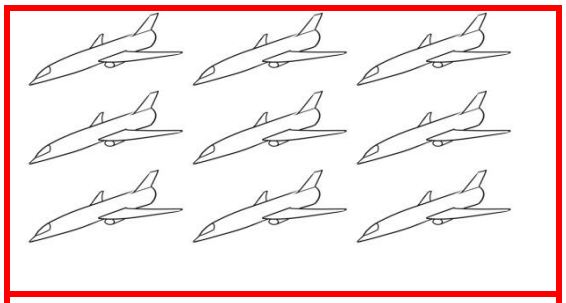

9 - 7 =

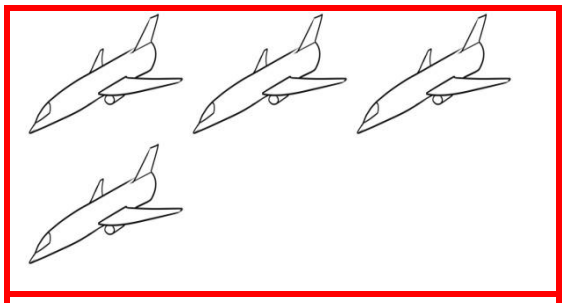

4 - 3 =

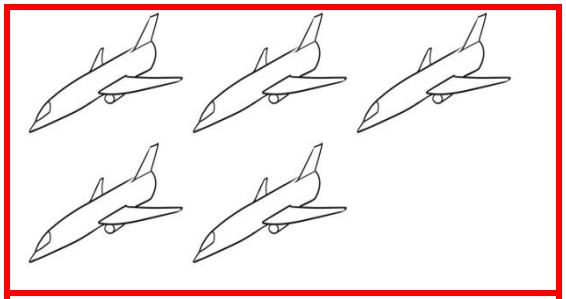

5 - 2 =

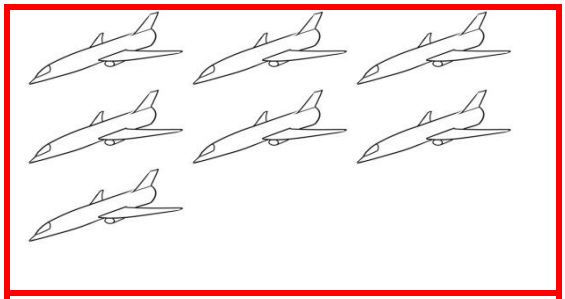

7 - 4 =

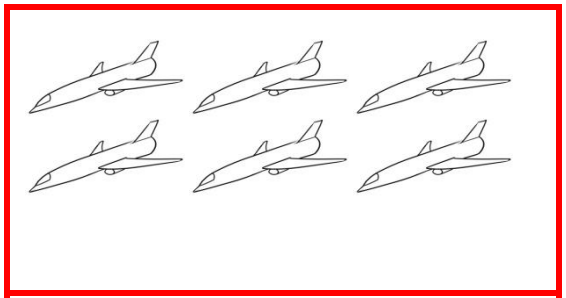

6 - 1 =

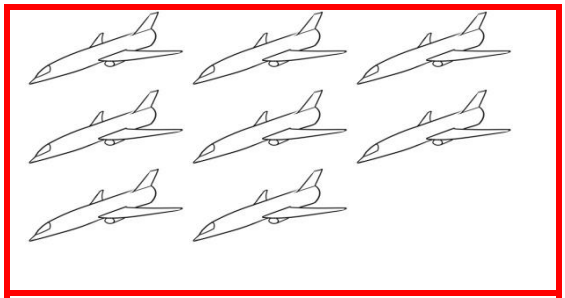

8 - 3 =

Minus LØSNING

Sæt streg over figurerne og skriv det rigtige tal.

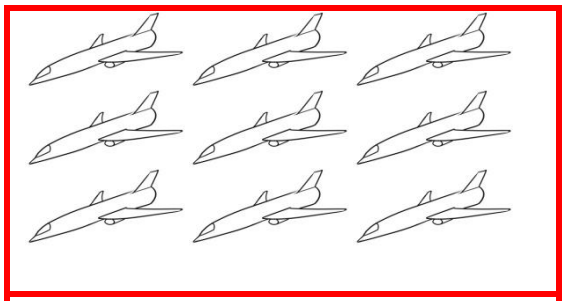

9 - 7 = 2

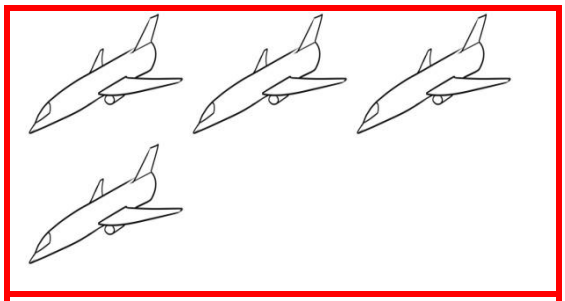

4 - 3 =

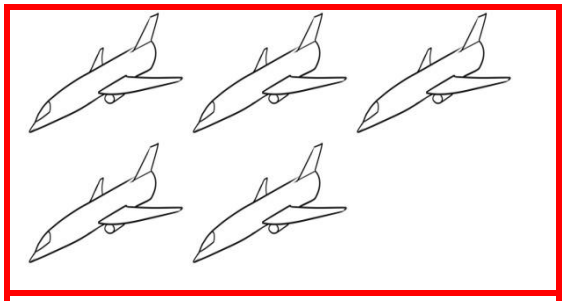

5 - 2 = 3

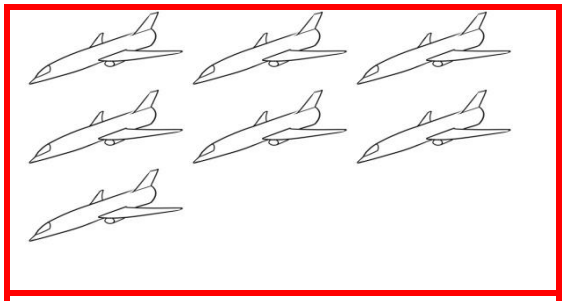

7 - 4 = 3

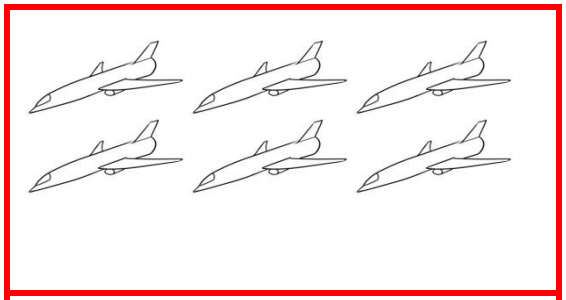

6 - 1 = 5

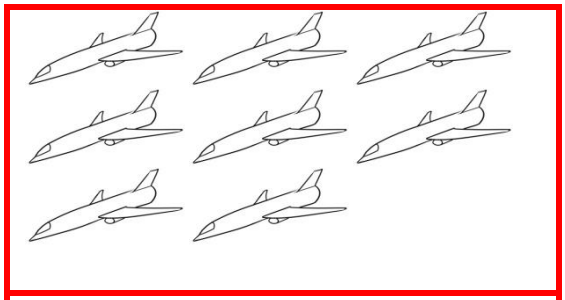

8 - 3 = 5

Minus

Sæt streg over figurerne og skriv det rigtige tal.

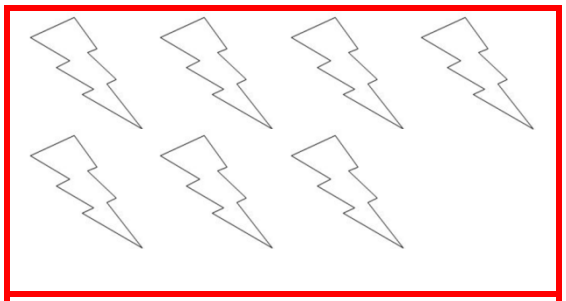

7 - 5 =

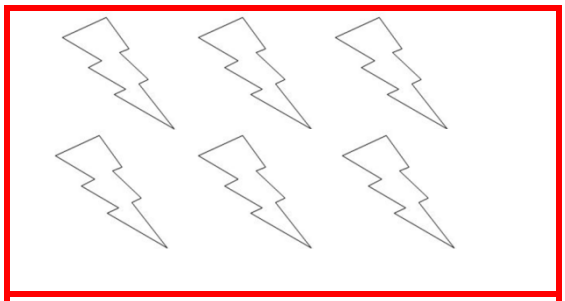

6 - 1 =

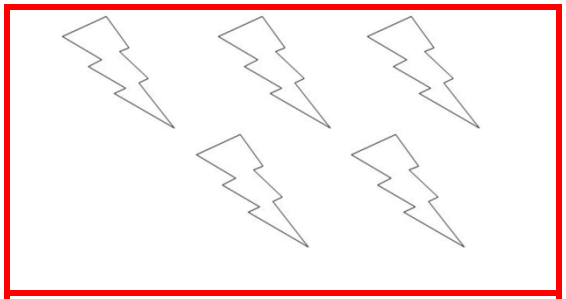

5 - 3 =

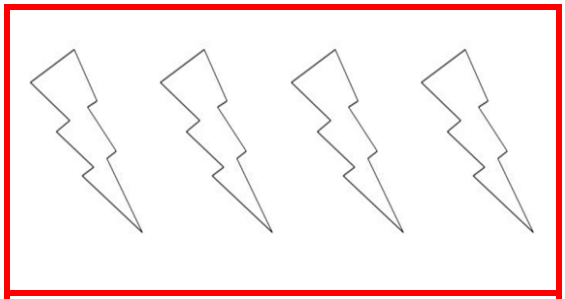

4 - 4 =

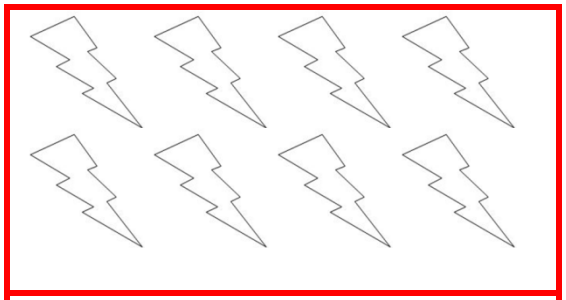

8 - 5 =

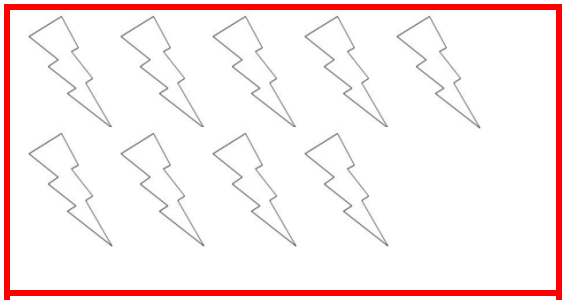

9 - 3 =

Minus LØSNING

Sæt streg over figurerne og skriv det rigtige tal.

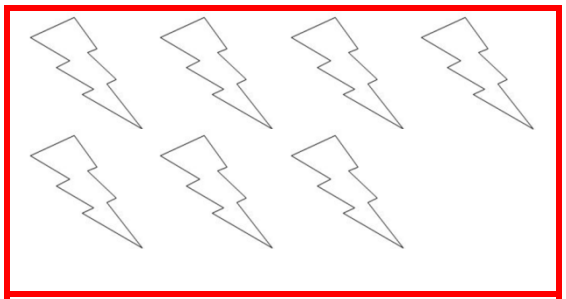

7 - 5 = 3

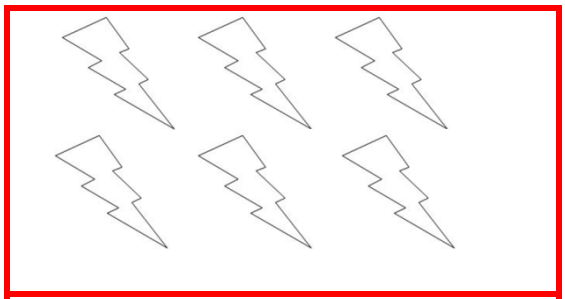

6 - 1 = 5

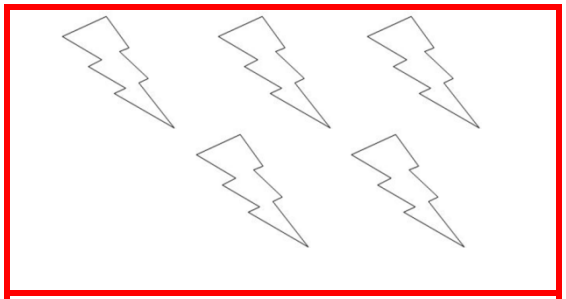

5 - 3 = 2

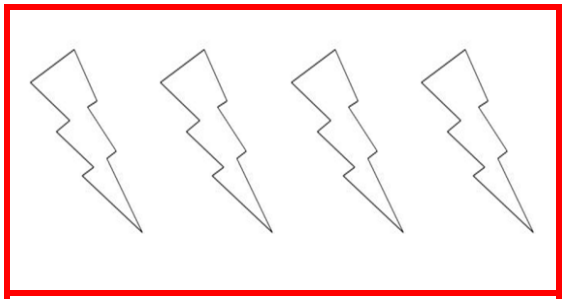

4 - 4 = 0

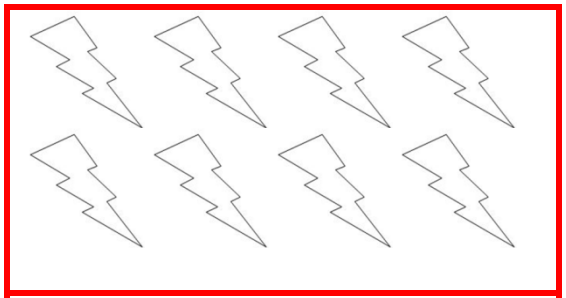

8 - 5 = 3

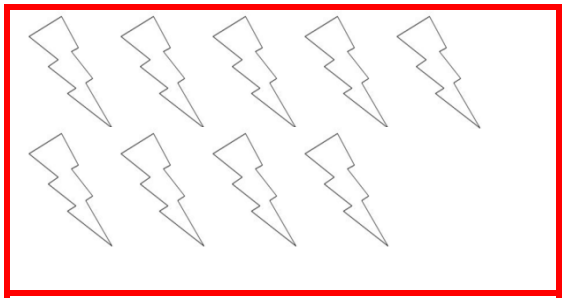

9 - 3 = 6

Minus

Sæt streg over figurerne og skriv det rigtige tal.

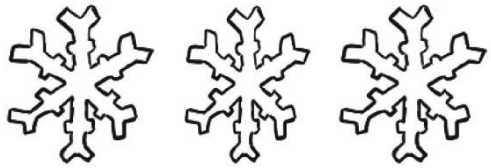

3 - 3 =

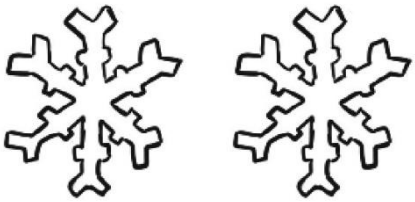

2 - 1 =

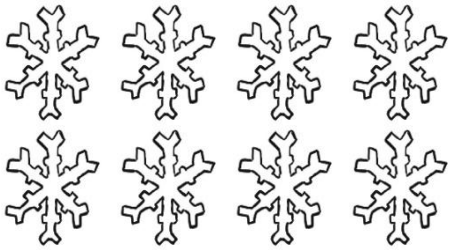

8 - 6 =

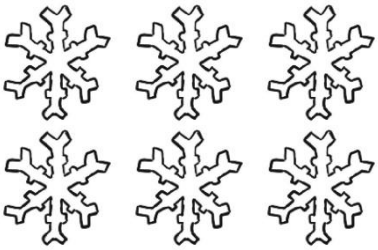

6 - 5 =

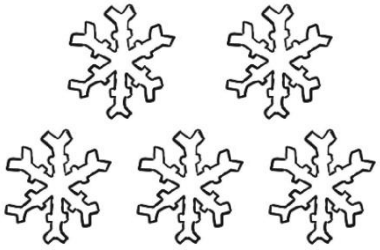

5 - 5 =

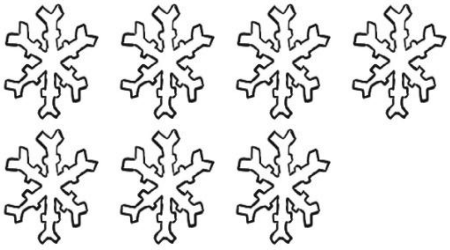

7 - 6 =

Minus LØSNING

Sæt streg over figurerne og skriv det rigtige tal.

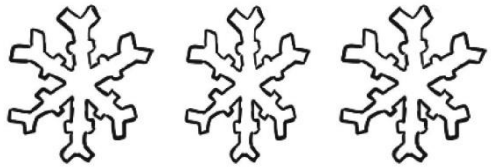

3 - 3 = 0

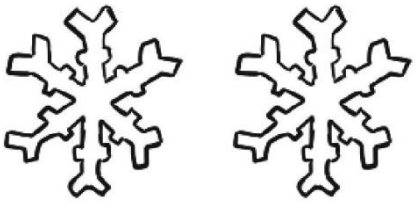

2 - 1 = 1

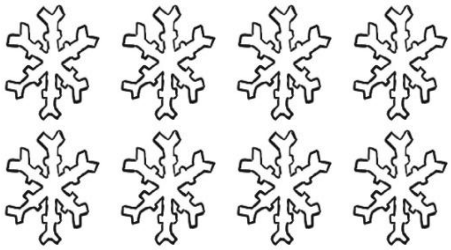

8 - 6 = 2

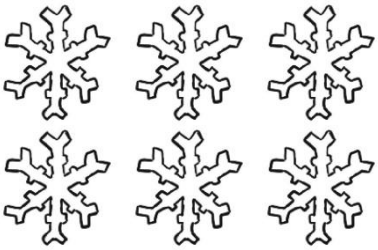

6 - 5 = 1

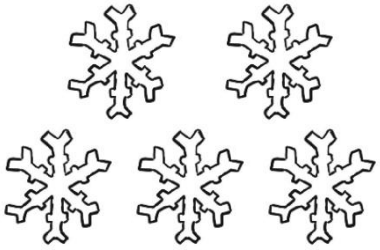

5 - 5 = 0

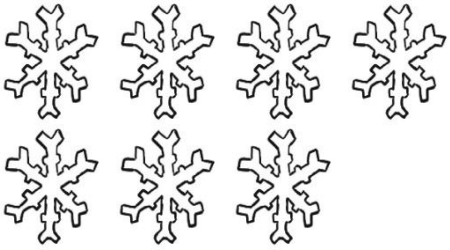

7 - 6 = 1