Minus

Sæt streg over figurerne og skriv det rigtige tal.

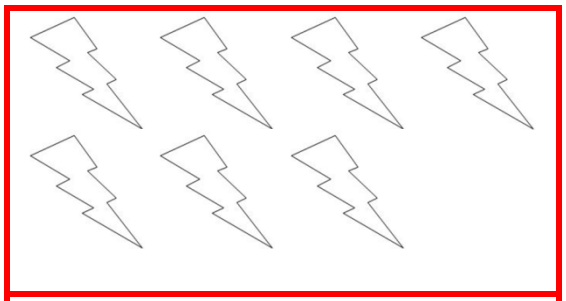

7 - 5 =

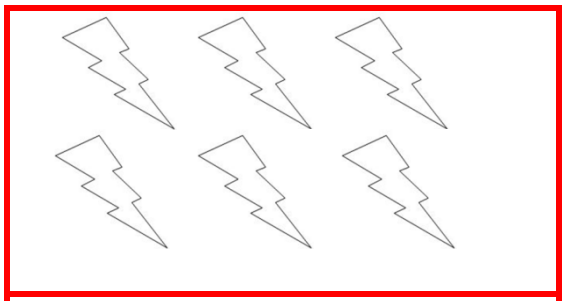

6 - 1 =

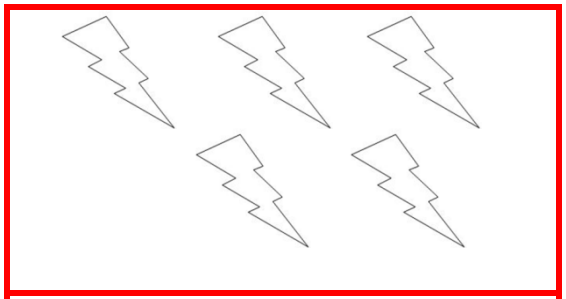

5 - 3 =

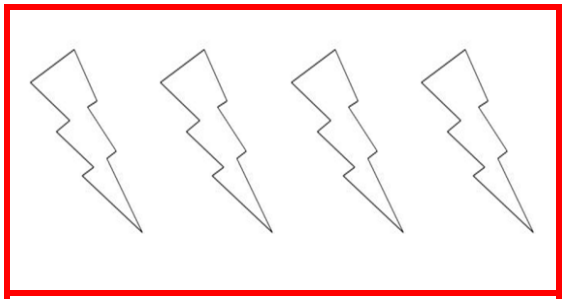

4 - 4 =

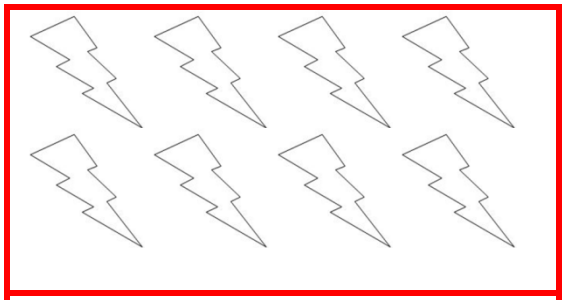

8 - 5 =

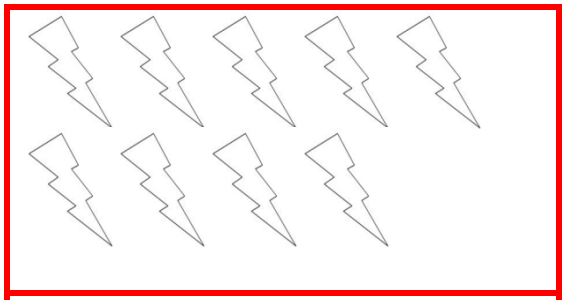

9 - 3 =

Minus LØSNING

Sæt streg over figurerne og skriv det rigtige tal.

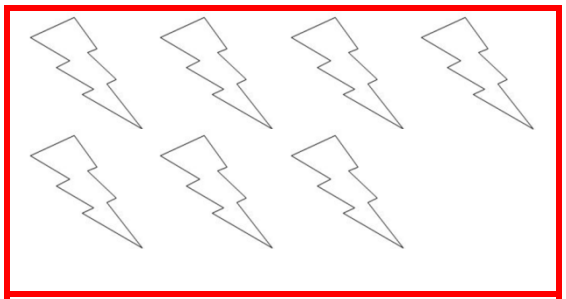

7 - 5 = 3

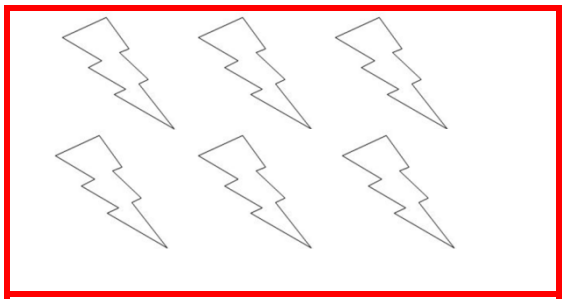

6 - 1 = 5

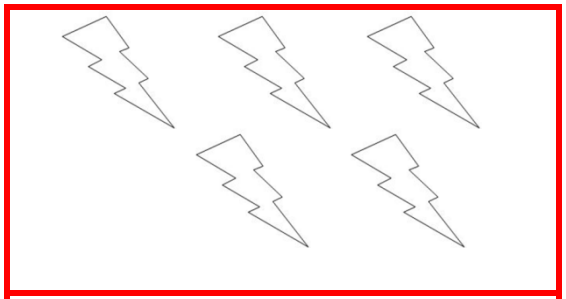

5 - 3 = 2

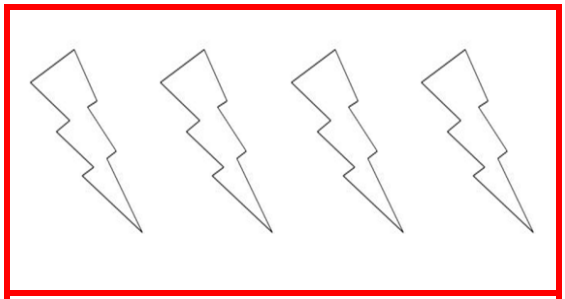

4 - 4 = 0

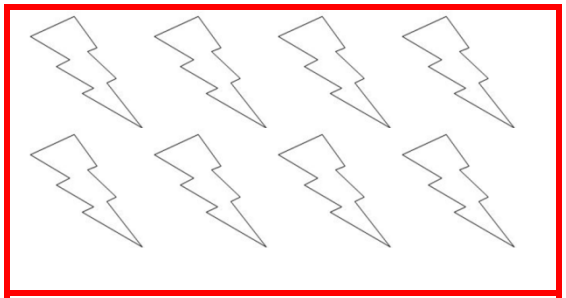

8 - 5 = 3

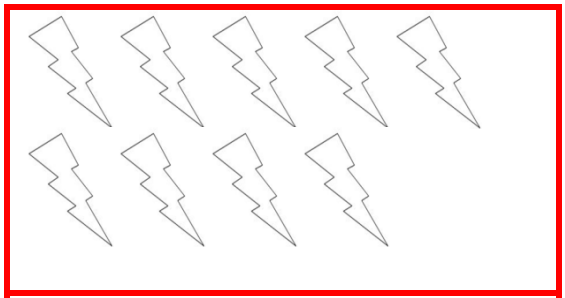

9 - 3 = 6