Minus

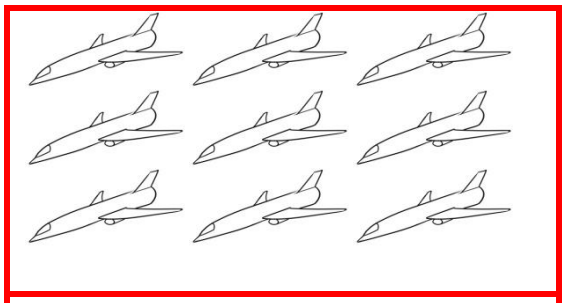

Sæt streg over figurerne og skriv det rigtige tal.

9 - 7 =

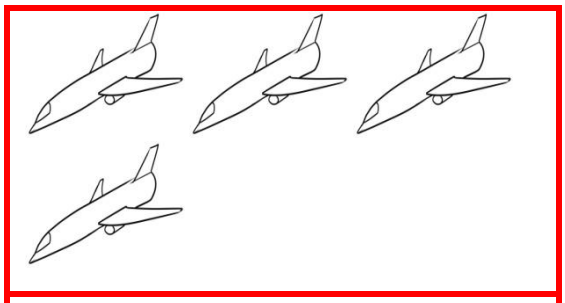

4 - 3 =

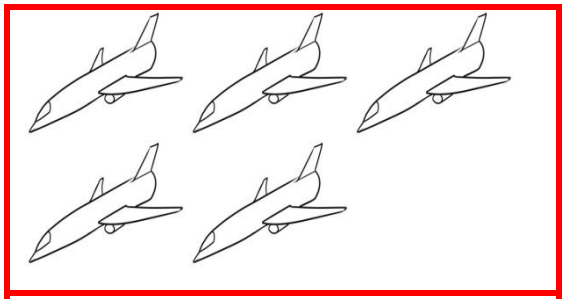

5 - 2 =

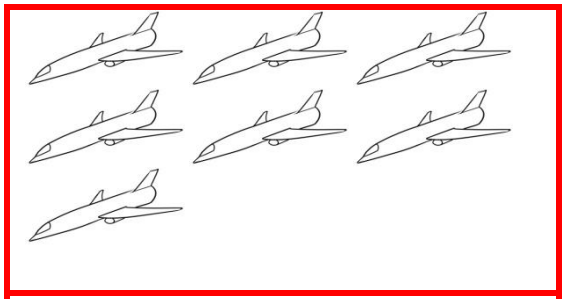

7 - 4 =

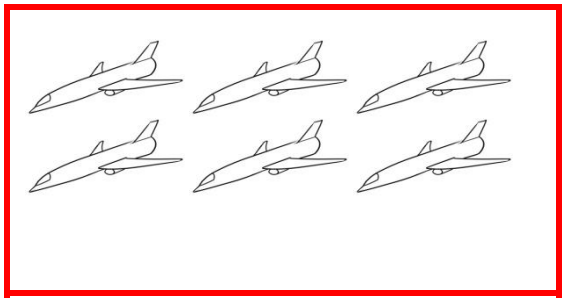

6 - 1 =

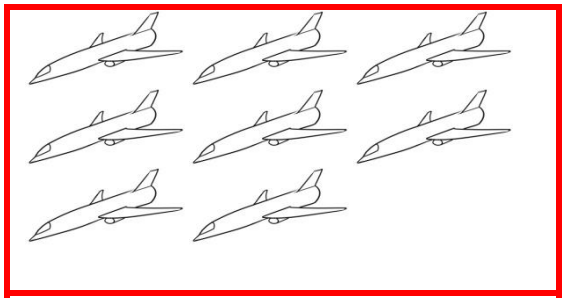

8 - 3 =

Minus LØSNING

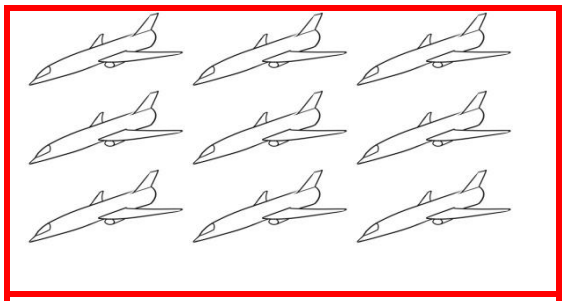

Sæt streg over figurerne og skriv det rigtige tal.

9 - 7 = 2

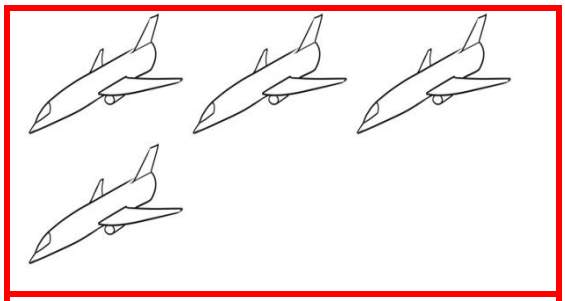

4 - 3 =

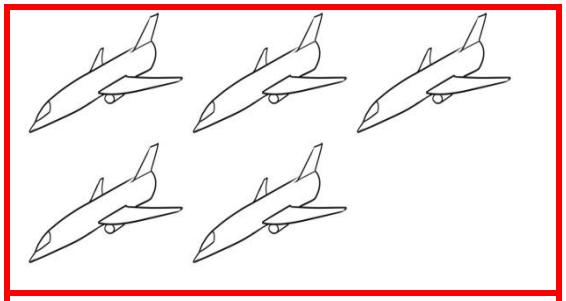

5 - 2 = 3

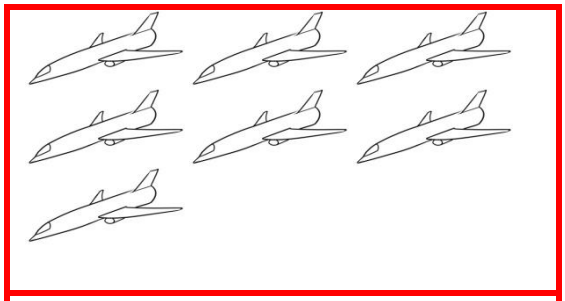

7 - 4 = 3

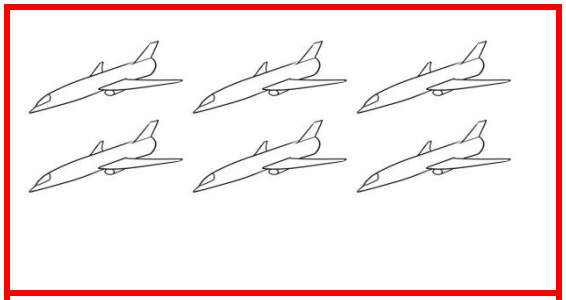

6 - 1 = 5

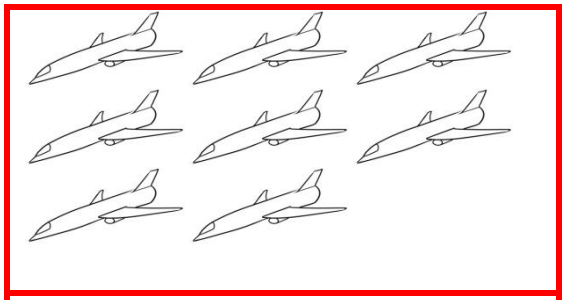

8 - 3 = 5