Minus

Sæt streg over figurerne og skriv det rigtige tal.

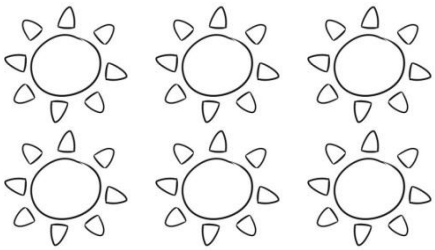

6 - 1 =

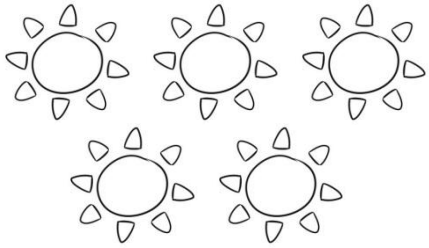

5 - 4 =

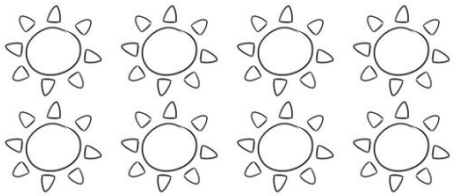

8 - 3 =

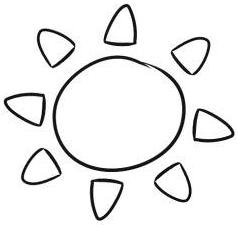

1 - 0 =

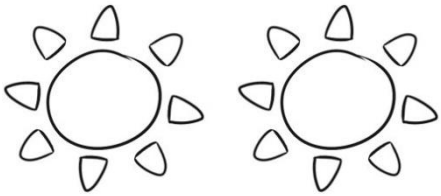

2 - 2 =

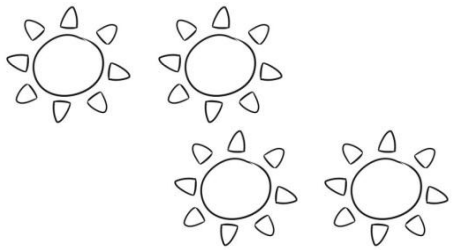

4 - 3 =

Minus LØSNING

Sæt streg over figurerne og skriv det rigtige tal.

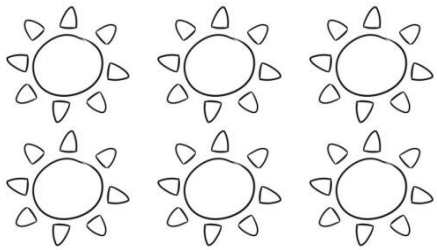

6 - 1 = 5

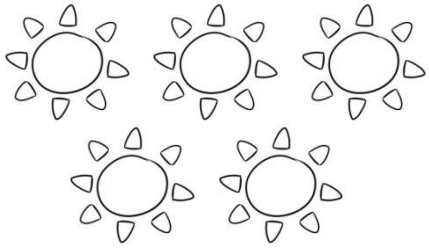

5 - 4 = 1

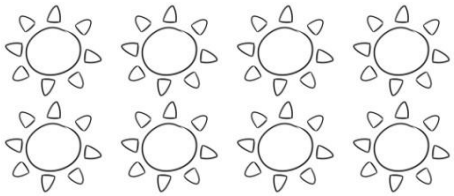

8 - 3 = 5

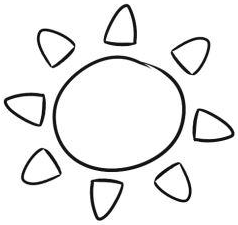

1 - 0 = 1

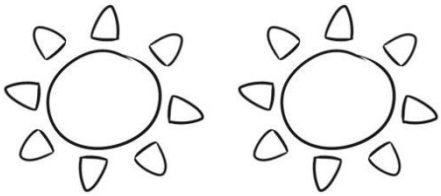

2 - 2 = 0

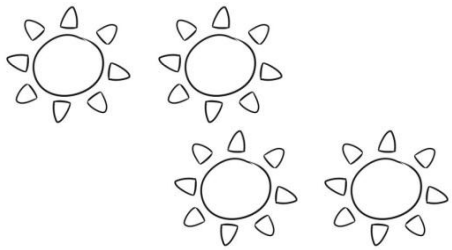

4 - 3 = 1