Minus

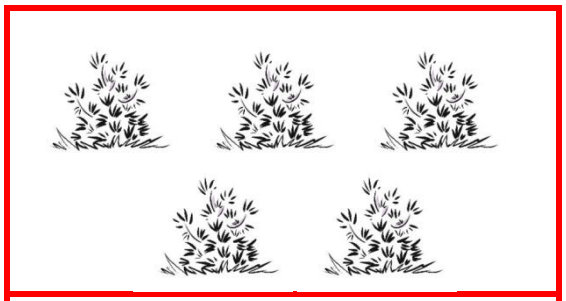

Sæt streg over figurerne og skriv det rigtige tal.

5 - 2 =

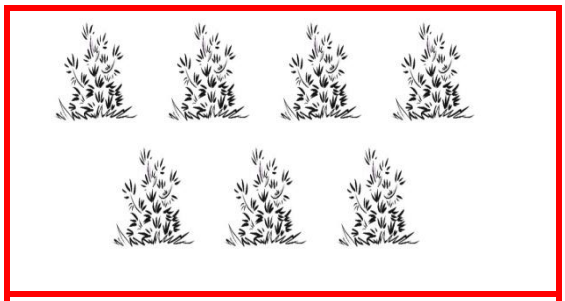

7 - 4 =

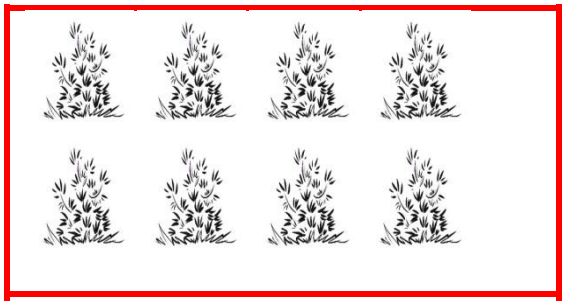

8 - 4 =

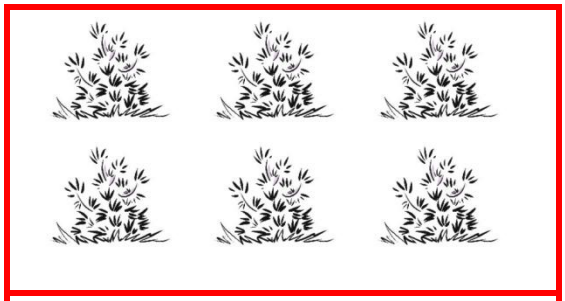

6 - 4 =

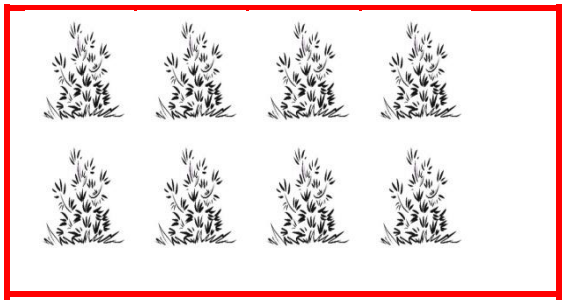

8 - 3 =

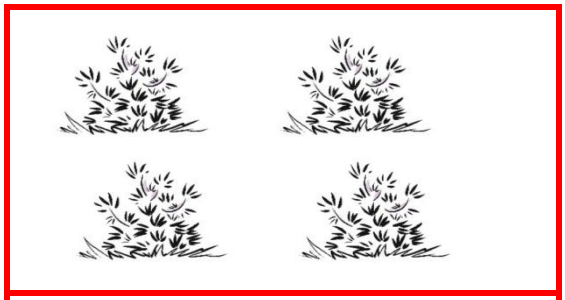

4 - 1 =

Minus LØSNING

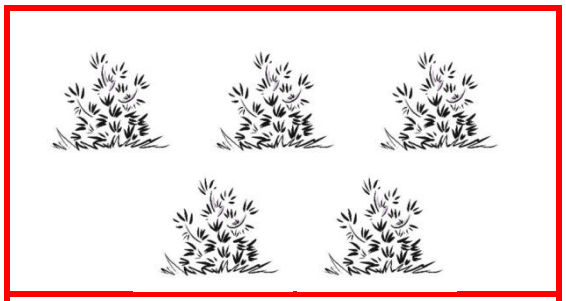

Sæt streg over figurerne og skriv det rigtige tal.

5 - 2 = 3

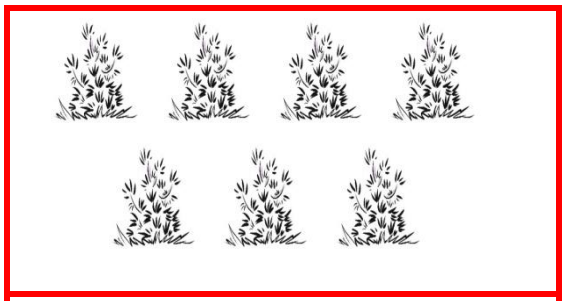

7 - 4 = 3

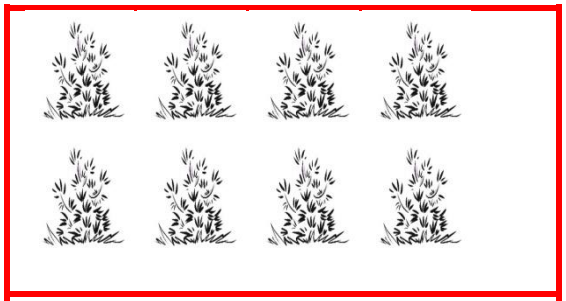

8 - 4 = 4

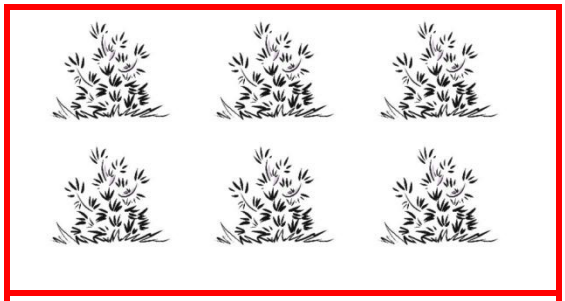

6 - 4 = 2

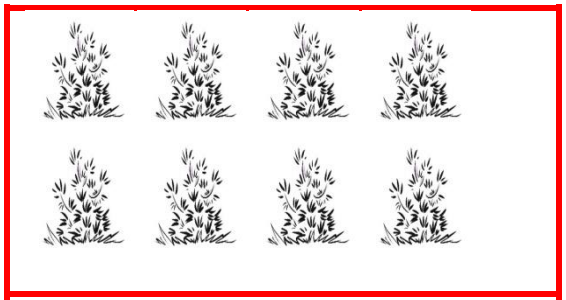

8 - 3 = 5

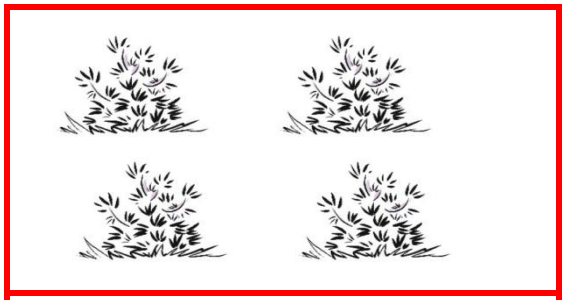

4 - 1 = 3