# Minus

Sæt streg over figurerne og skriv det rigtige tal.

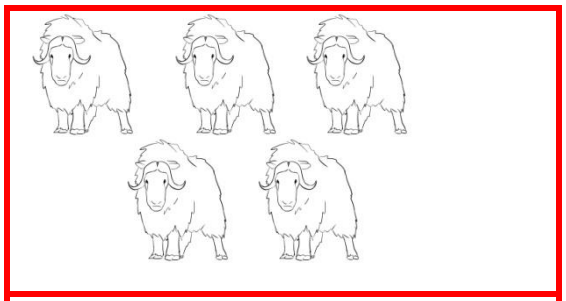

5 - 4 =

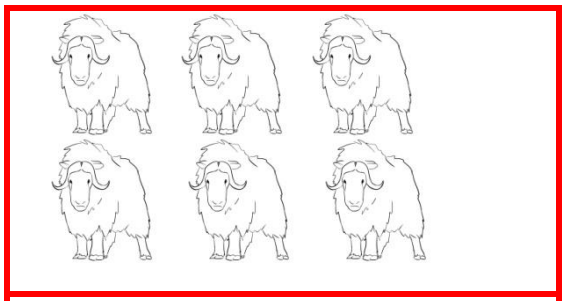

6 - 4 =

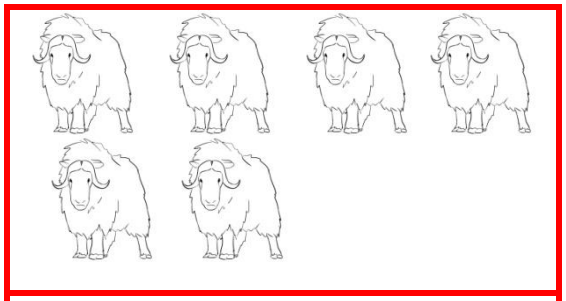

6 - 3 =

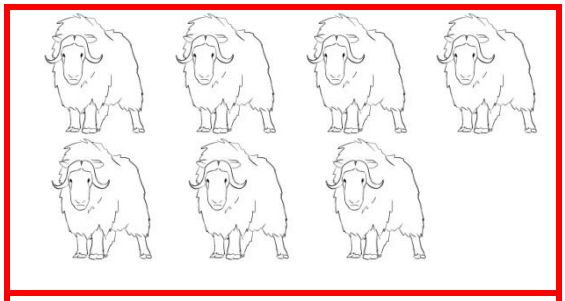

7 - 2 =

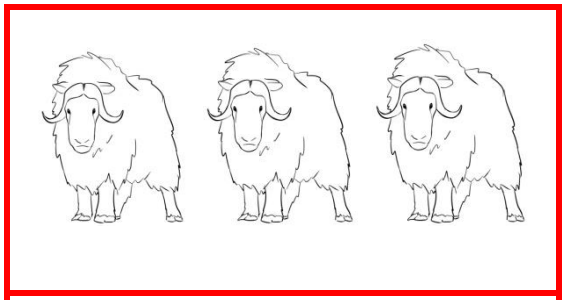

3 - 2 =

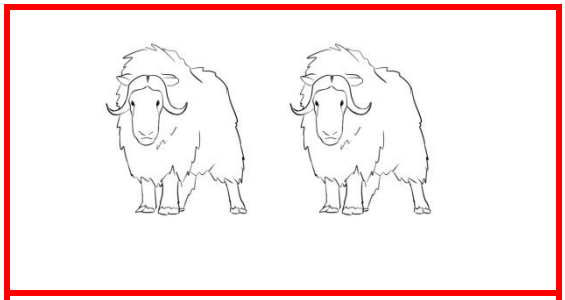

2 - 2 =

# Minus LØSNING

Sæt streg over figurerne og skriv det rigtige tal.

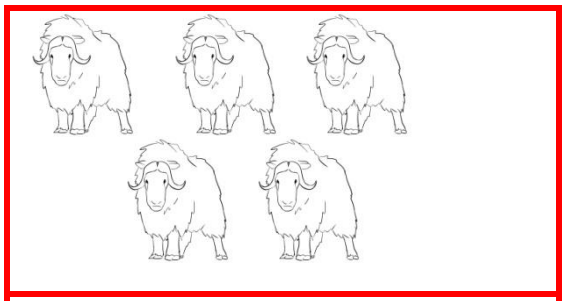

5 - 4 = 1

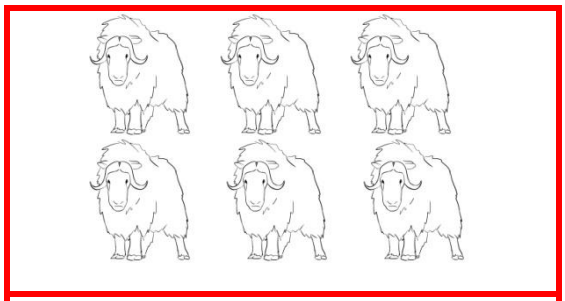

6 - 4 = 2

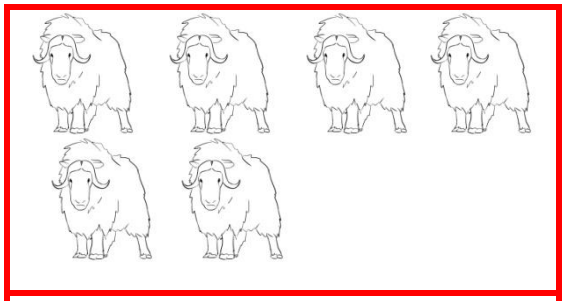

6 - 3 = 3

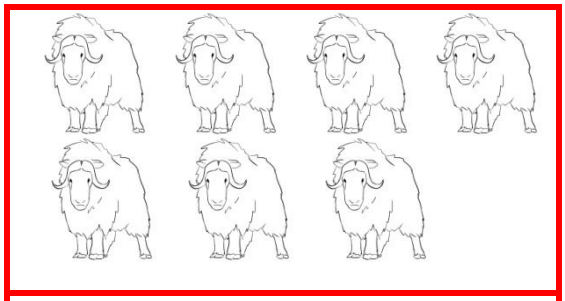

7 - 2 = 5

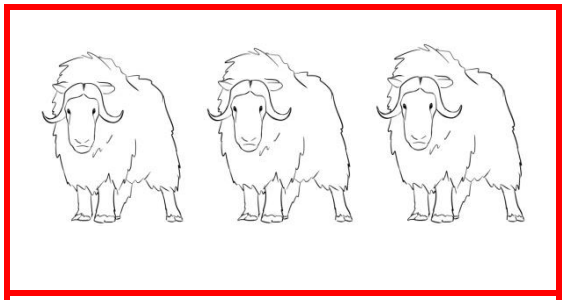

3 - 2 = 1

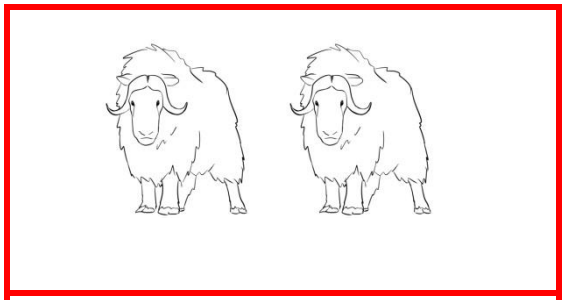

2 - 2 = 0