Minus

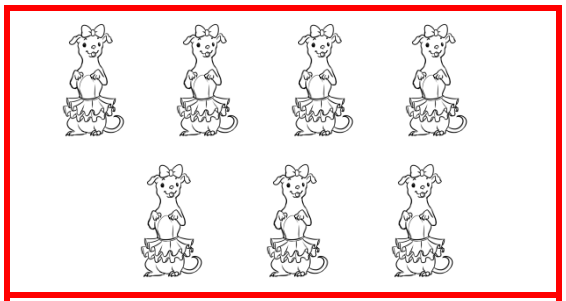

Sæt streg over figurerne og skriv det rigtige tal.

7 - 4 =

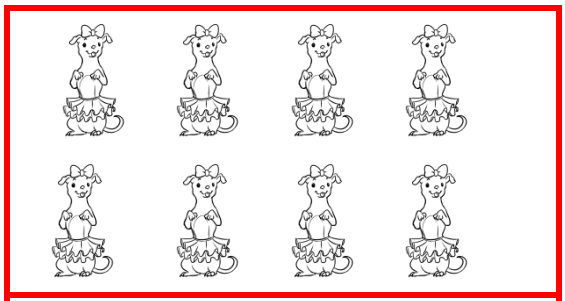

8 - 5 =

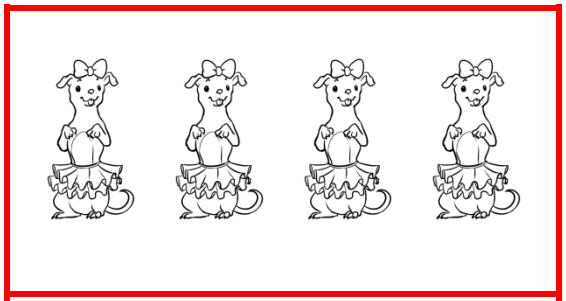

4 - 3 =

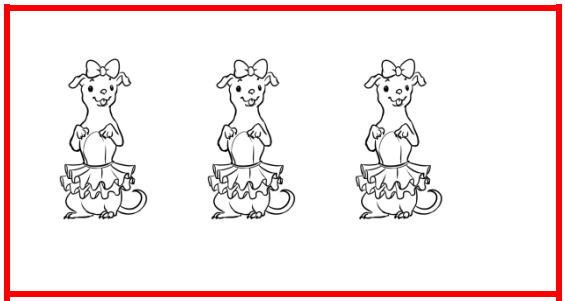

3 - 1 =

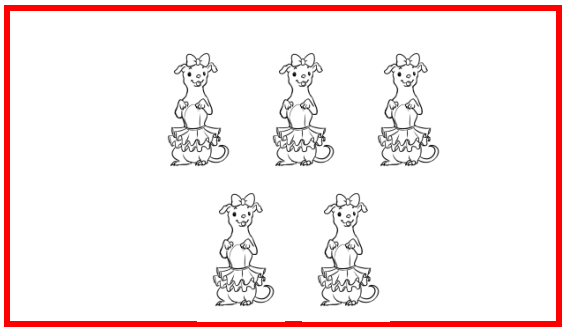

5 - 3 =

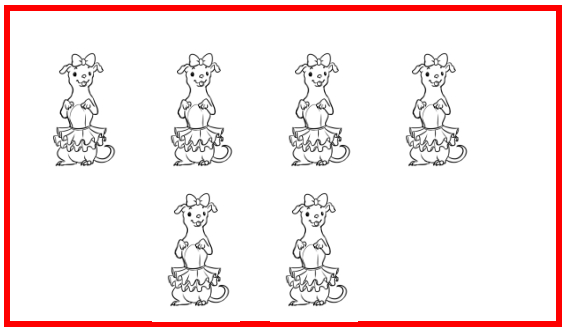

6 - 3 =

Minus LØSNING

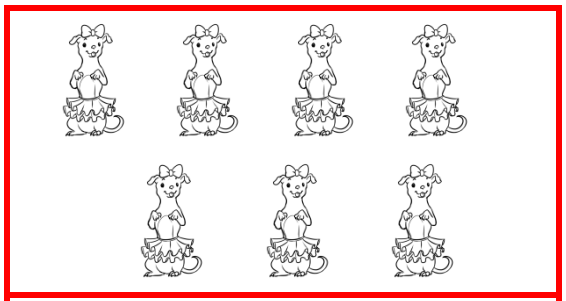

Sæt streg over figurerne og skriv det rigtige tal.

7 - 4 = 3

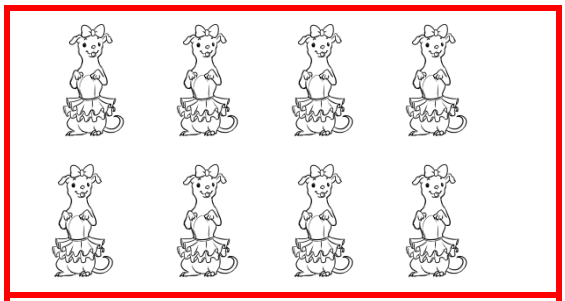

8 - 5 = 3

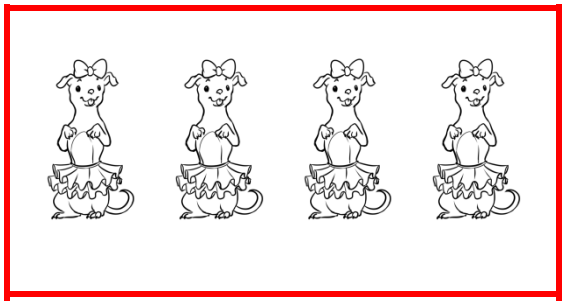

4 - 3 = 1

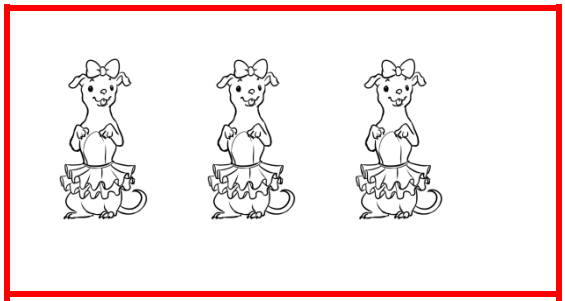

3 - 1 = 2

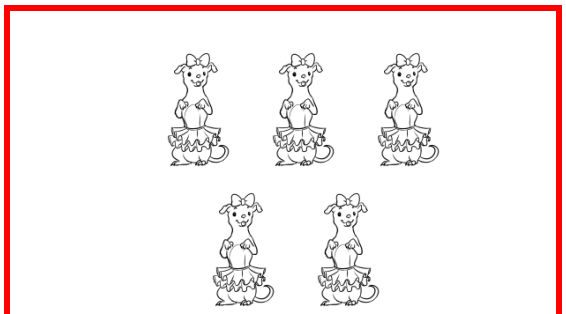

5 - 3 = 2

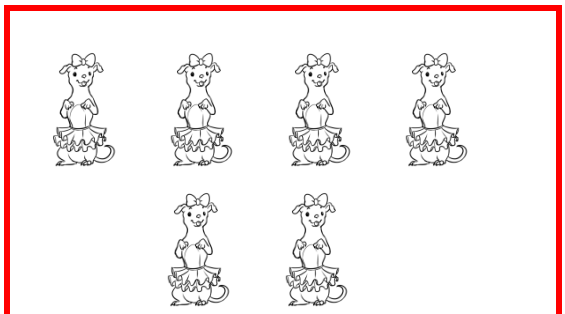

6 - 3 = 3