Minus

Sæt streg over figurerne og skriv det rigtige tal.

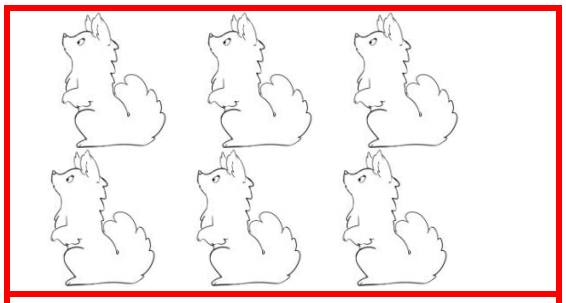

6 - 2 =

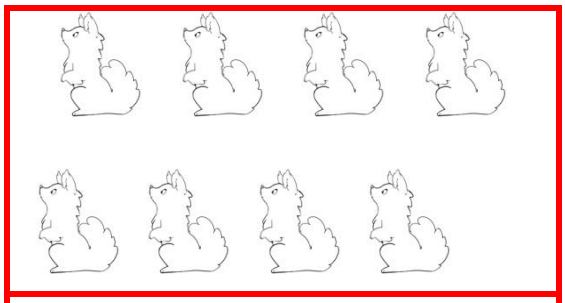

8 - 4 =

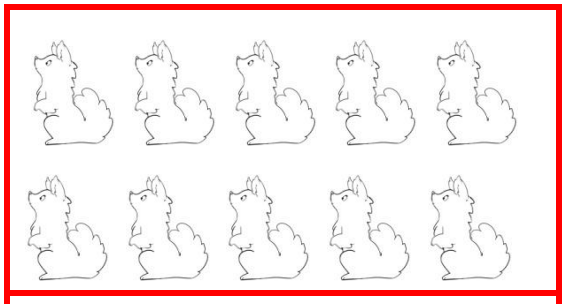

10 - 3 =

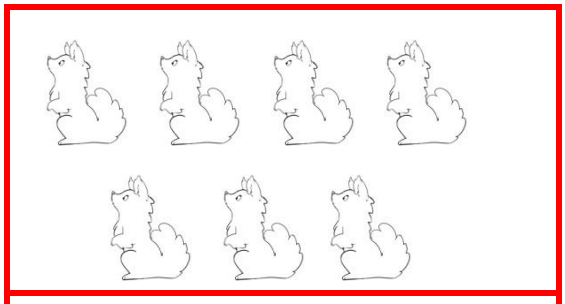

7 - 3 =

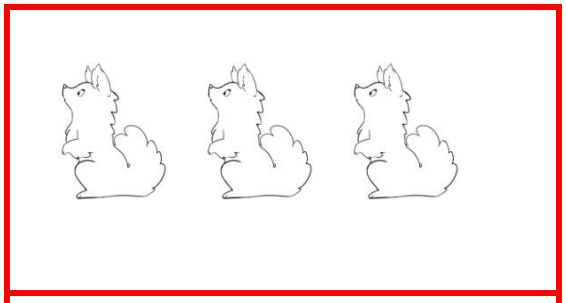

3 - 1 =

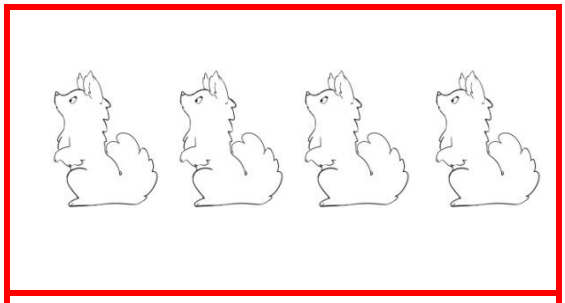

4 - 3 =

Minus LØSNING

Sæt streg over figurerne og skriv det rigtige tal.

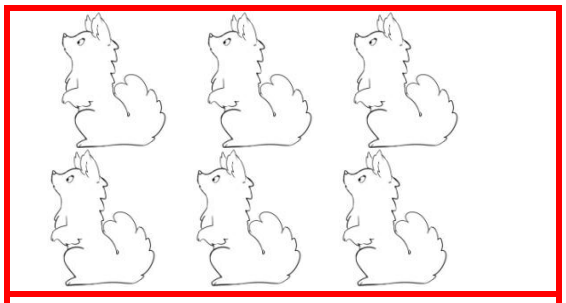

6 - 2 = 4

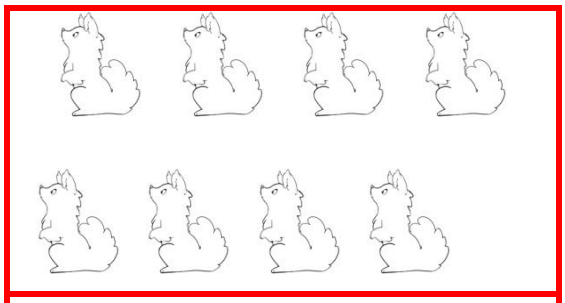

8 - 4 = 4

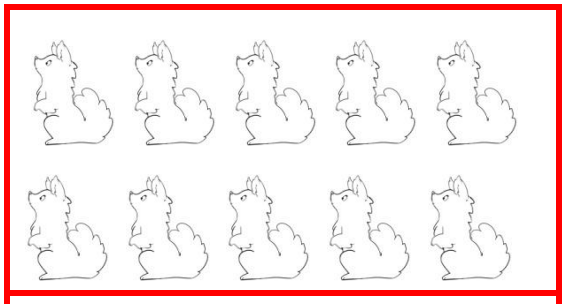

10 - 3 = 7

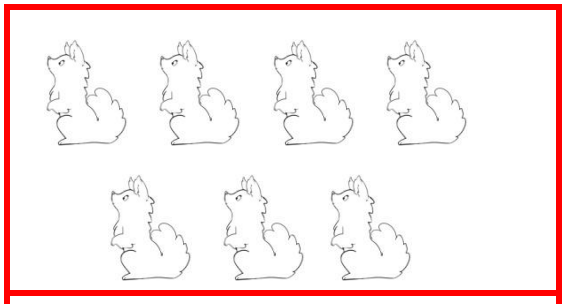

7 - 3 = 4

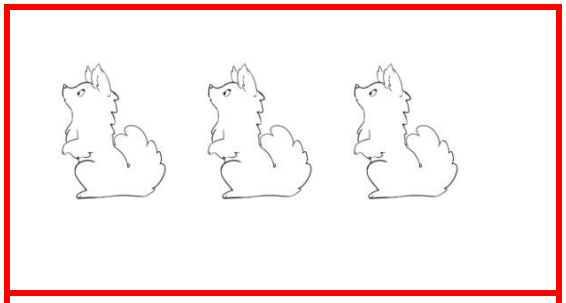

3 - 1 = 2

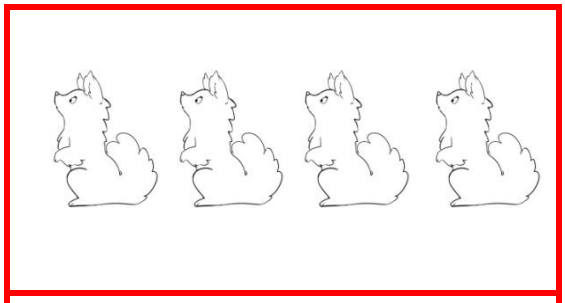

4 - 3 = 1