Kan du tælle hvor mange af hver figur?

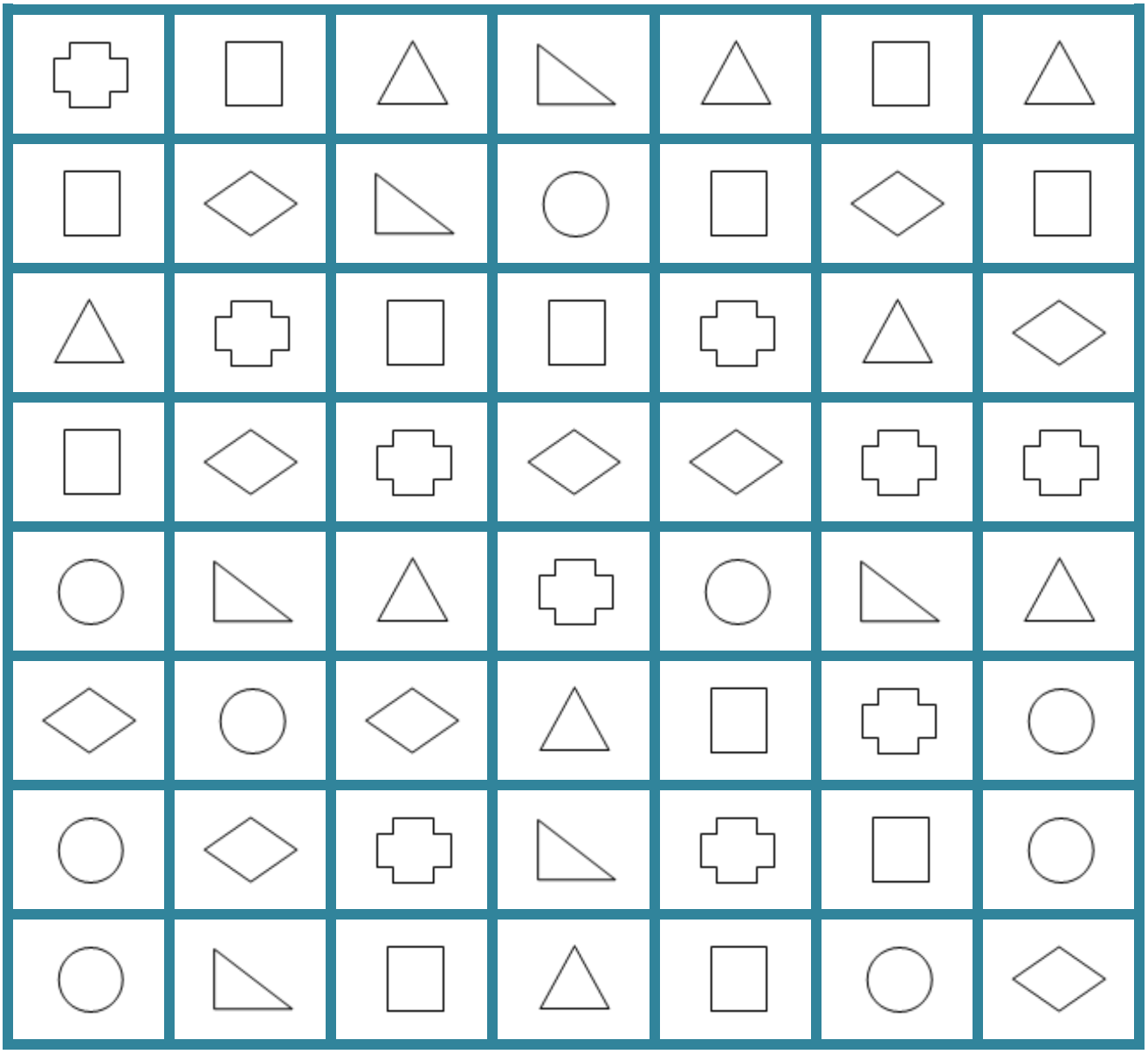

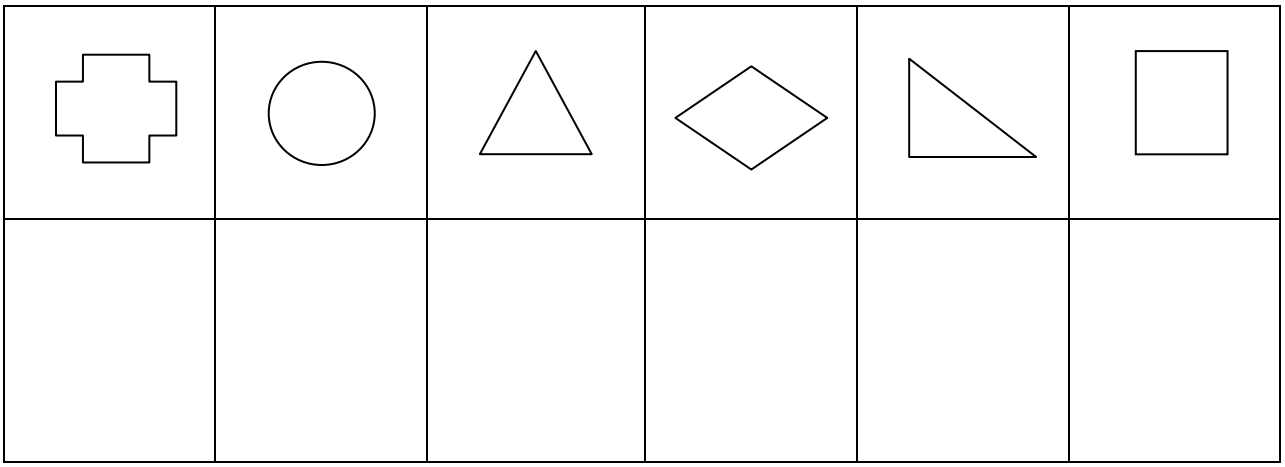

Kan du tælle hvor mange af hver figur? LØSNING

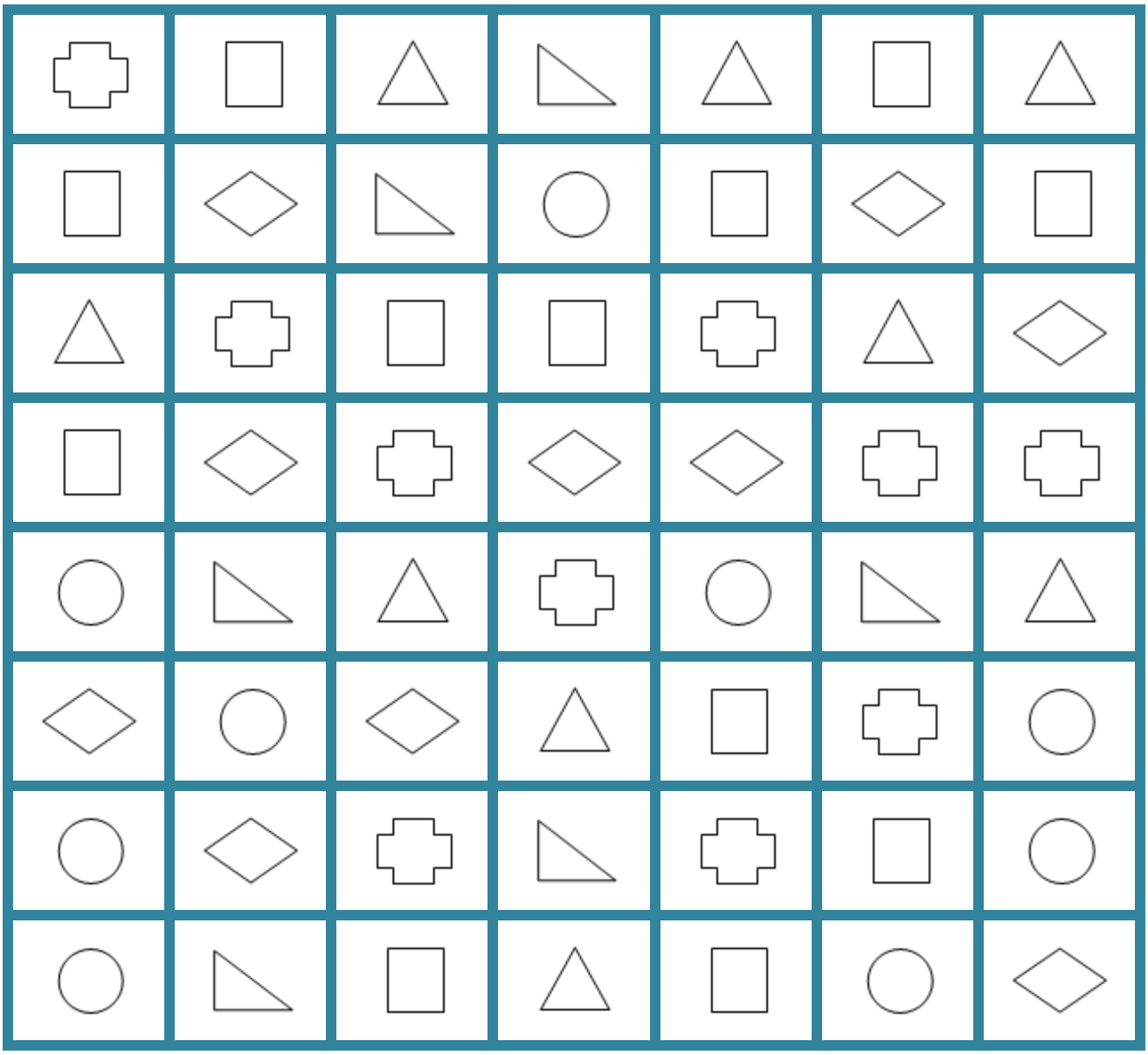

10	9	9	10	6	12