Kan du tælle hvor mange af hver figur?

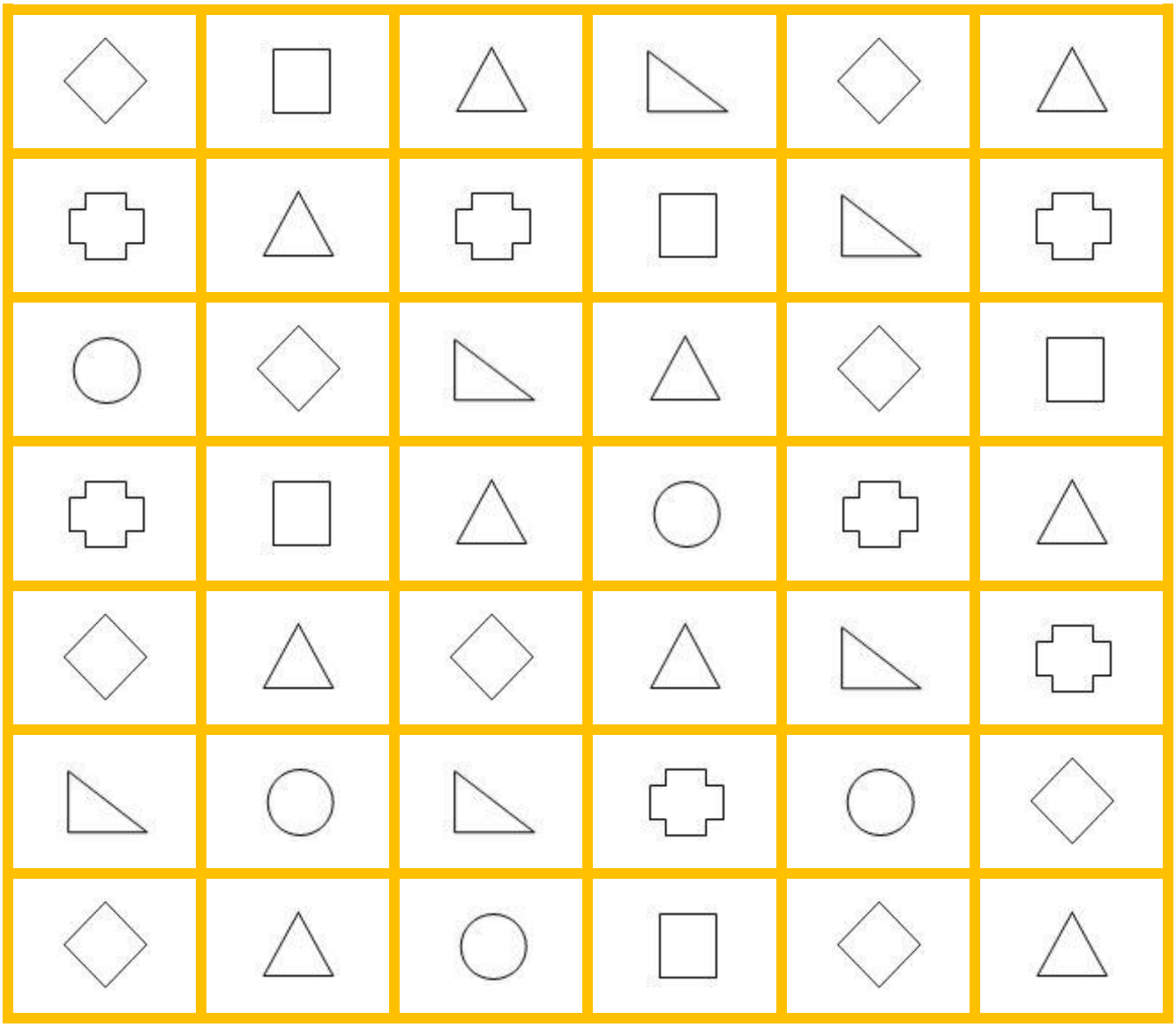

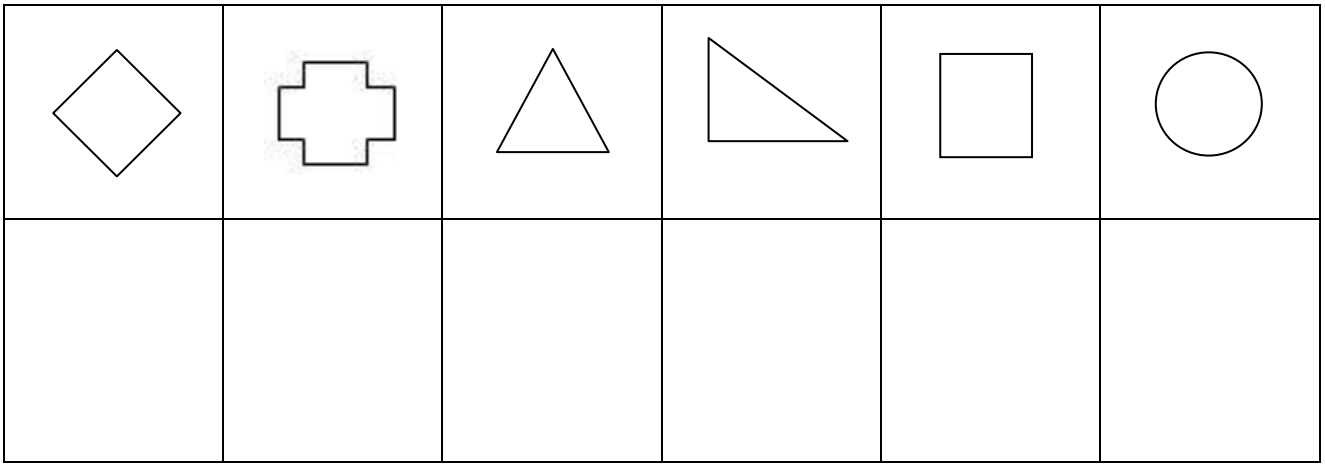

Kan du tælle hvor mange af hver figur? LØSNING

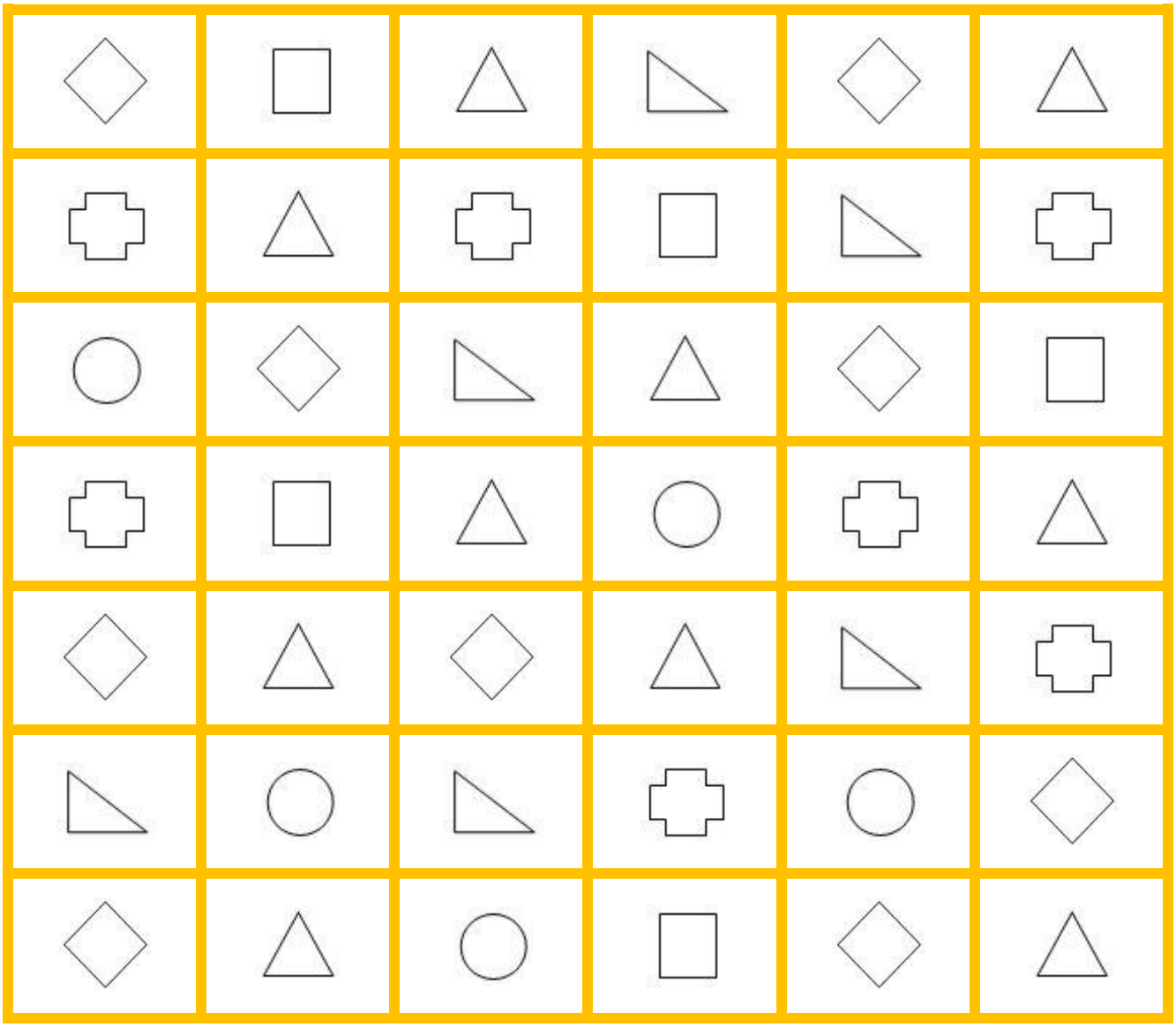

9	7	10	6	5	5