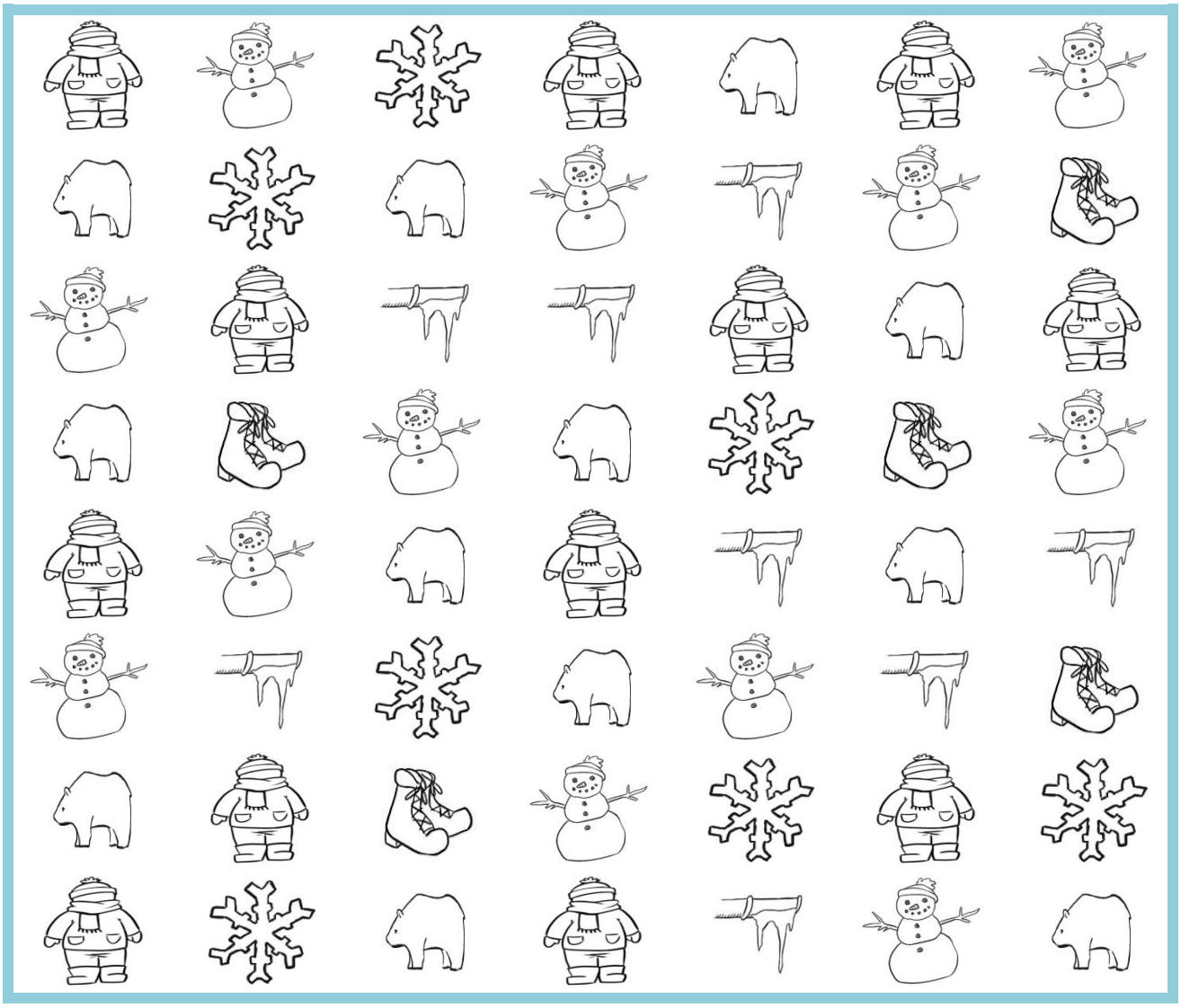

Kan du tælle hvor mange af hver figur?

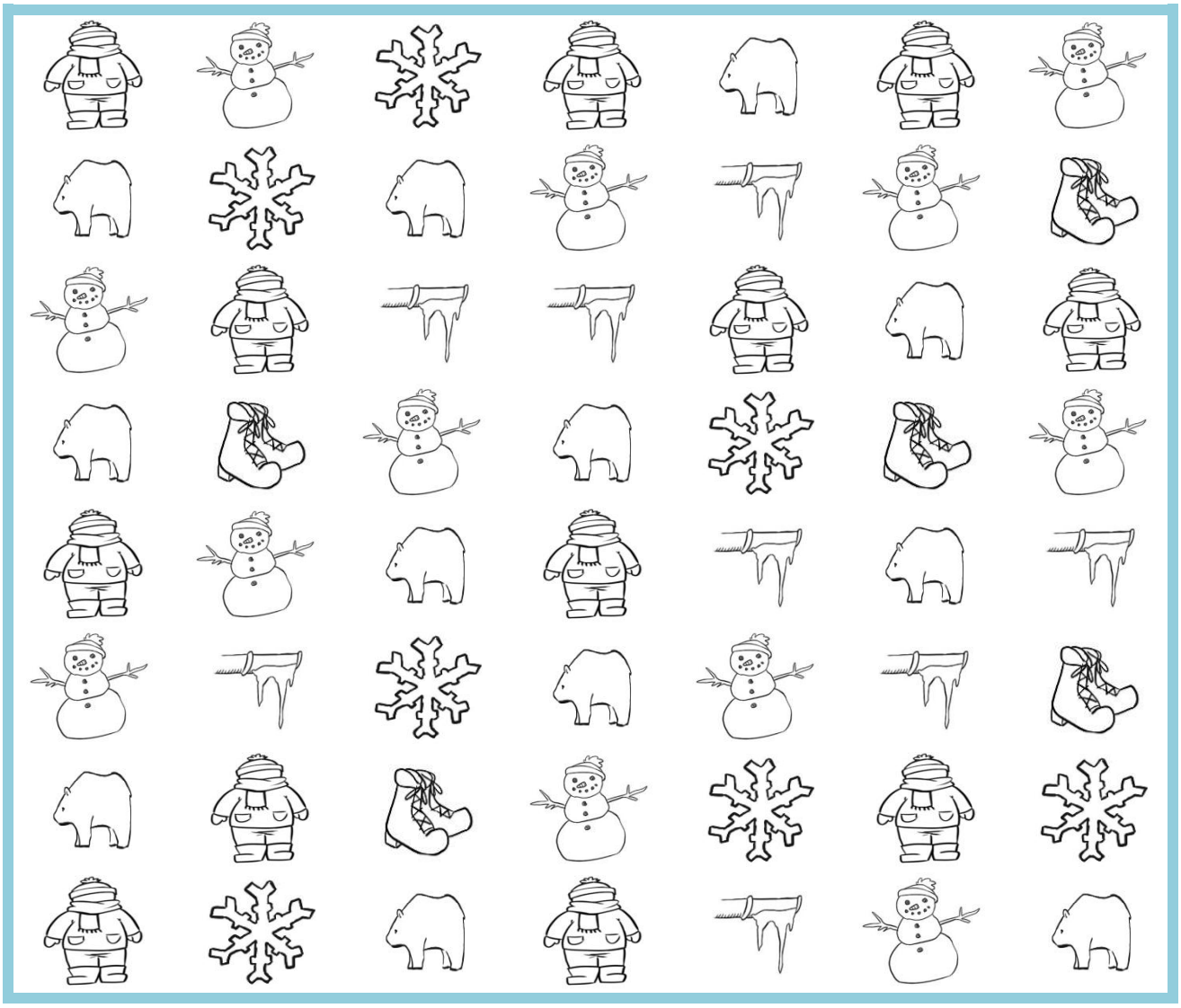

Kan du tælle hvor mange af hver figur? Løsning

11	7	5	8	12	12