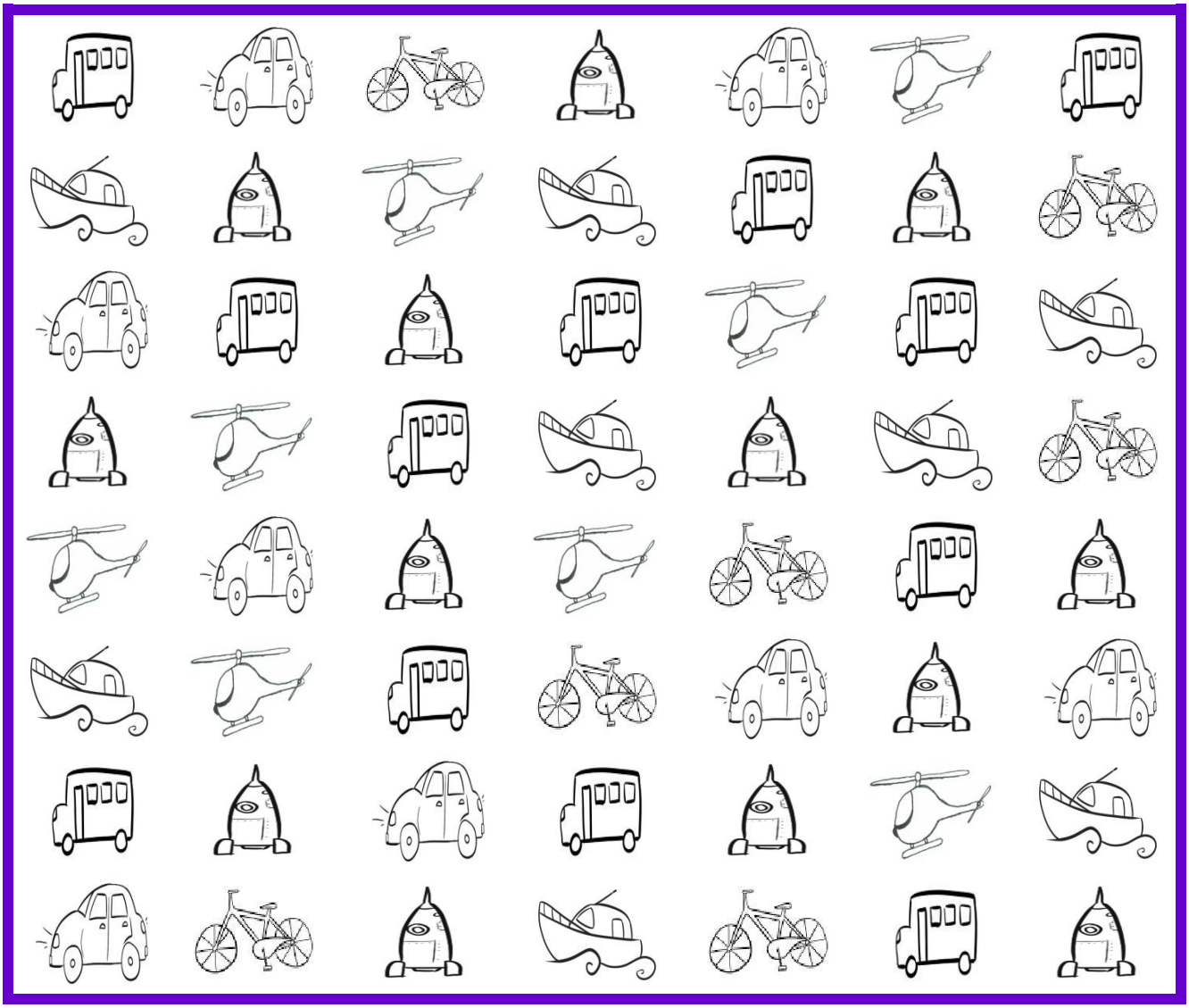

Kan du tælle hvor mange af hver figur?

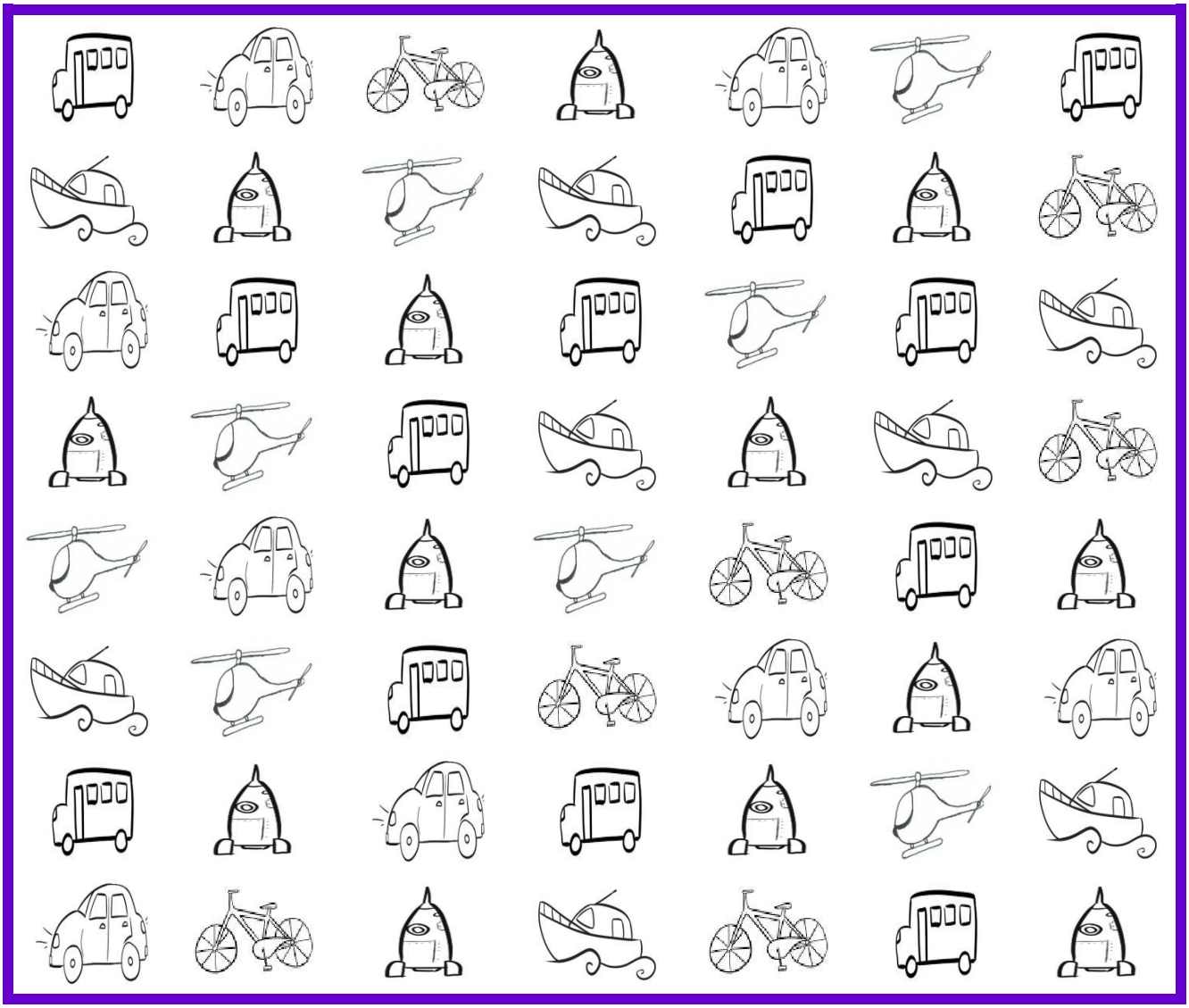

Kan du tælle hvor mange af hver figur?

8	8	12	7	8	12