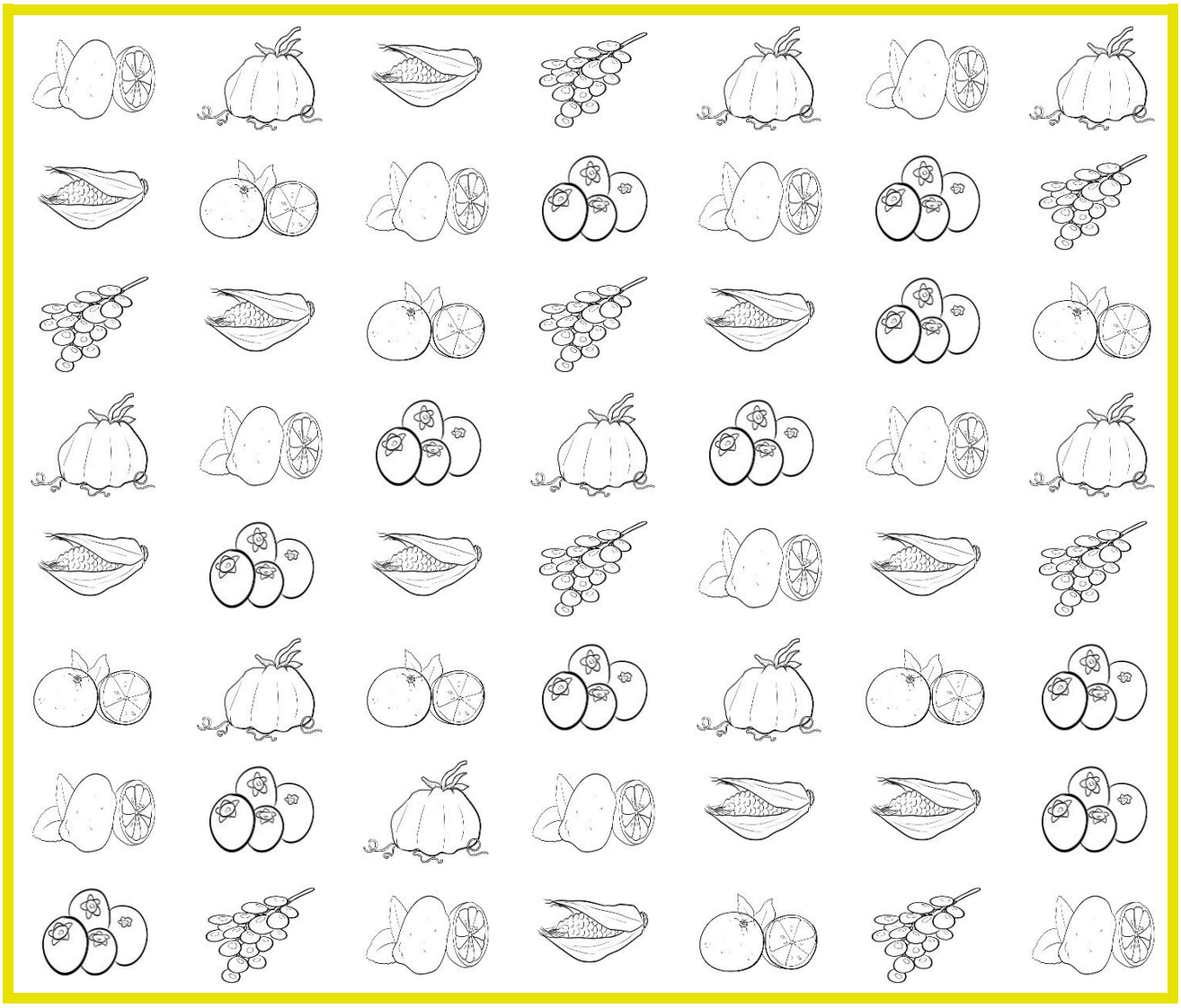

Kan du tælle hvor mange af hver figur?

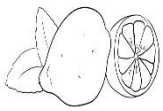	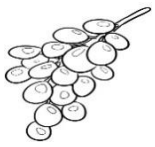	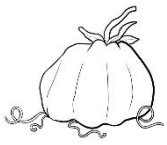	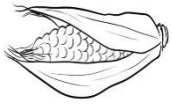	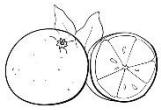	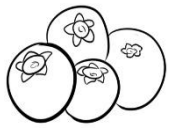

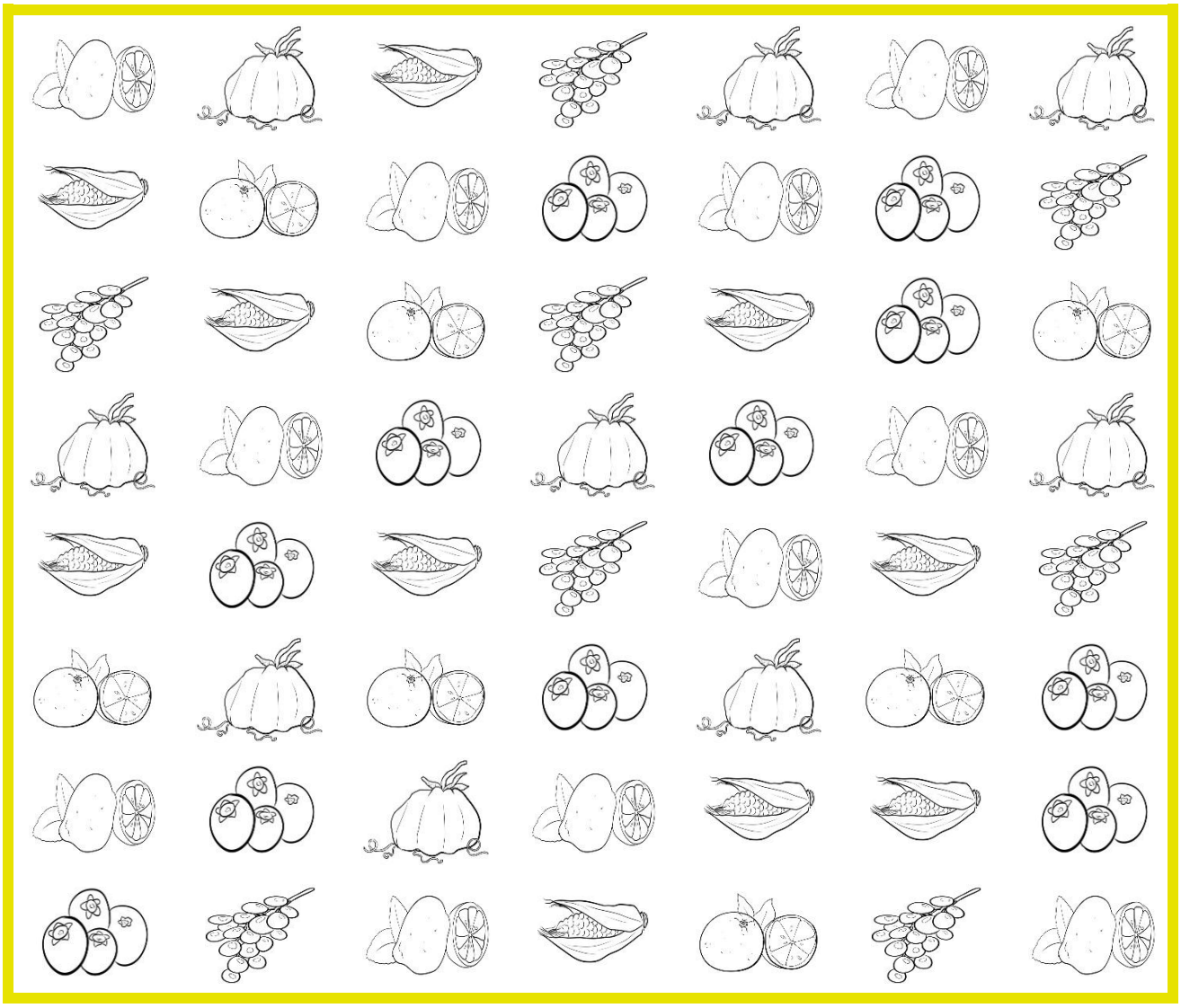

Kan du tælle hvor mange af hver figur? Løsning

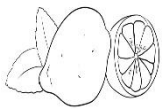	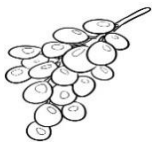	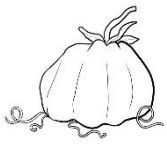	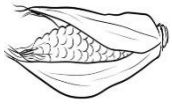	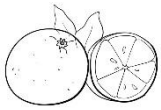	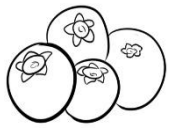
11	8	9	10	7	11