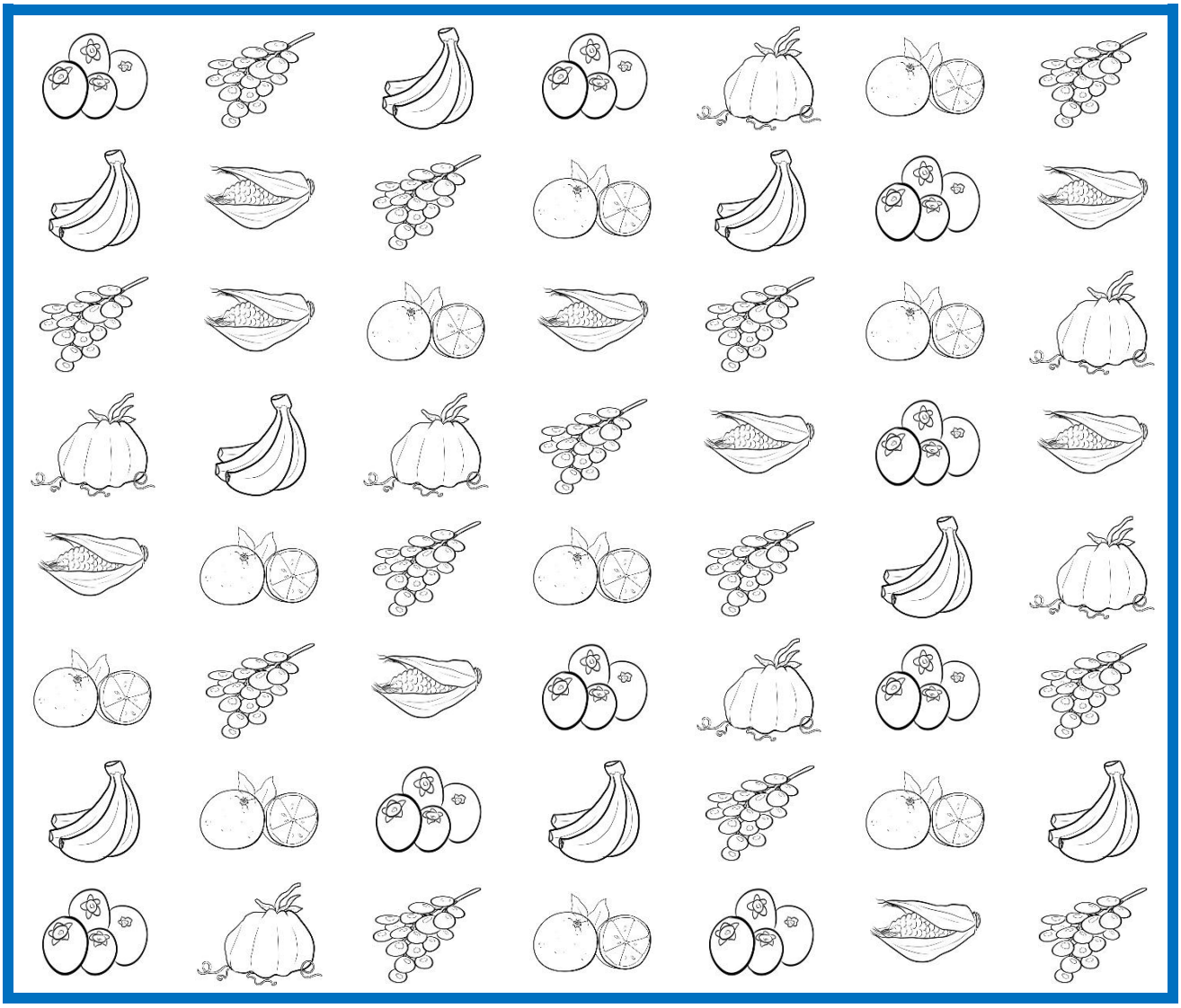

Kan du tælle hvor mange af hver figur?

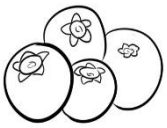	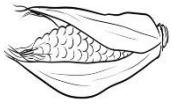	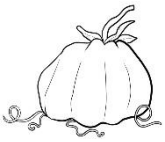	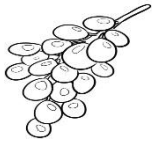	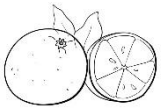	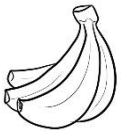

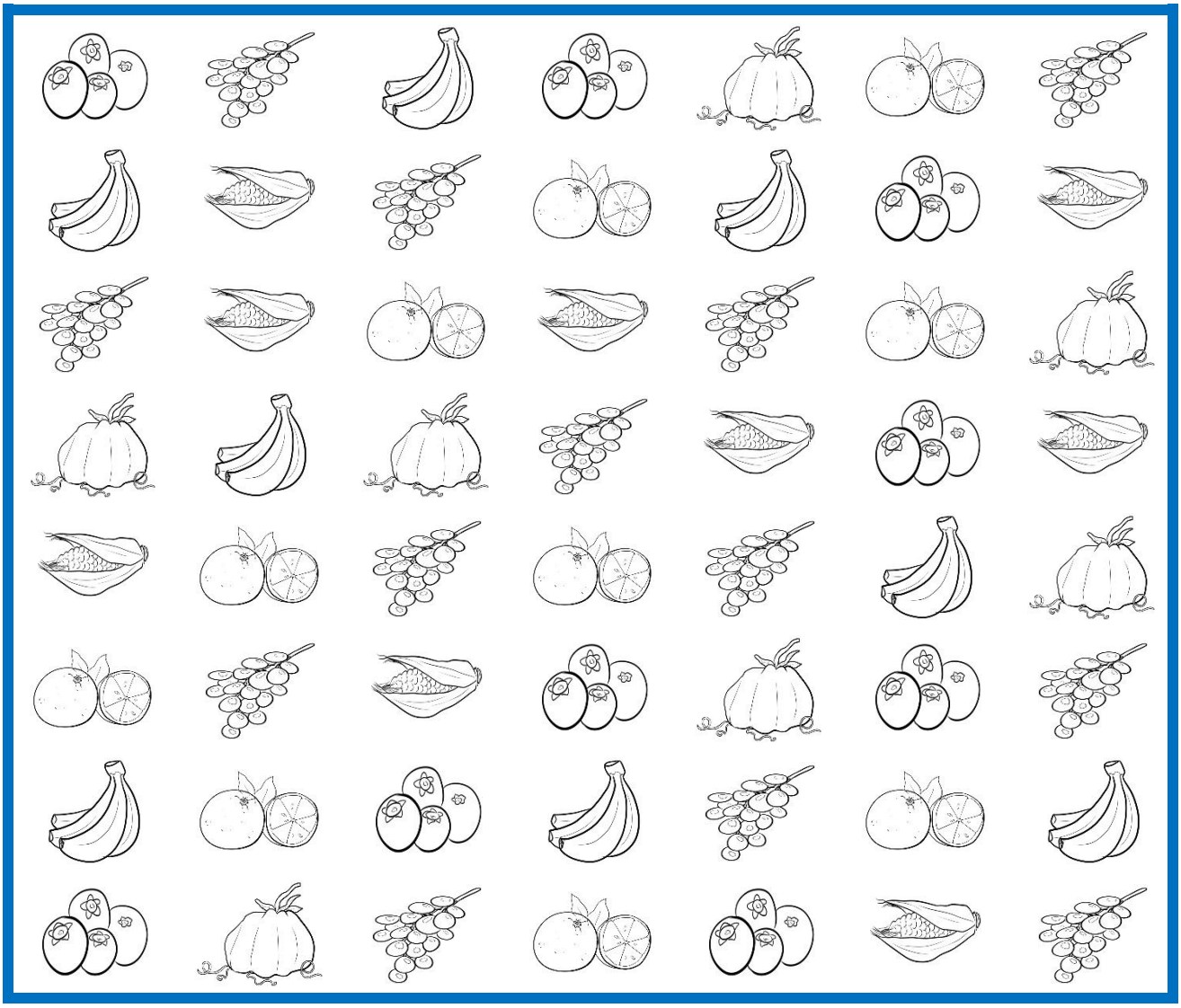

Kan du tælle hvor mange af hver figur? Løsning

8	9	7	13	10	8