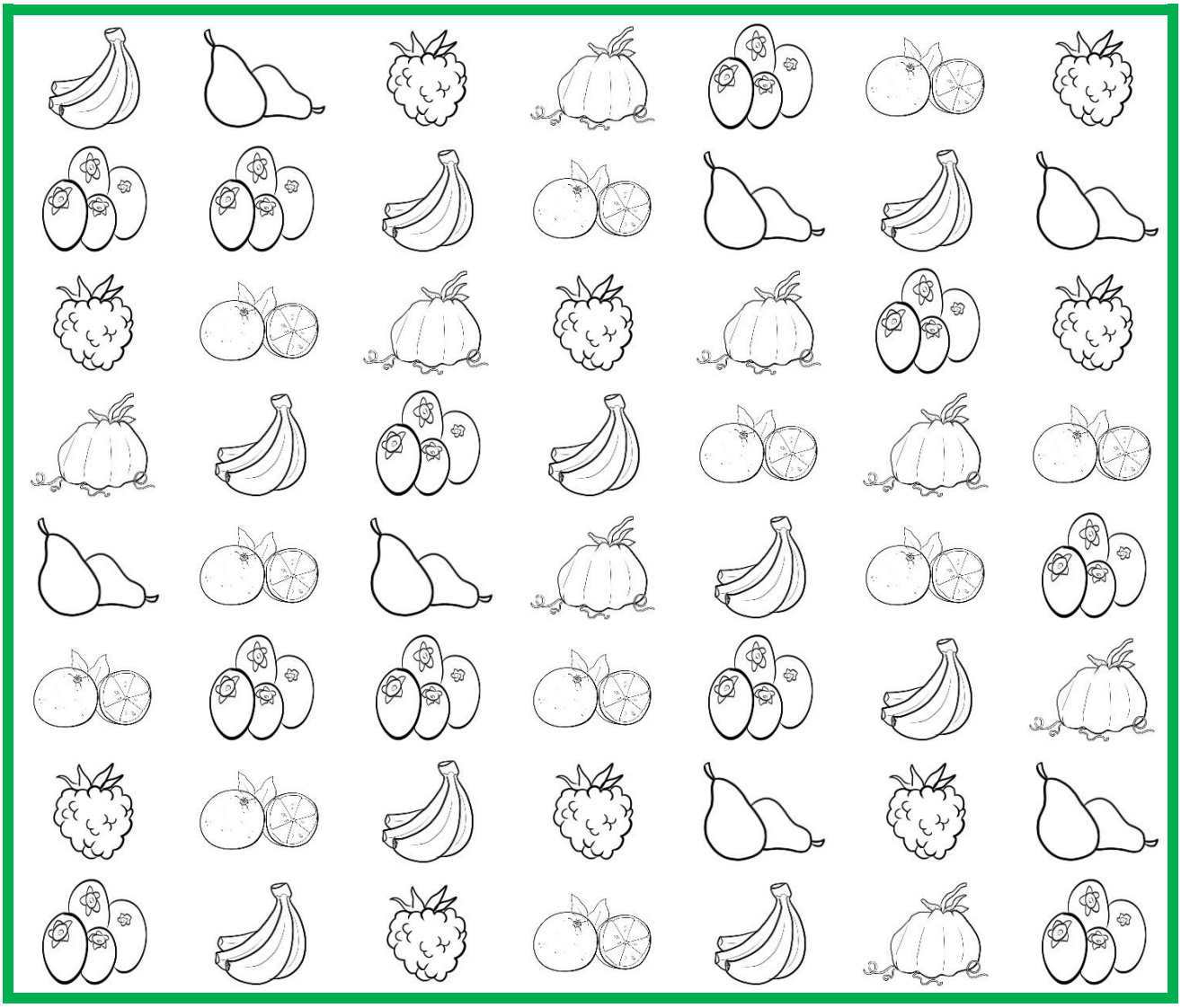

Kan du tælle hvor mange af hver figur?

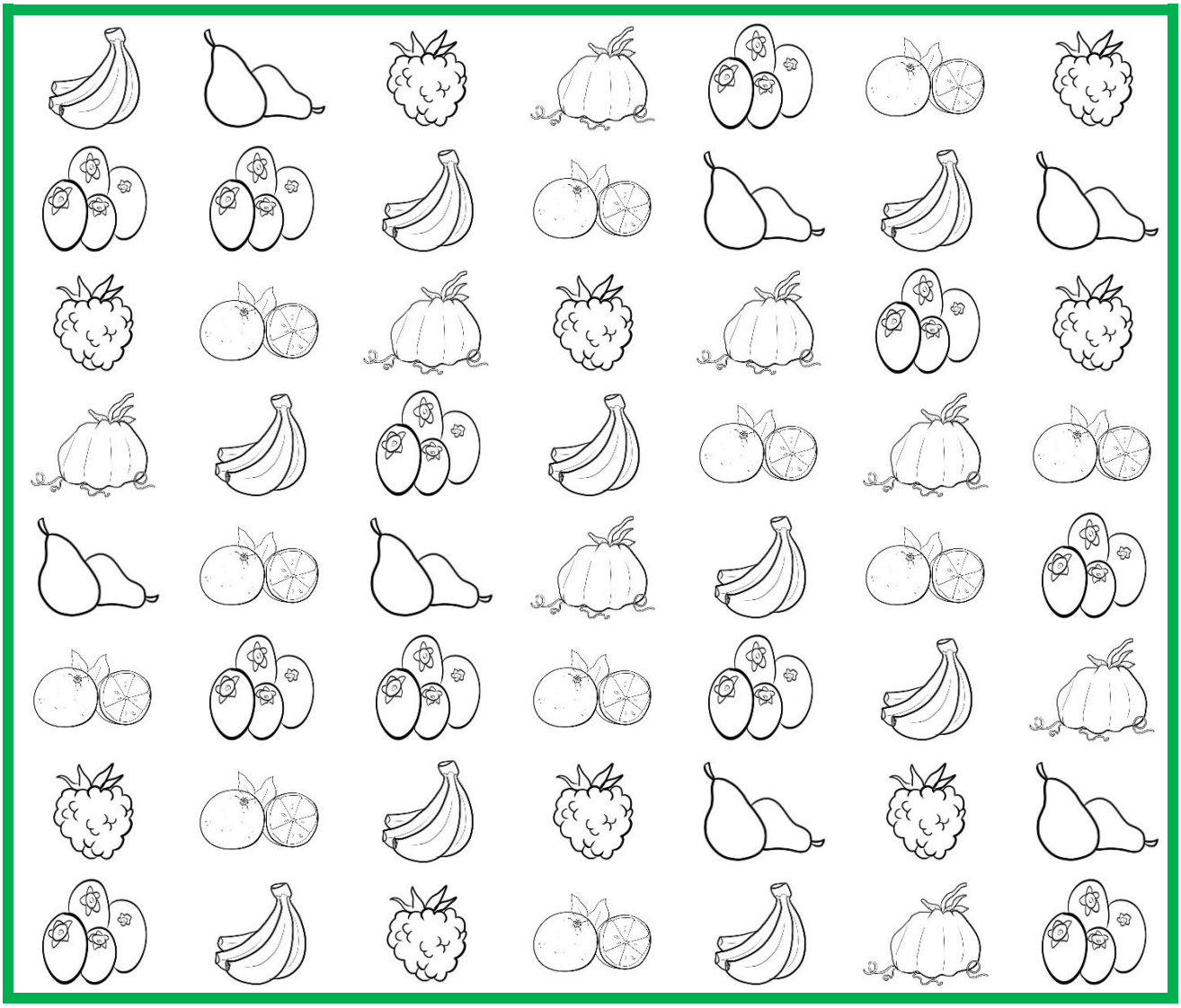

Kan du tælle hvor mange af hver figur? Løsning

11	7	8	9	11	10