















Kan du tælle hvor mange af hver figur?



Kan du tælle hvor mange af hver figur?



					
15	12	5	3	10	11