Hvor mange sider er der på figuren?

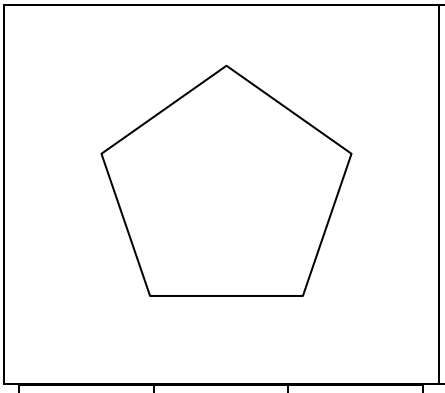

4	5	6

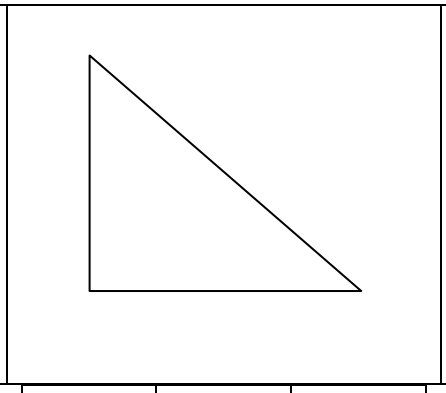

2	3	4

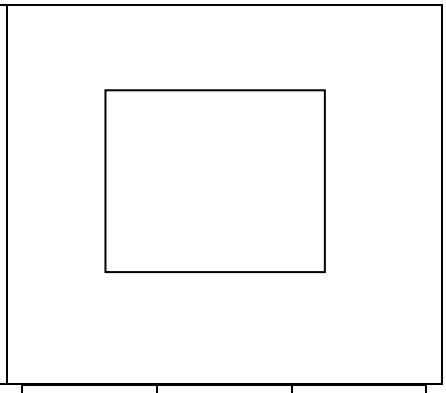

2	3	4

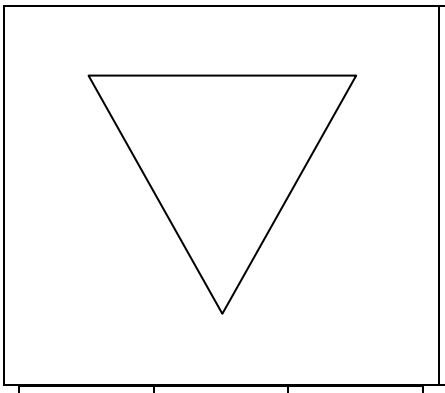

2	3	4

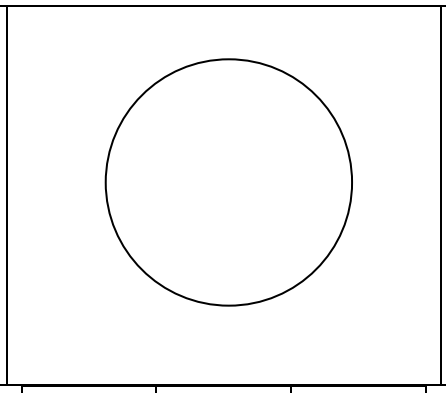

0	1	2

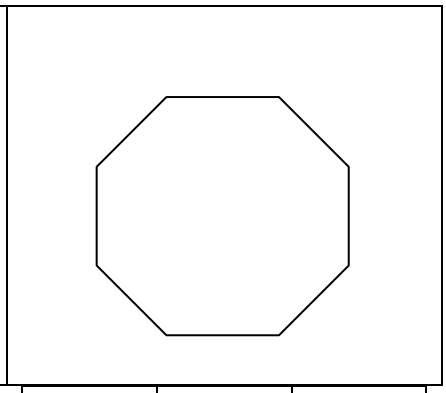

7	8	9

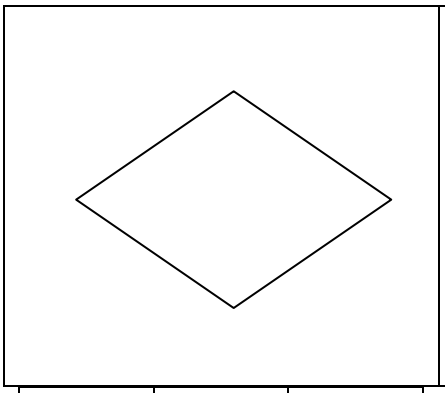

3	4	5

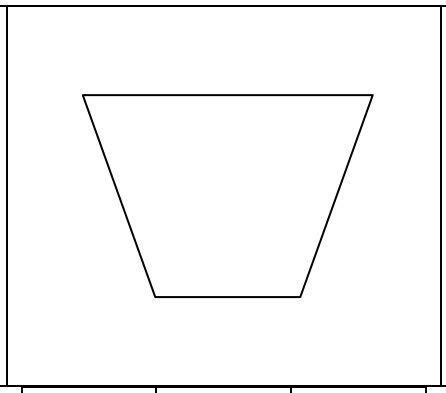

3	4	5

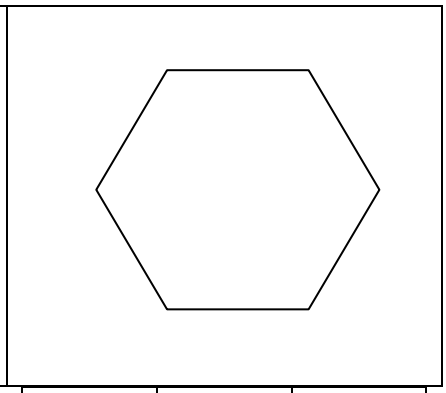

6	7	8

Hvor mange sider er der på figuren? LØSNING

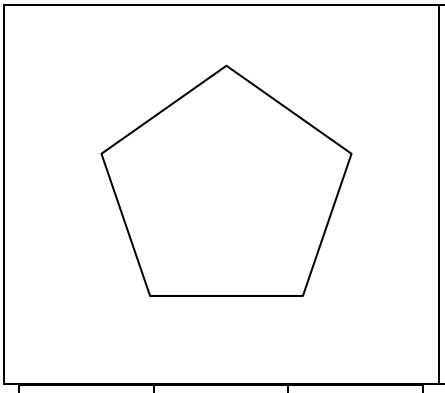

	5	

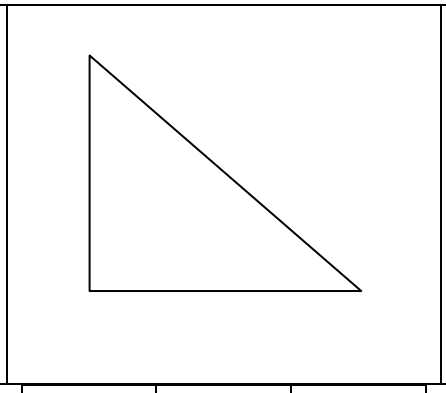

	3	

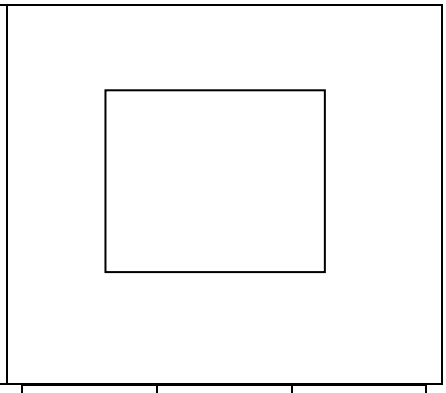

		4

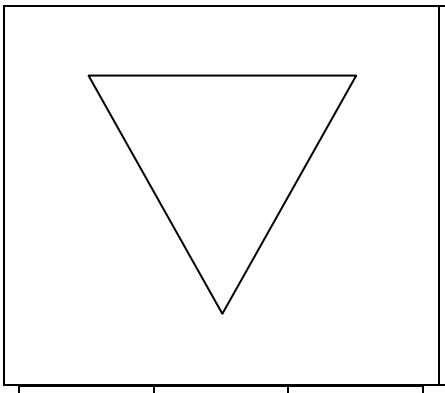

	3	

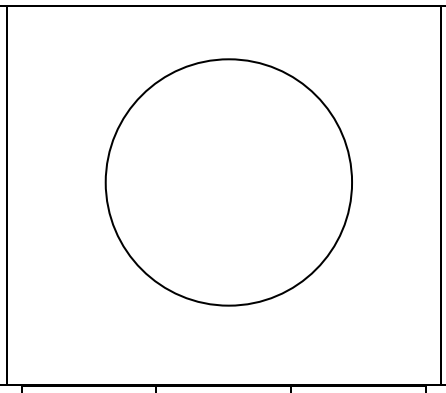

1		

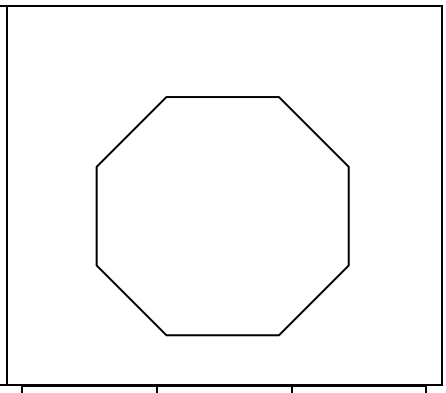

	8	

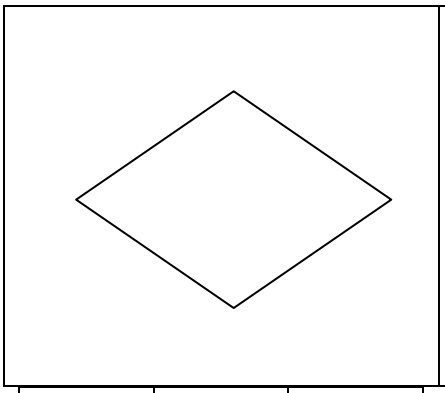

	4	

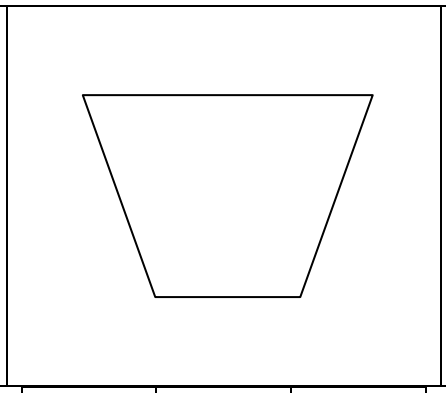

	4	

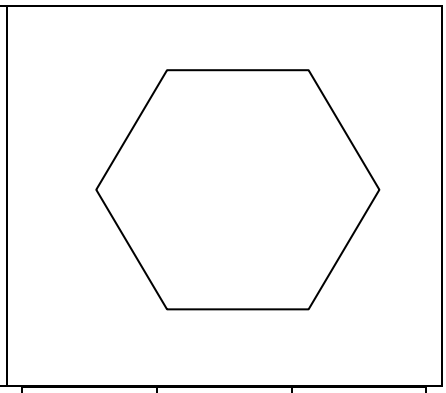

6		