Hvor mange sider er der på figuren?

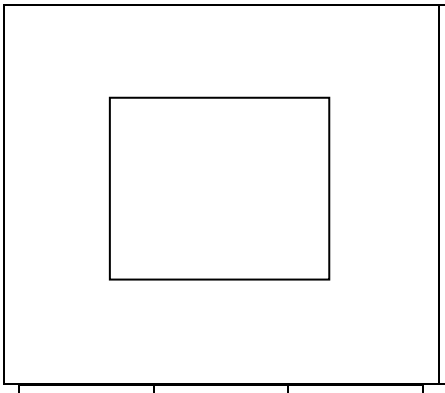

3	4	5

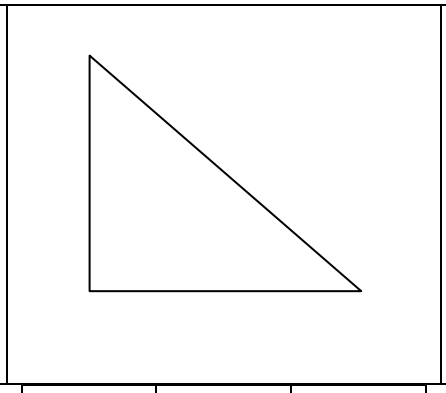

4	3	6

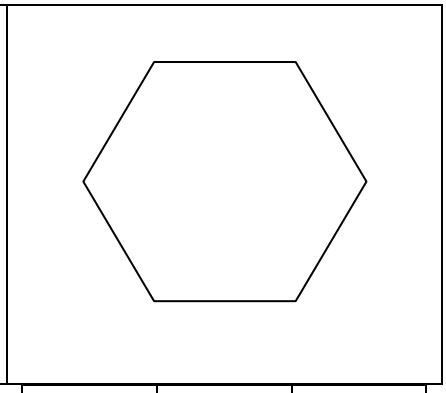

4	5	6

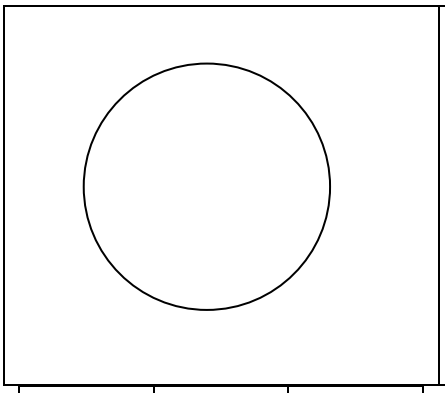

0	1	2

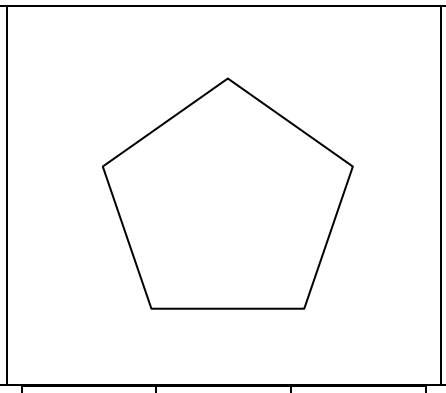

5	6	7

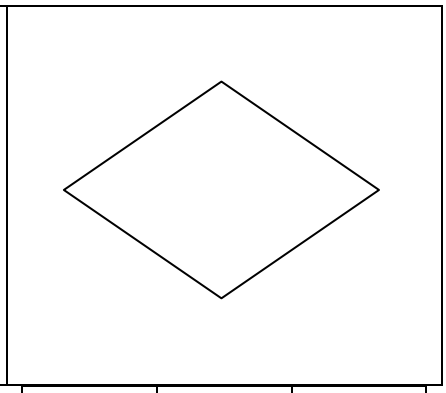

3	4	5

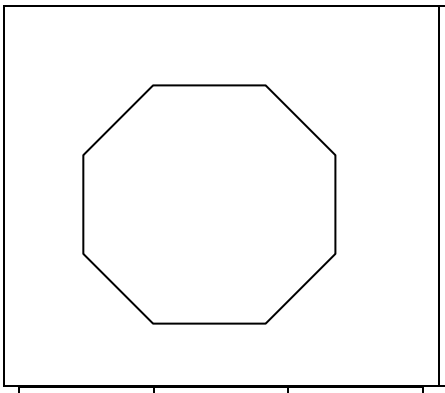

7	8	9

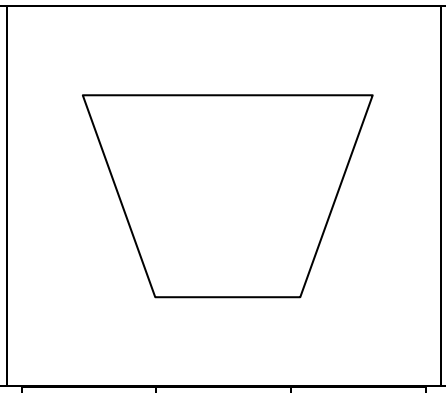

3	4	5

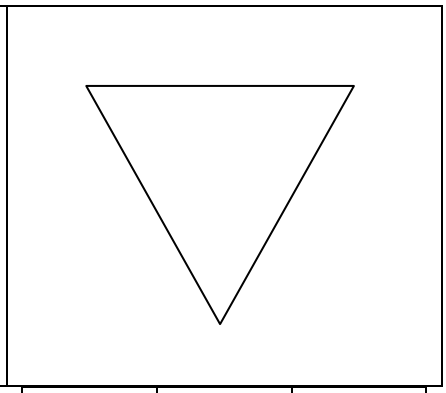

3	4	5

Hvor mange sider er der på figuren? LØSNING

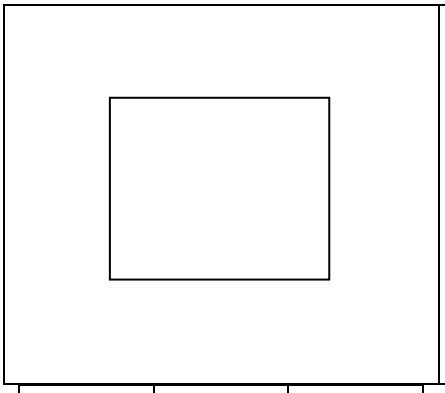

	4	

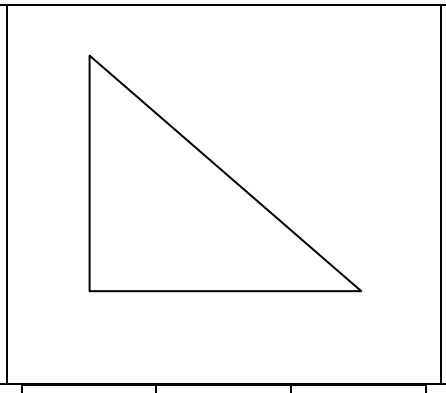

	3	

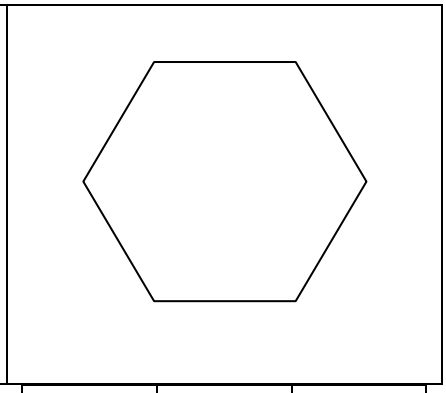

		6

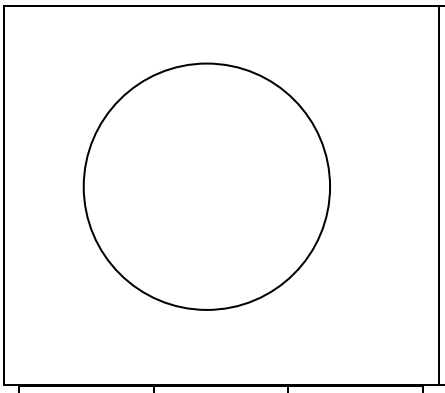

	1	

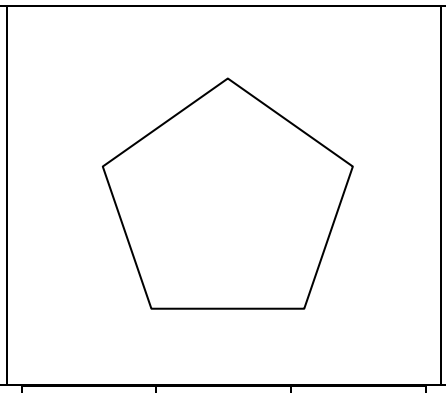

5			

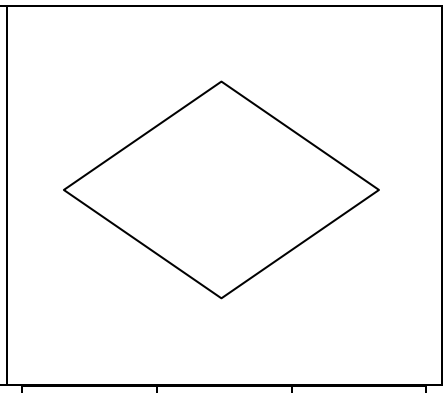

	4	

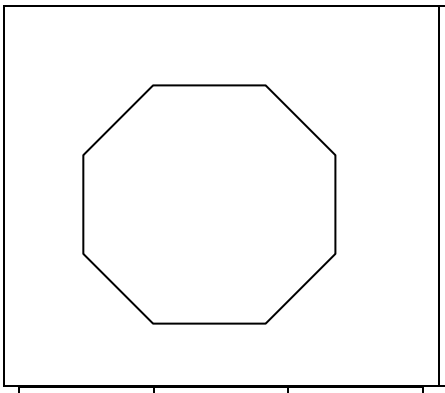

	8	

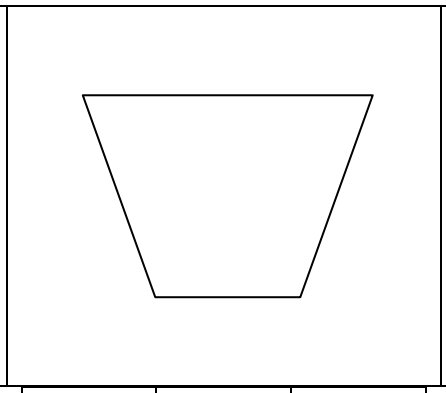

	4	

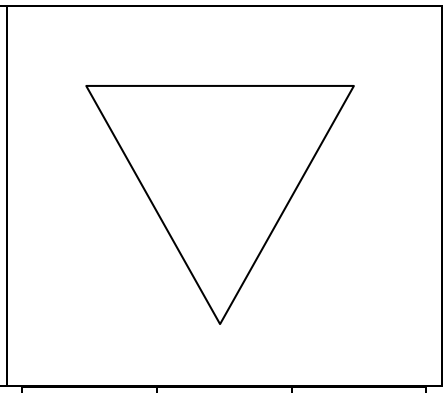

3		