Hvor mange sider er der på figuren?

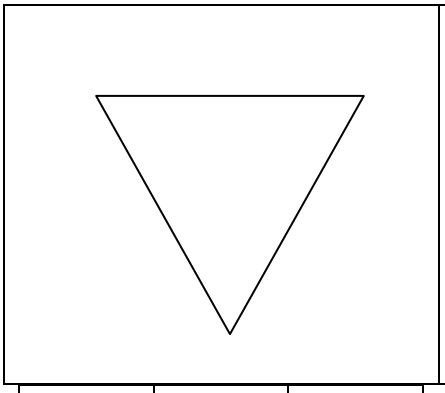

1	2	3

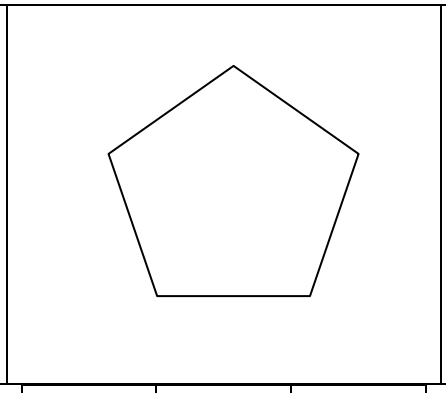

4	5	6

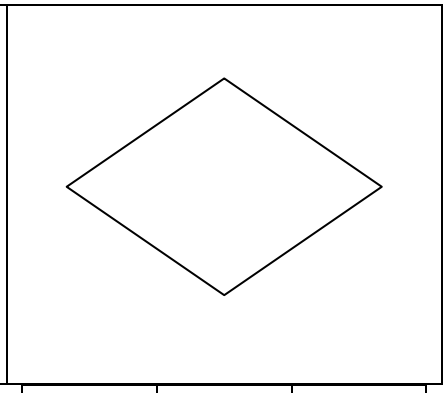

2	3	4

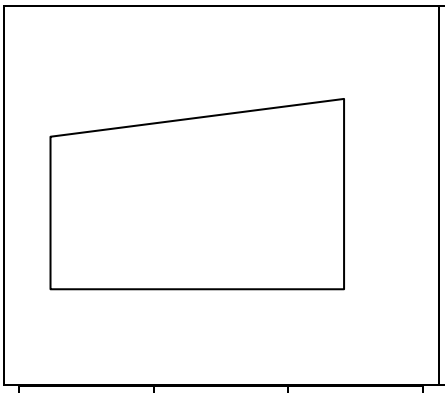

3	4	5

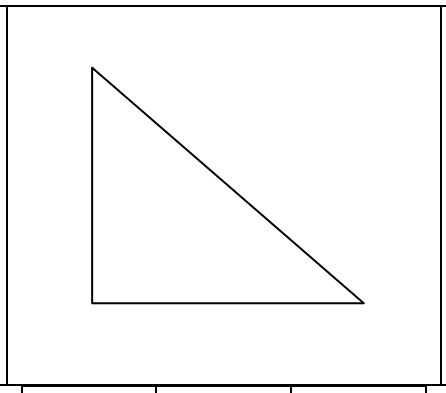

3	4	5

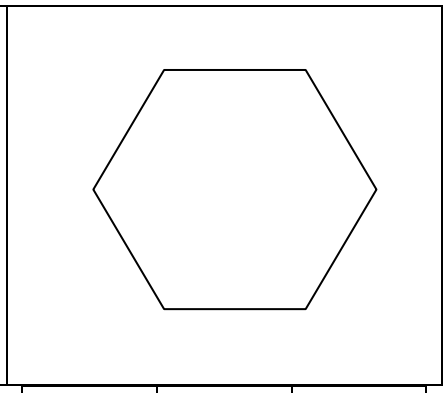

5	6	7

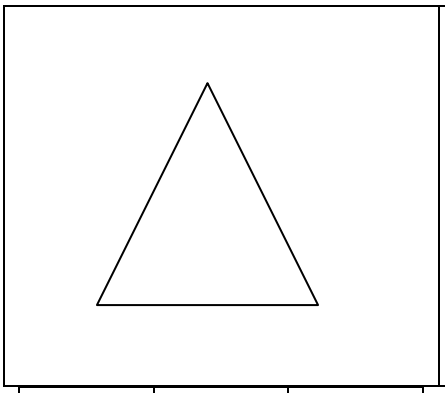

2	3	4

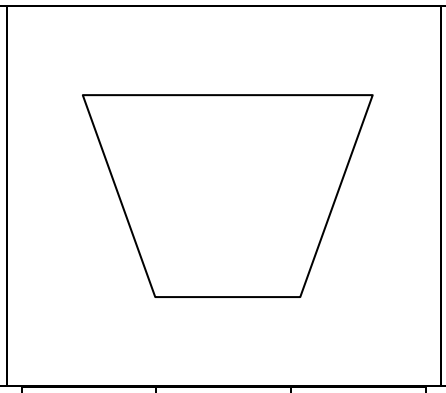

3	4	5

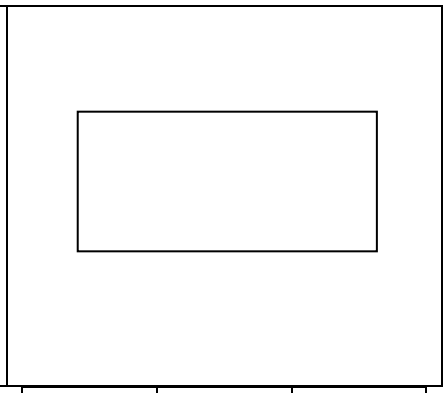

4	5	6

Hvor mange sider er der på figuren? LØSNING

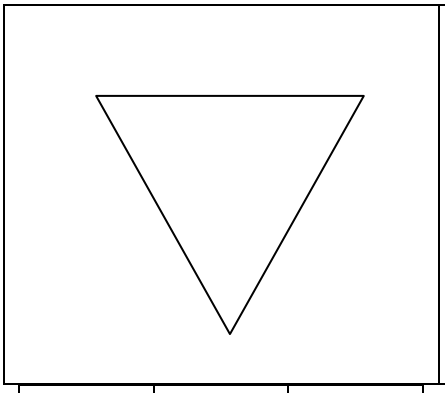

		3

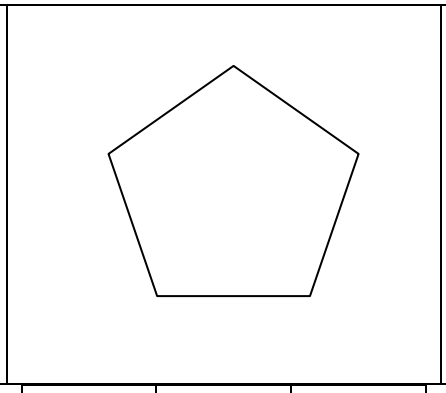

	5	

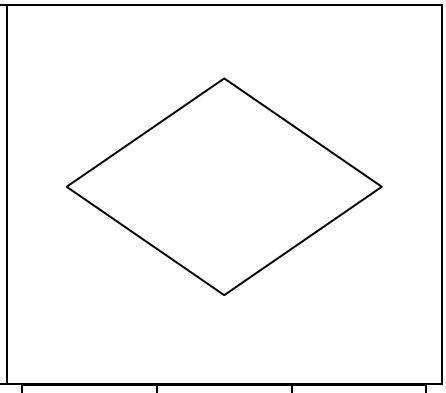

		4

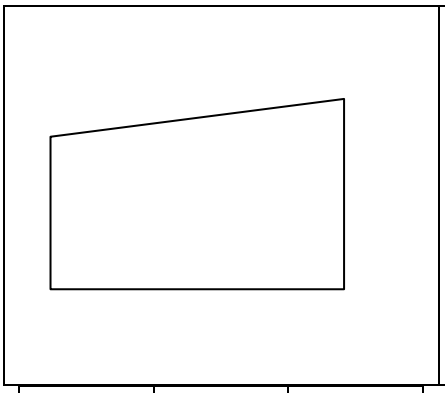

	4	

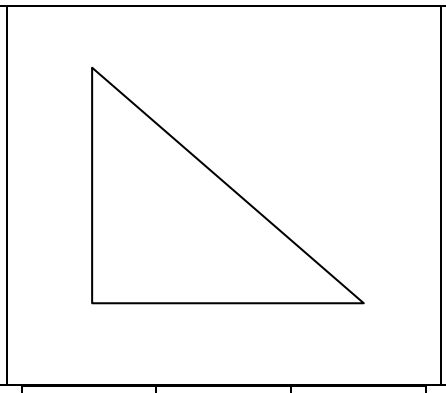

3		

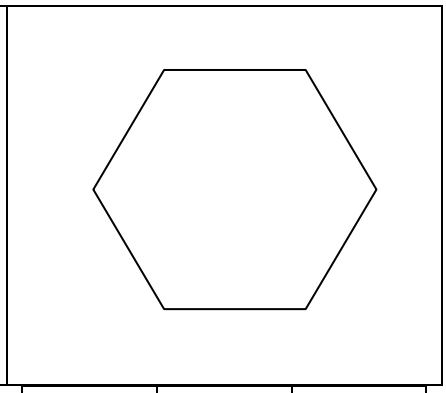

	6	

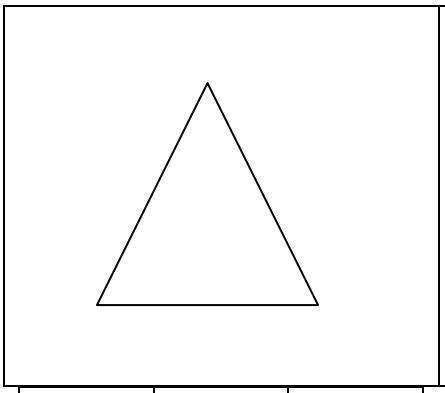

	3	

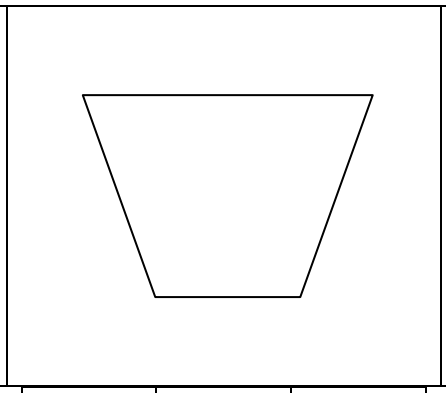

	4	

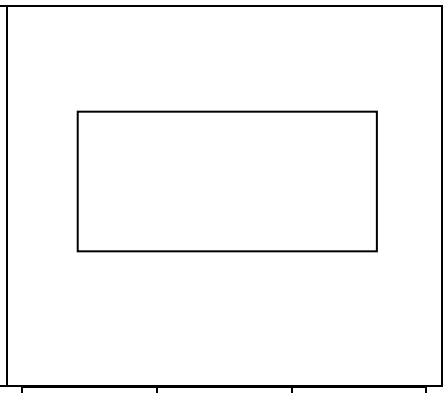

4		