Hvor mange sider er der på figuren?

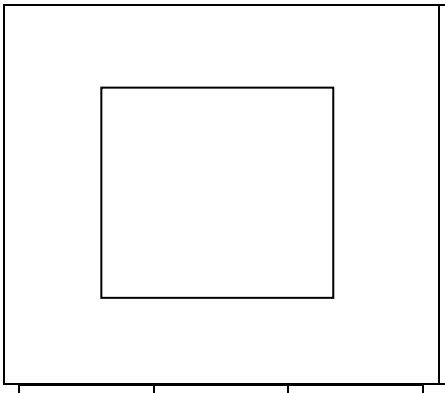

4	5	3

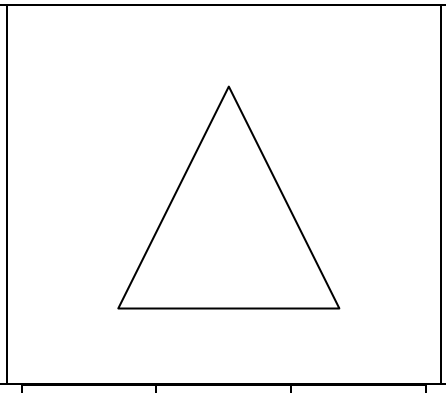

5	2	3

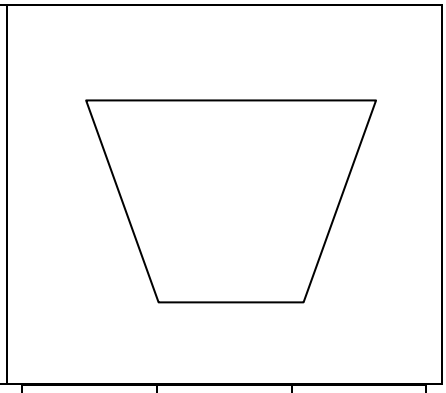

3	4	5

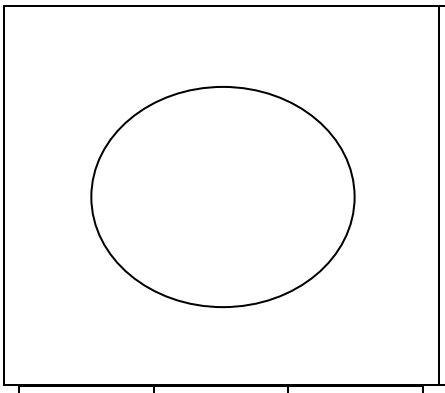

0	1	2

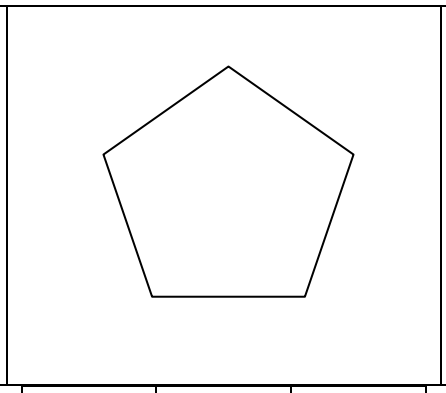

3	4	5

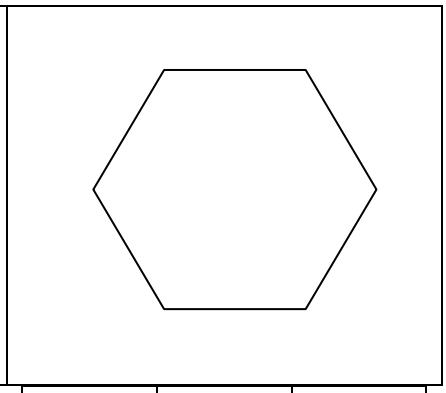

6	7	8

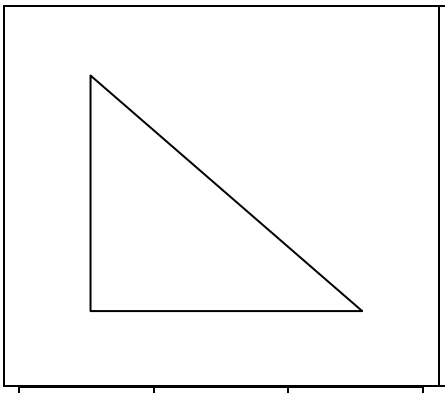

2	3	4

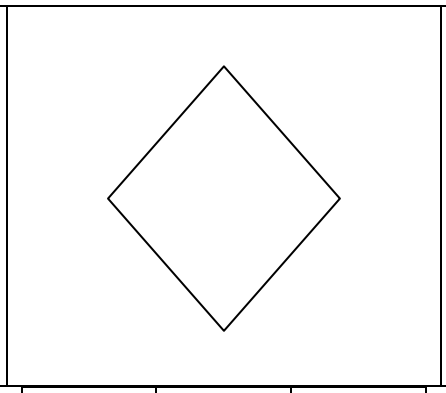

3	4	5

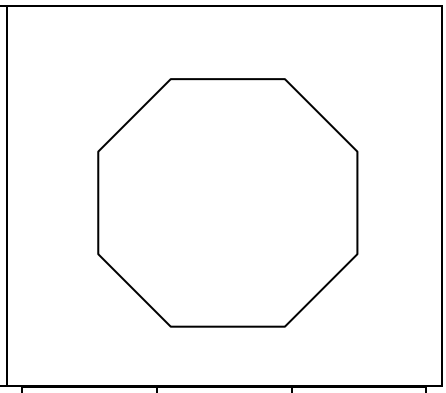

6	7	8

Hvor mange sider er der på figuren? LØSNING

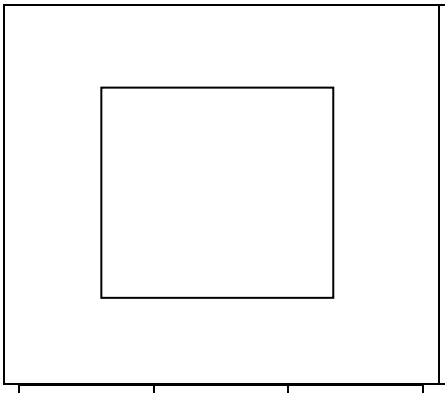

4		

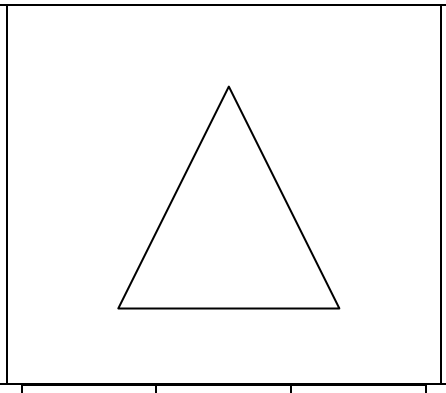

		3

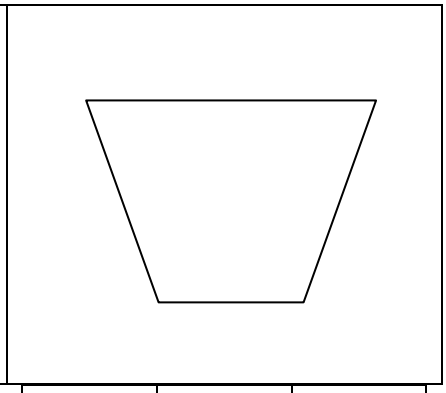

	4	

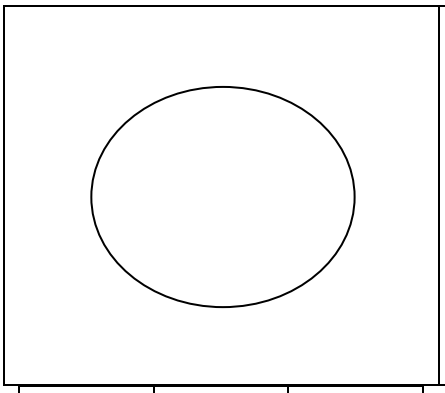

	1	

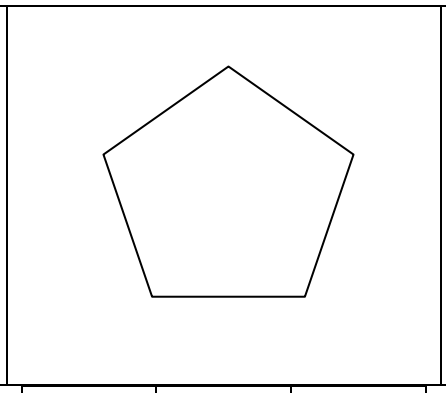

		5

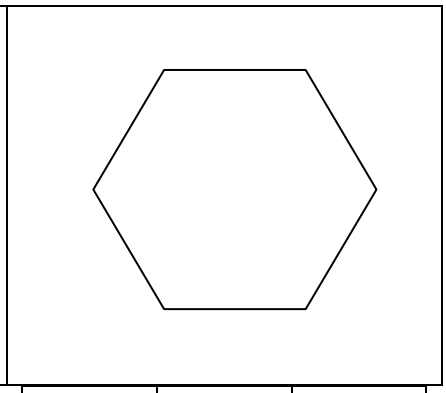

6		

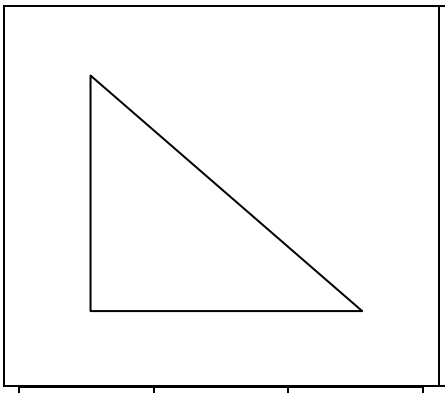

	3	

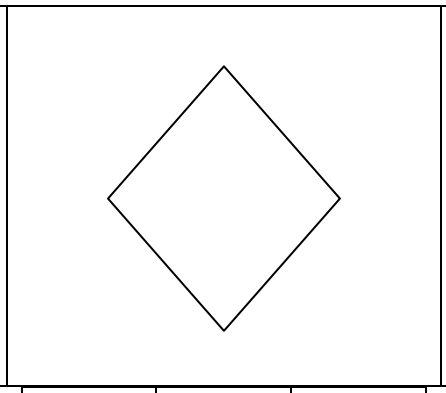

	4	

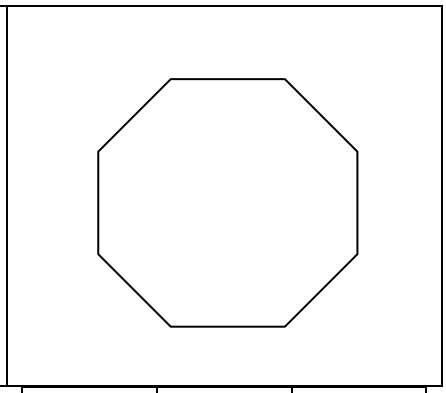

		8

Hvor mange sider er der på figuren?

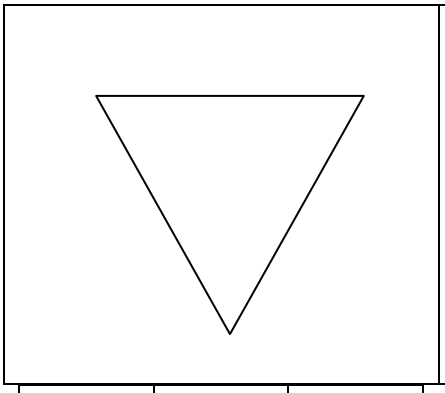

1	2	3

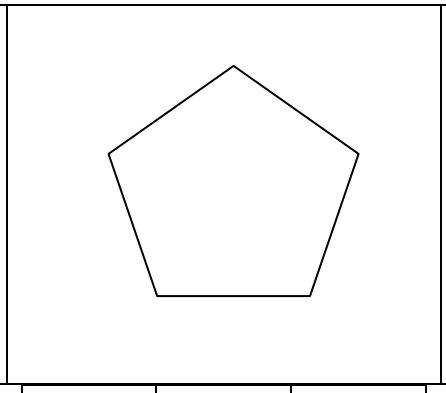

4	5	6

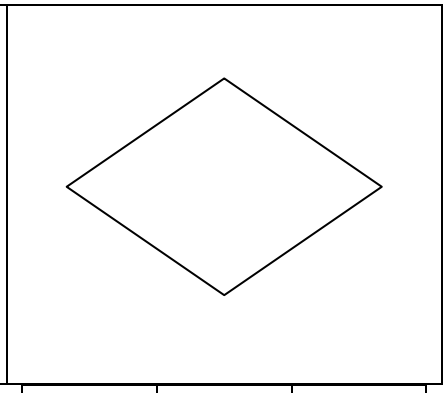

2	3	4

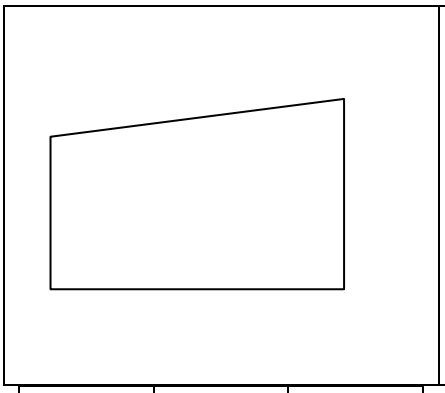

3	4	5

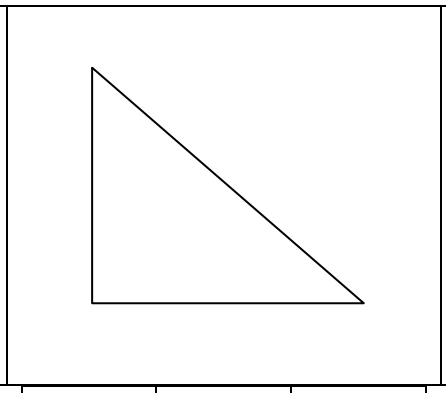

3	4	5

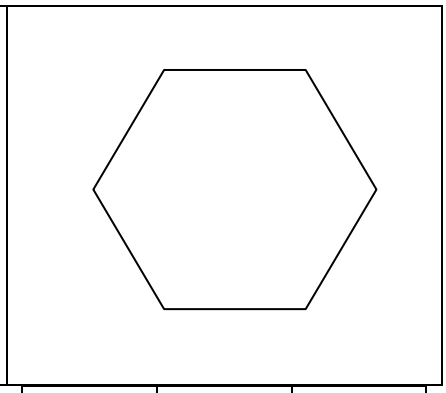

5	6	7

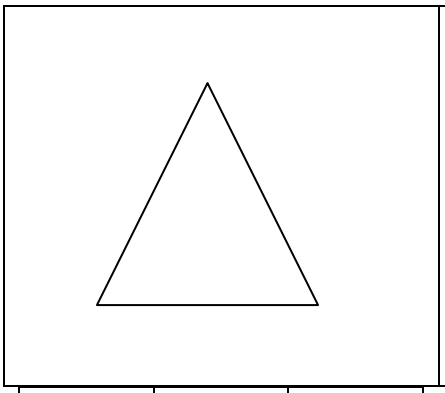

2	3	4

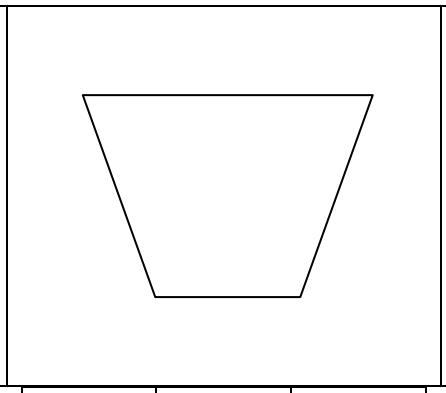

3	4	5

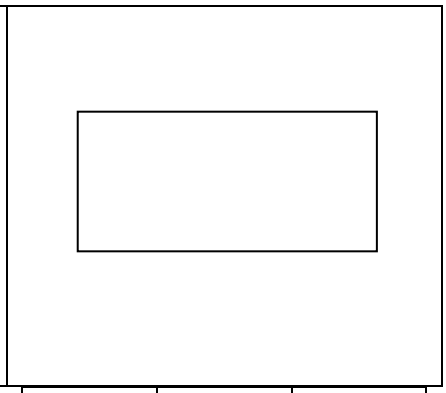

4	5	6

Hvor mange sider er der på figuren? LØSNING

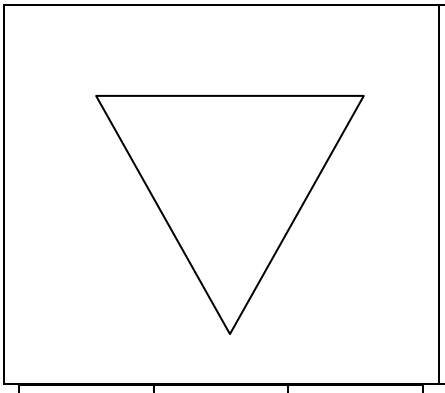

		3

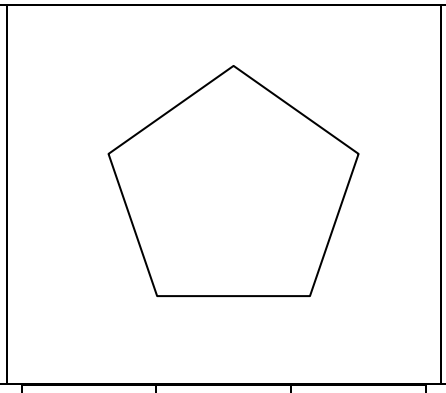

	5	

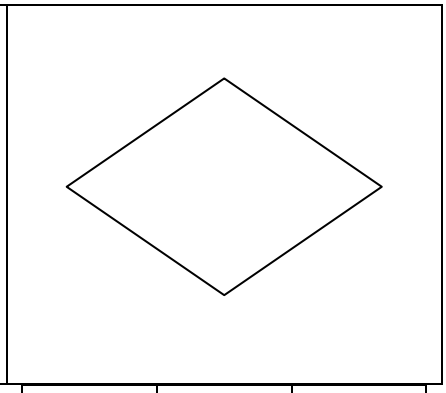

		4

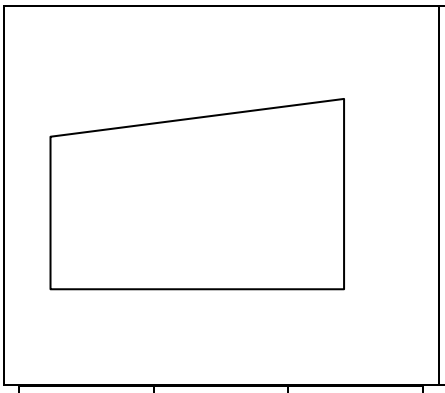

	4	

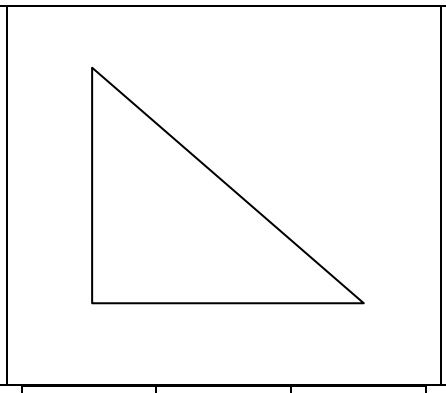

3		

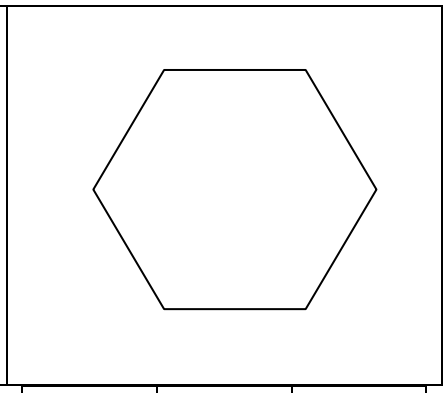

	6	

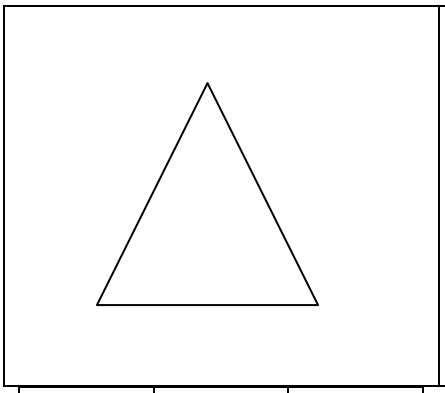

	3	

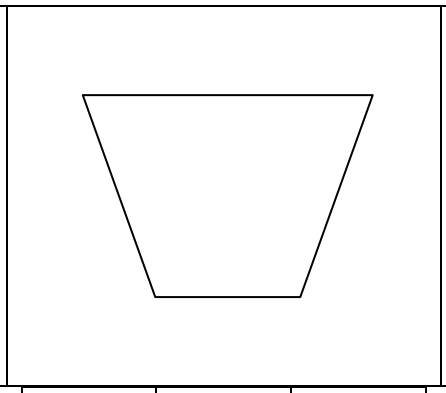

	4	

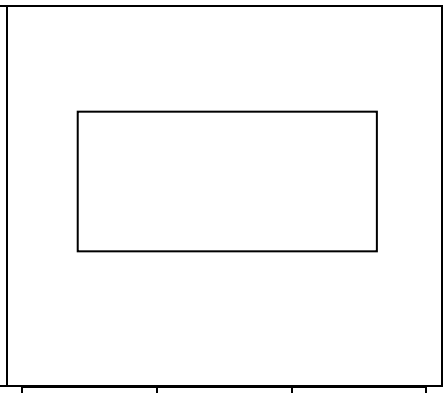

4		

Hvor mange sider er der på figuren?

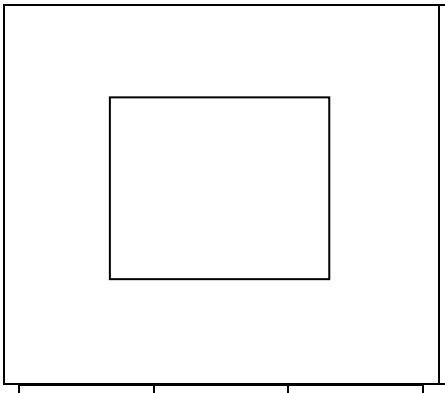

3	4	5

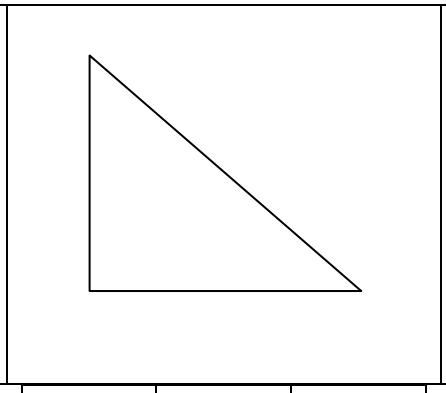

4	3	6

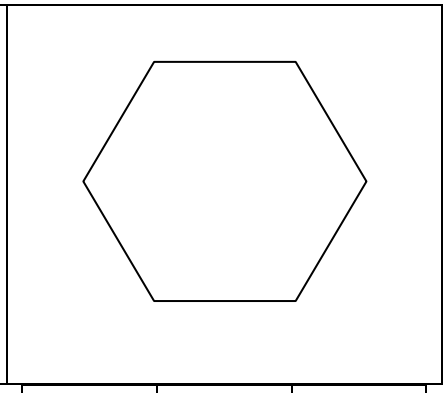

4	5	6

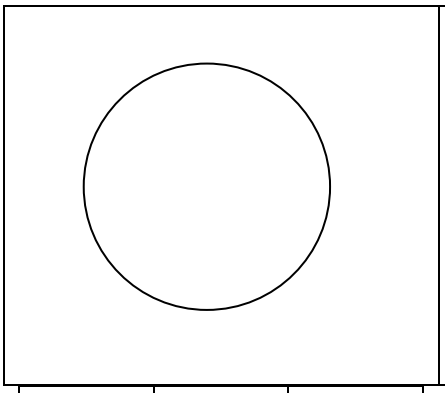

0	1	2

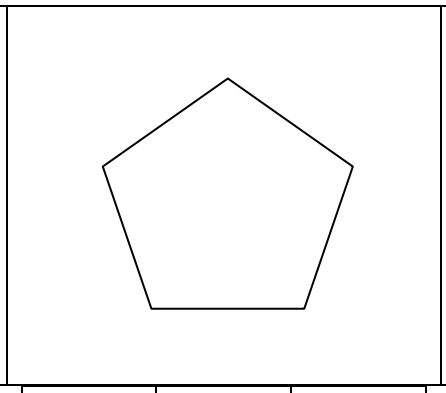

5	6	7

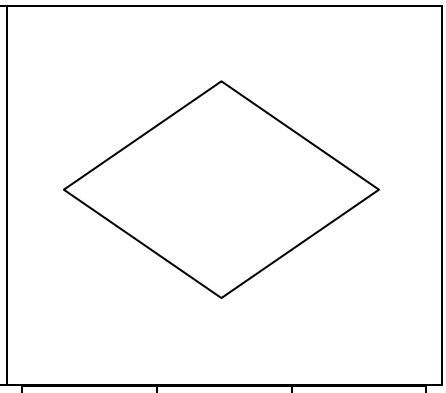

3	4	5

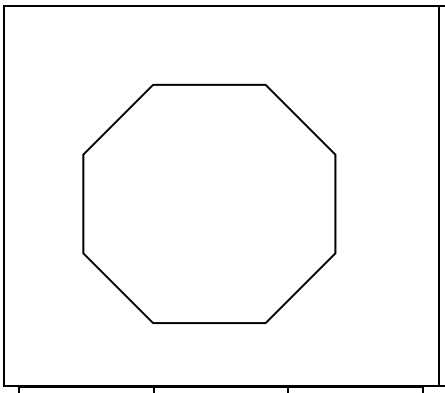

7	8	9

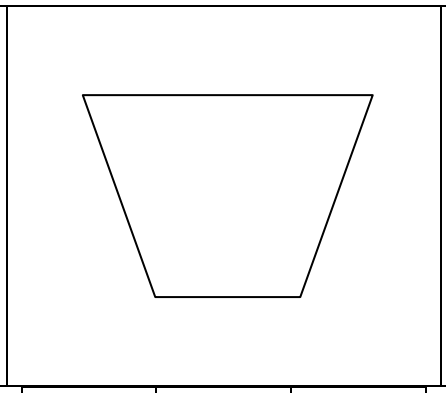

3	4	5

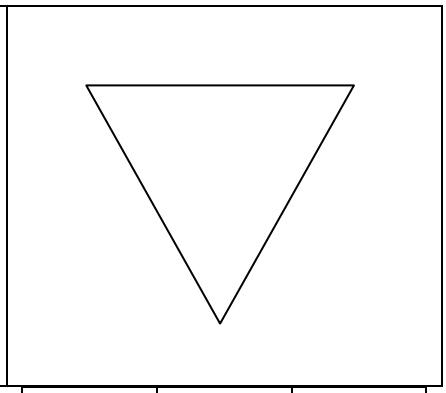

3	4	5

Hvor mange sider er der på figuren? LØSNING

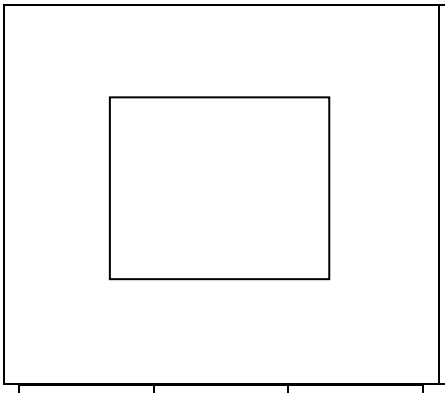

	4	

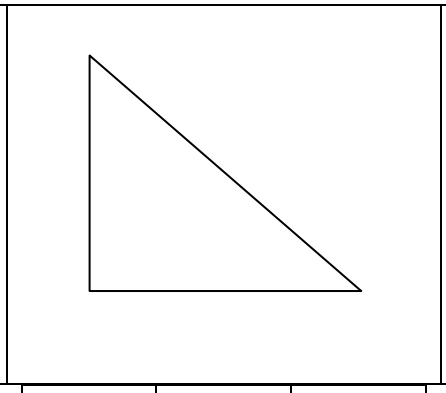

	3	

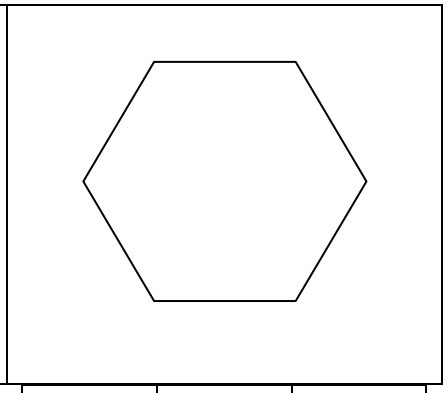

		6

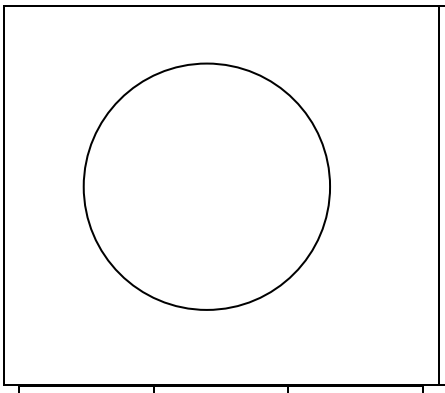

	1	

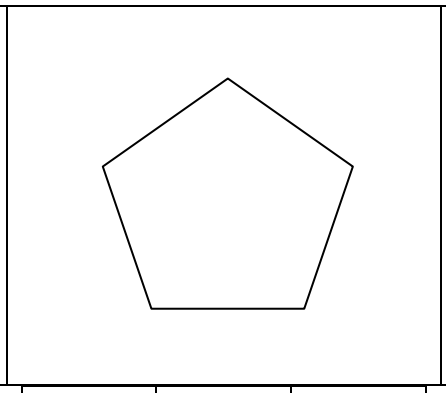

5			

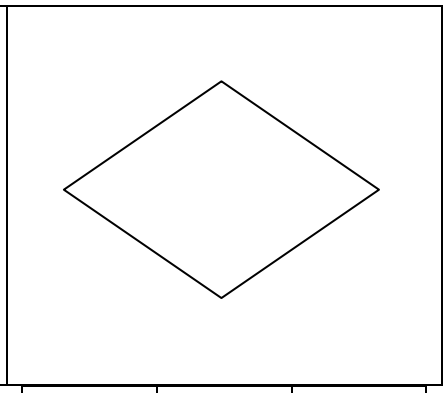

	4	

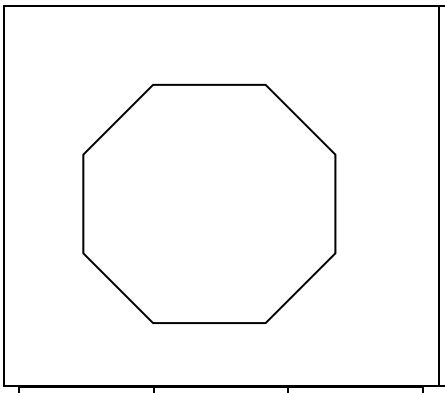

	8	

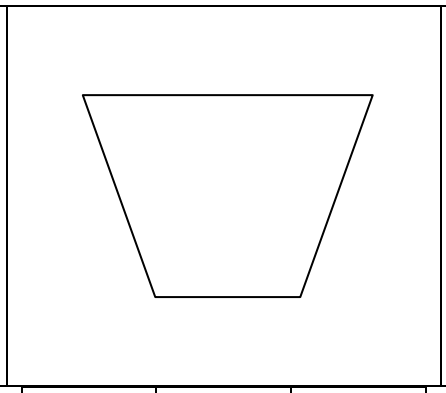

	4	

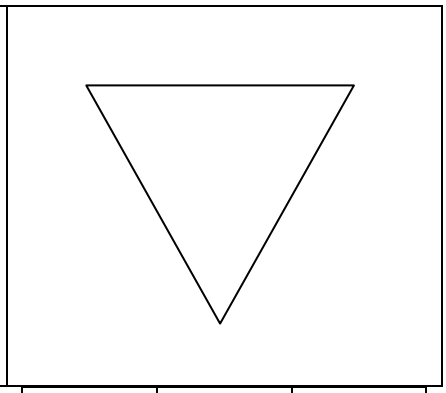

3		

Hvor mange sider er der på figuren?

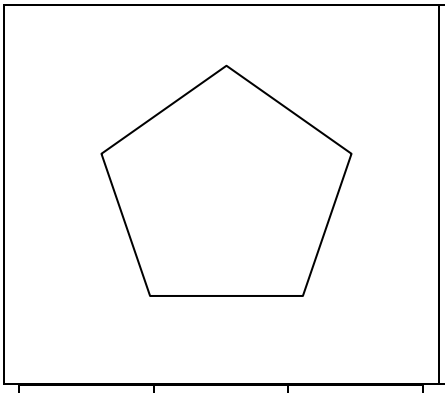

4	5	6

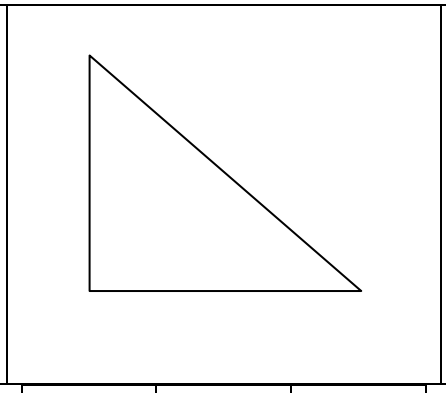

2	3	4

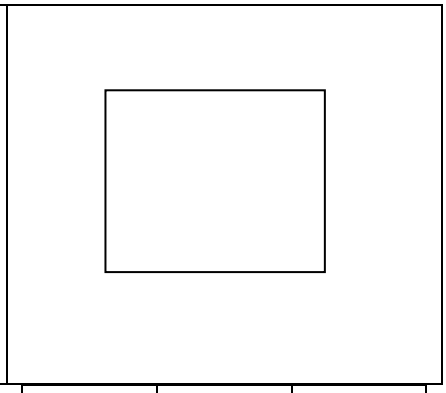

2	3	4

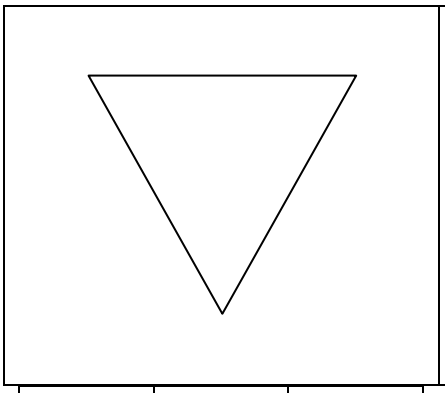

2	3	4

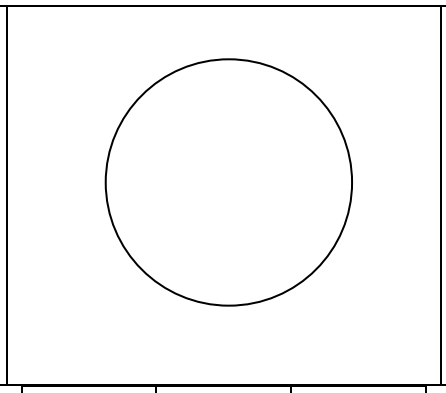

0	1	2

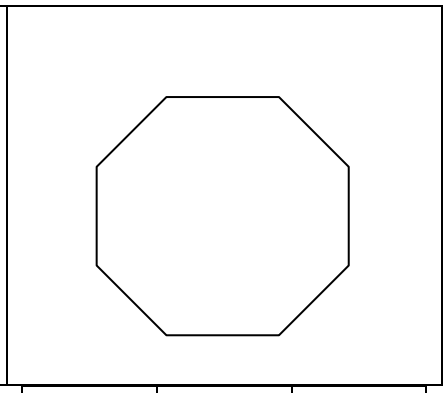

7	8	9

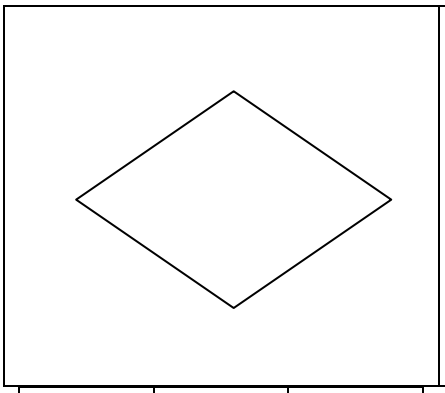

3	4	5

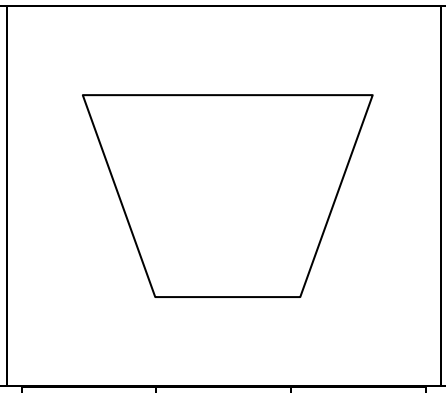

3	4	5

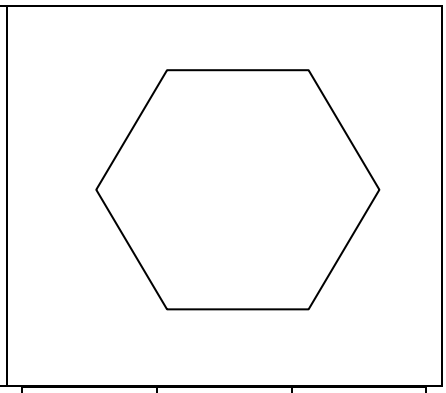

6	7	8

Hvor mange sider er der på figuren? LØSNING

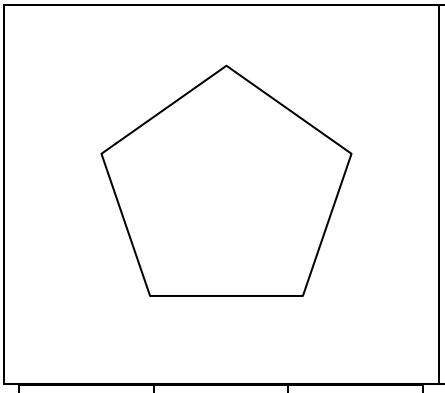

	5	

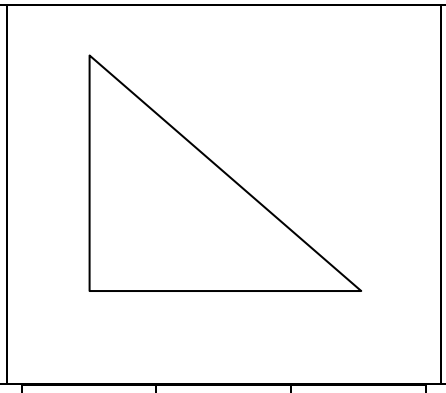

	3	

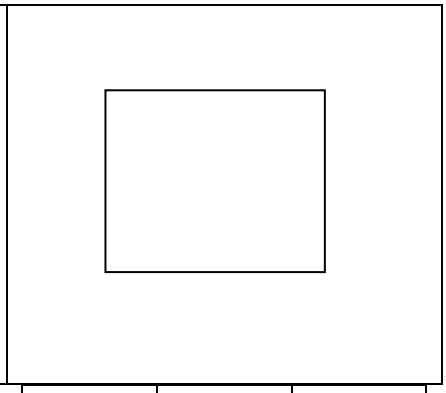

		4

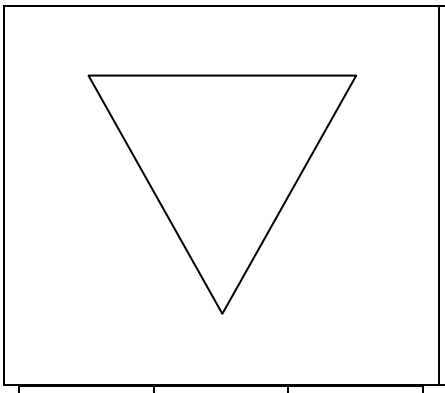

	3	

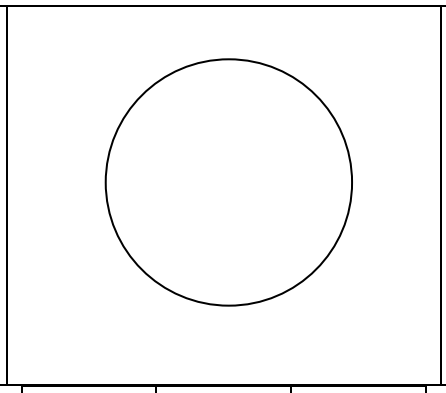

1		

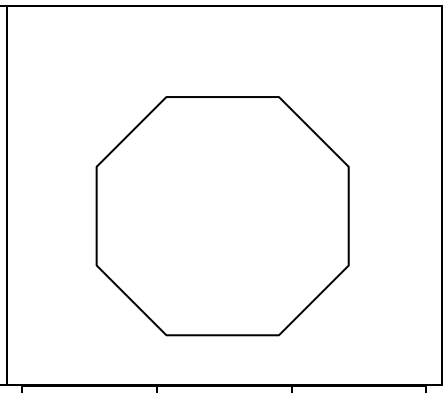

	8	

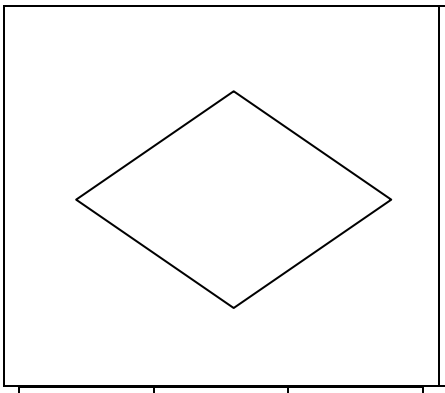

	4	

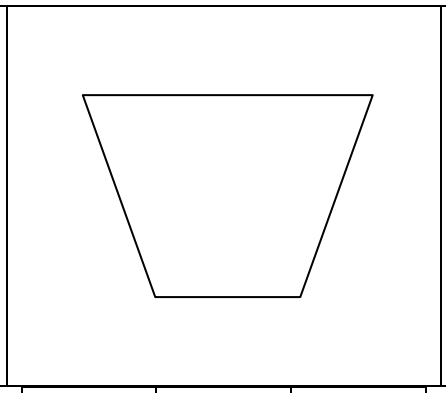

	4	

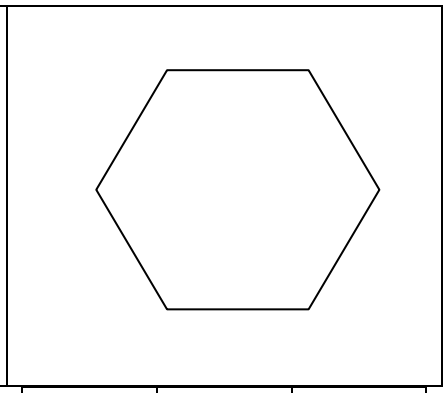

6		