Kan du tælle hvor mange af hver figur?

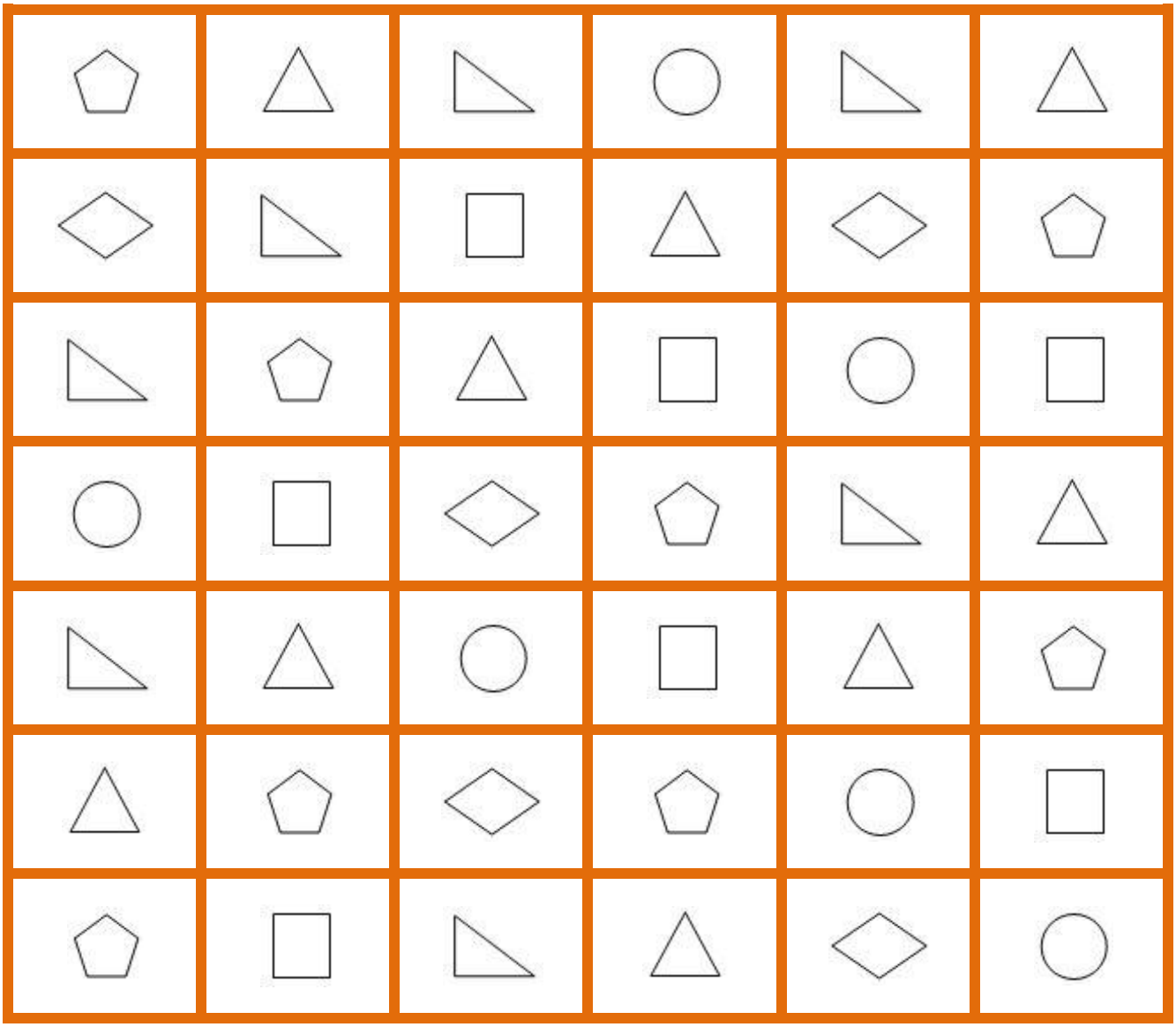

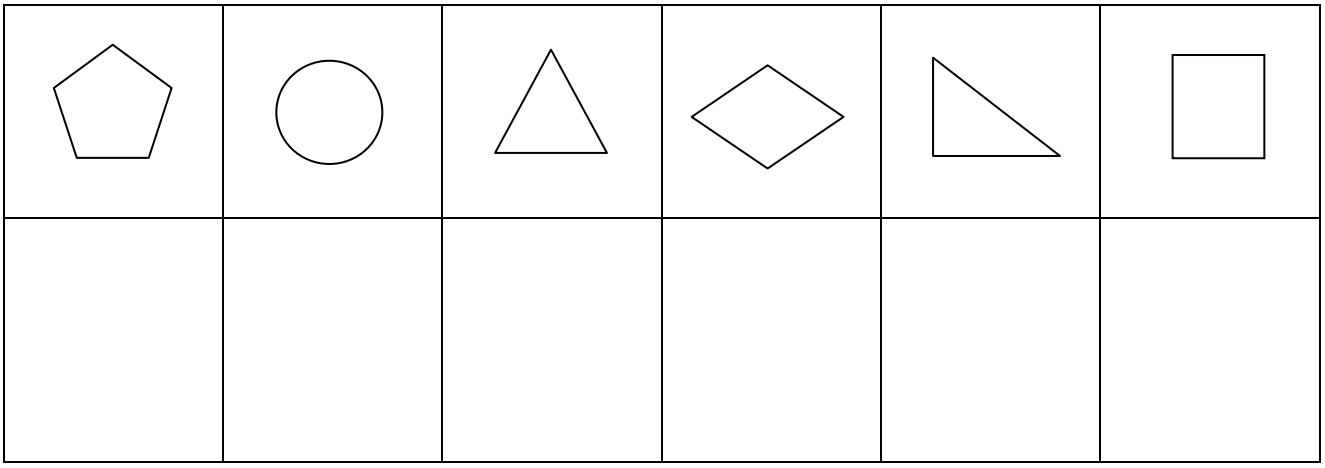

Kan du tælle hvor mange af hver figur? LØSNING

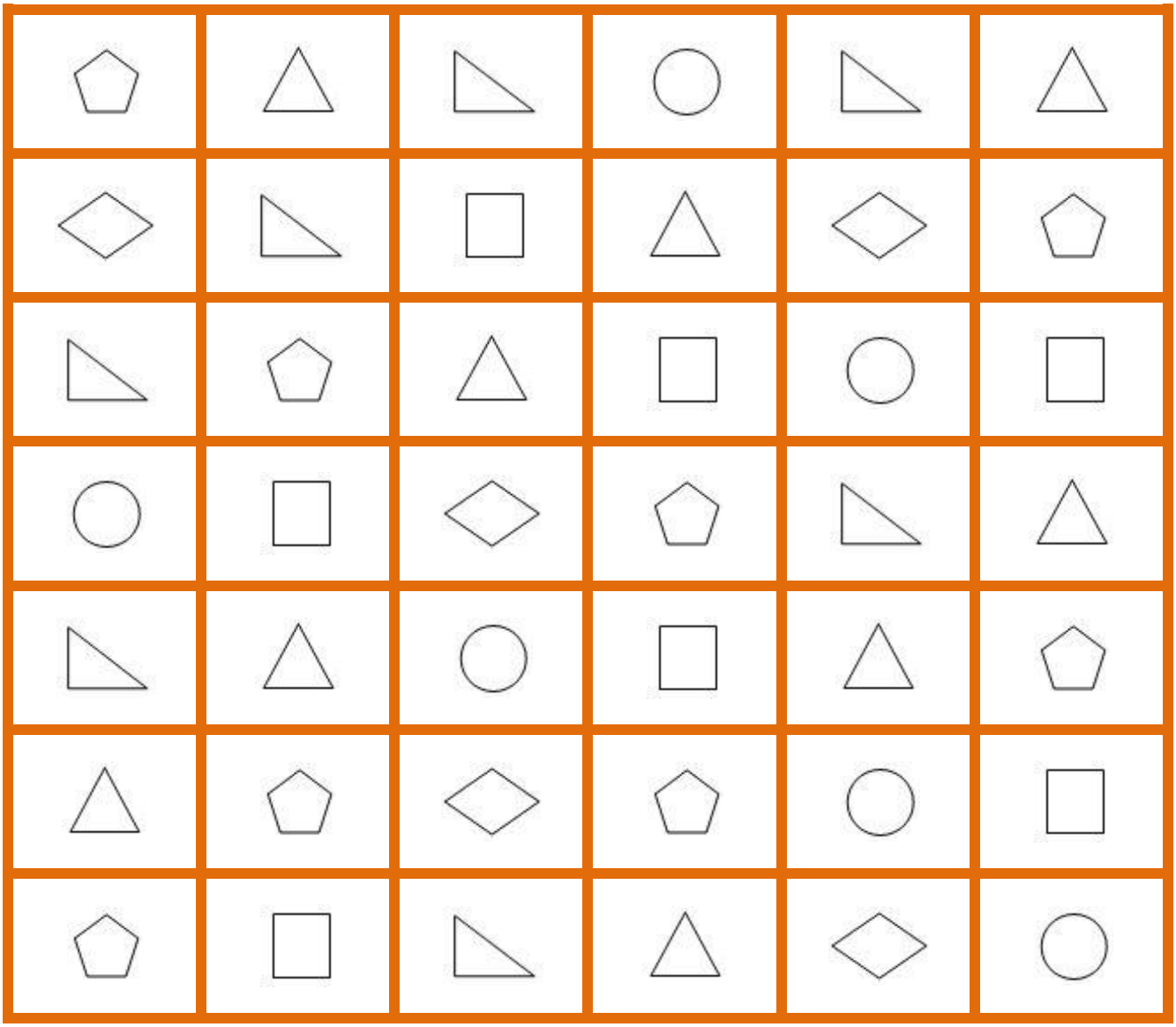

8	6	9	5	7	7

Kan du tælle hvor mange af hver figur?

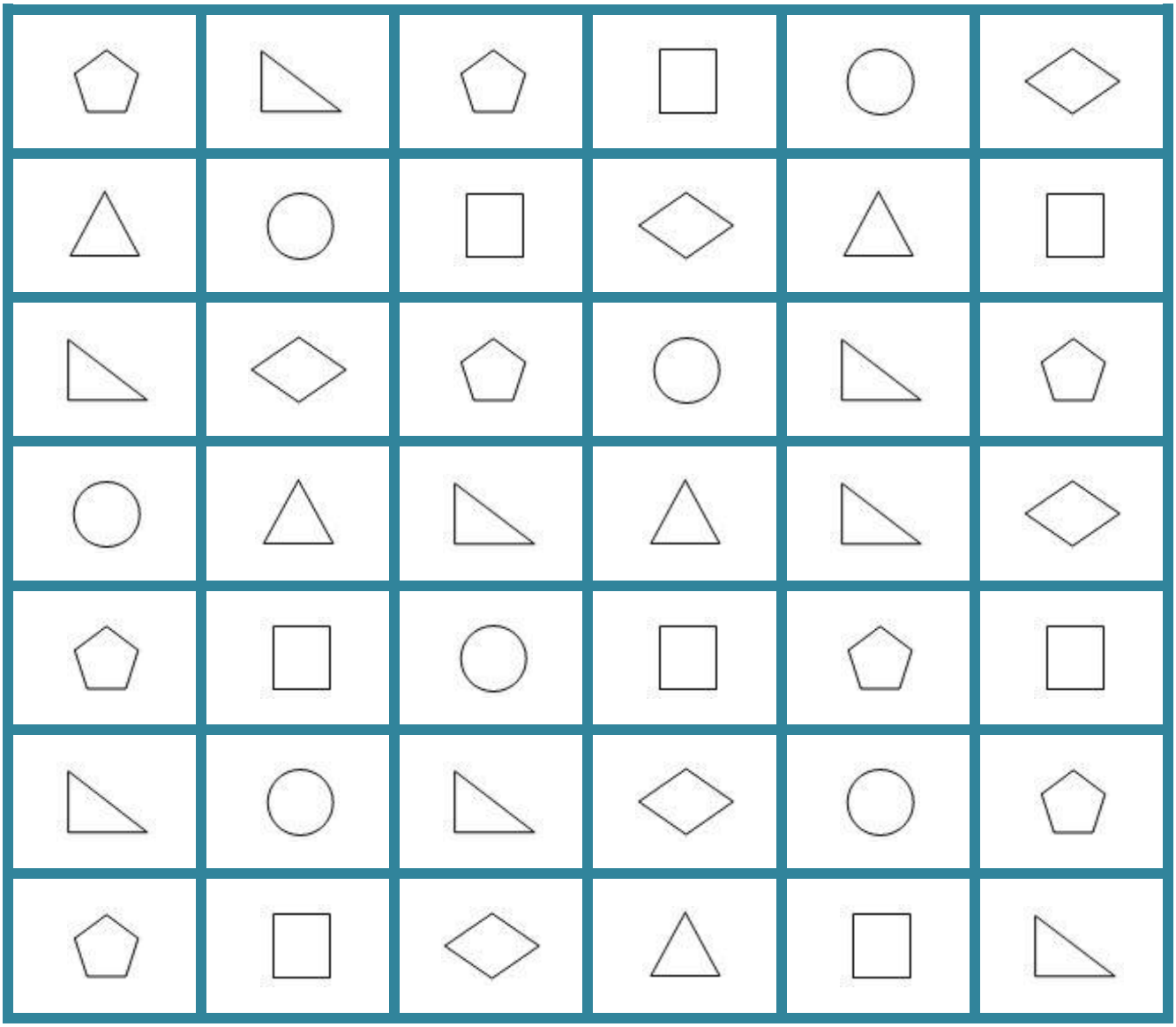

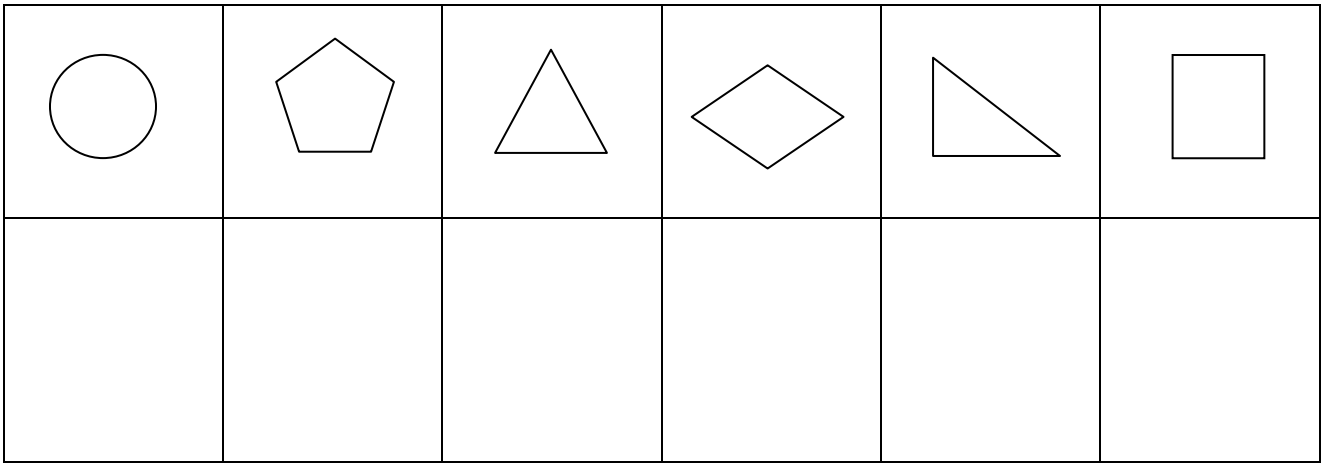

Kan du tælle hvor mange af hver figur? LØSNING

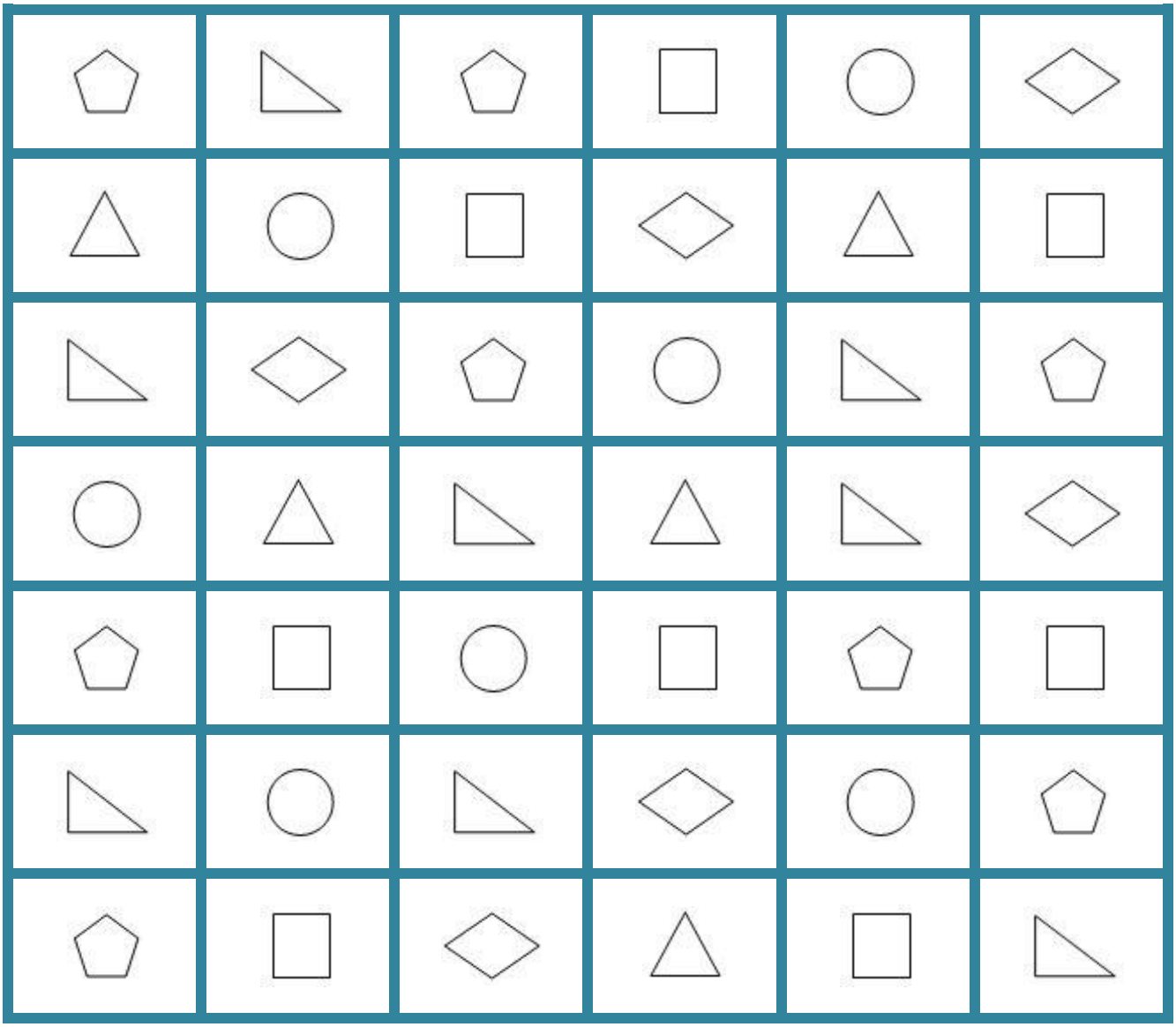

7	8	5	6	8	8

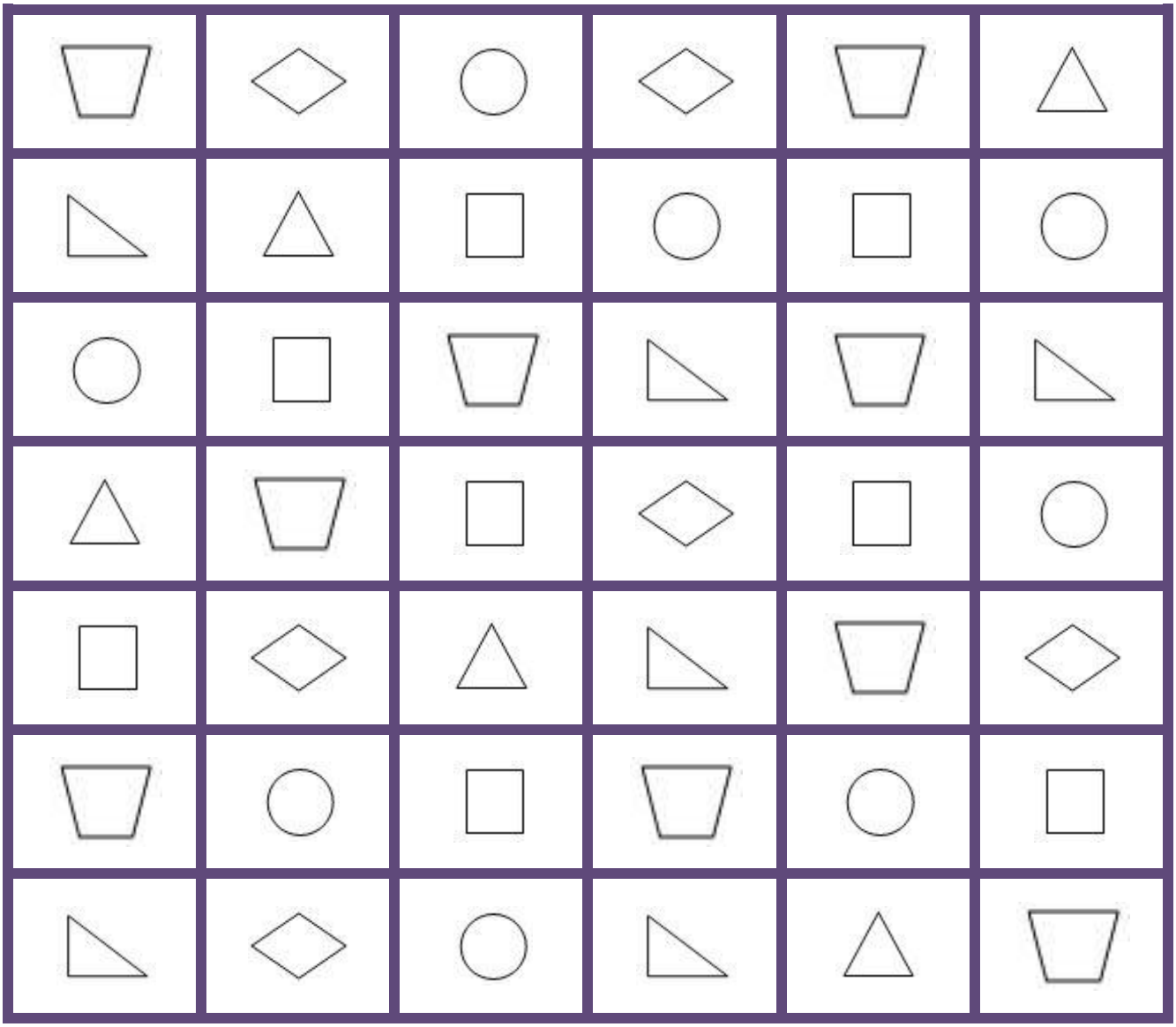

Kan du tælle hvor mange af hver figur?

Kan du tælle hvor mange af hver figur? LØSNING

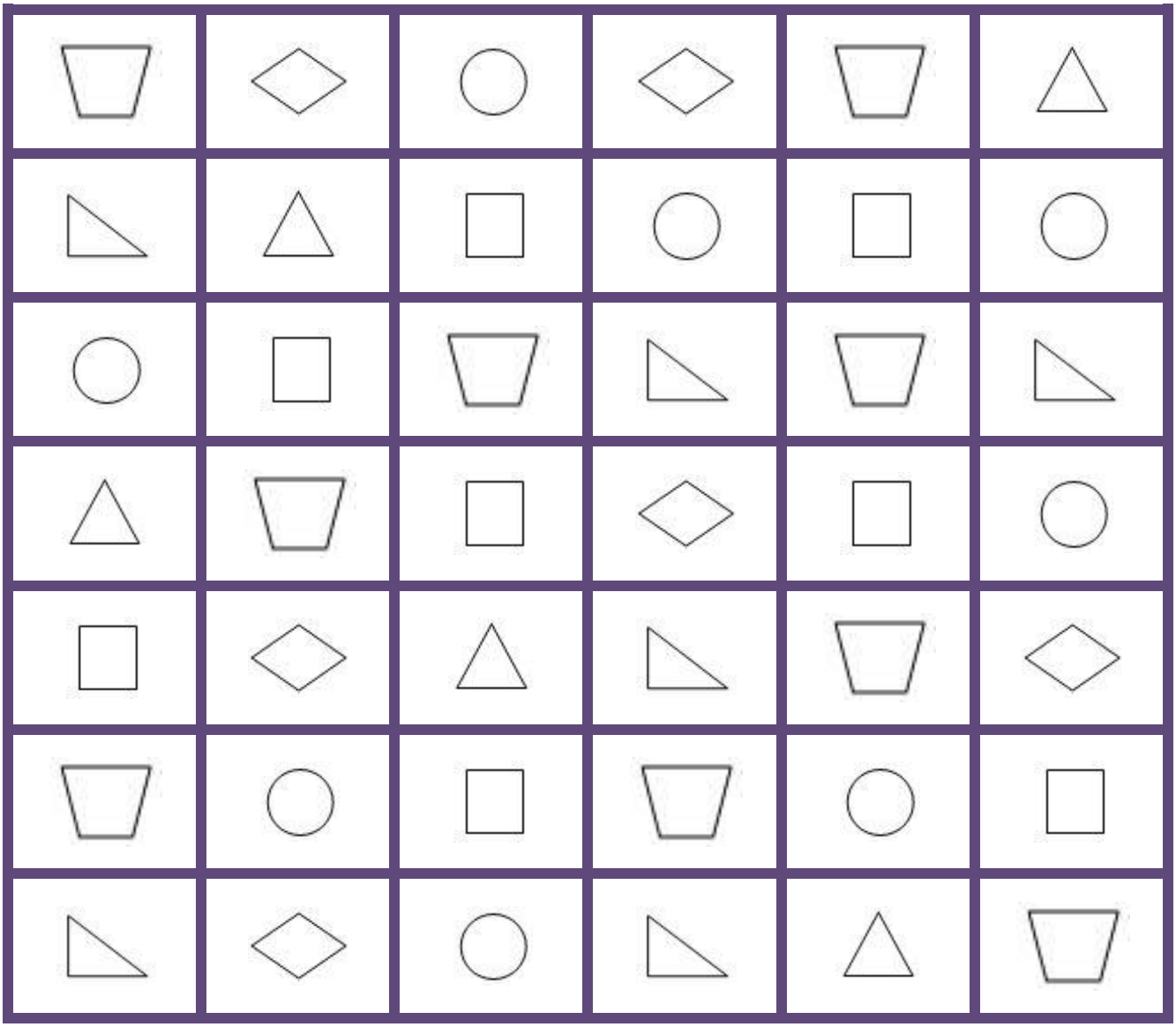

9	8	5	6	6	8

Kan du tælle hvor mange af hver figur?

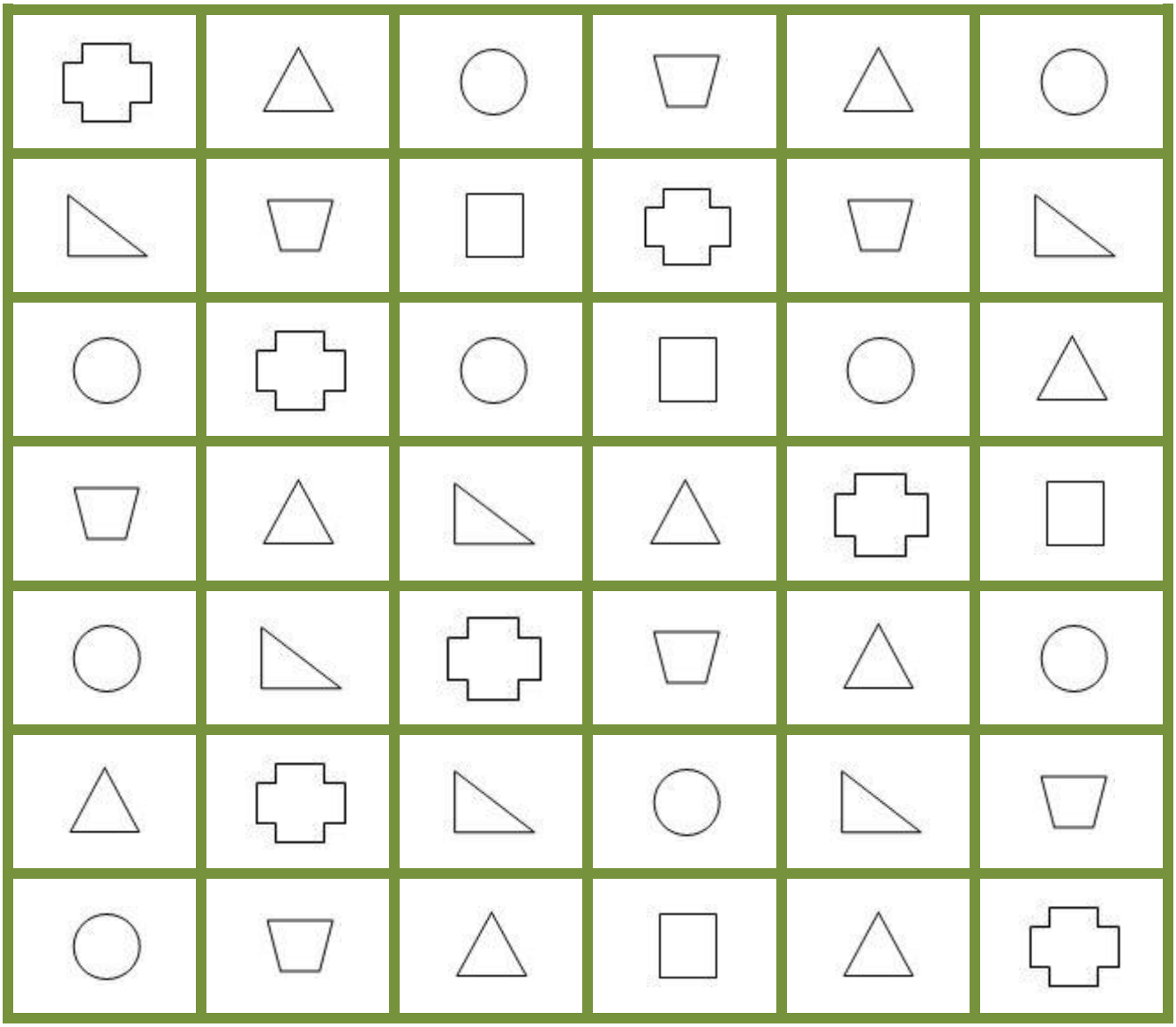

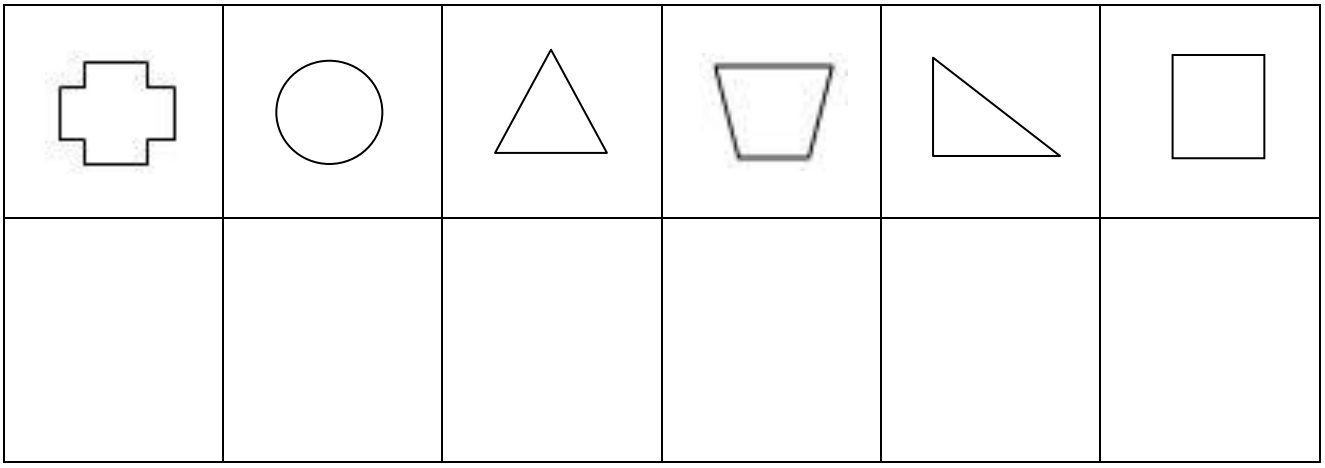

Kan du tælle hvor mange af hver figur? LØSNING

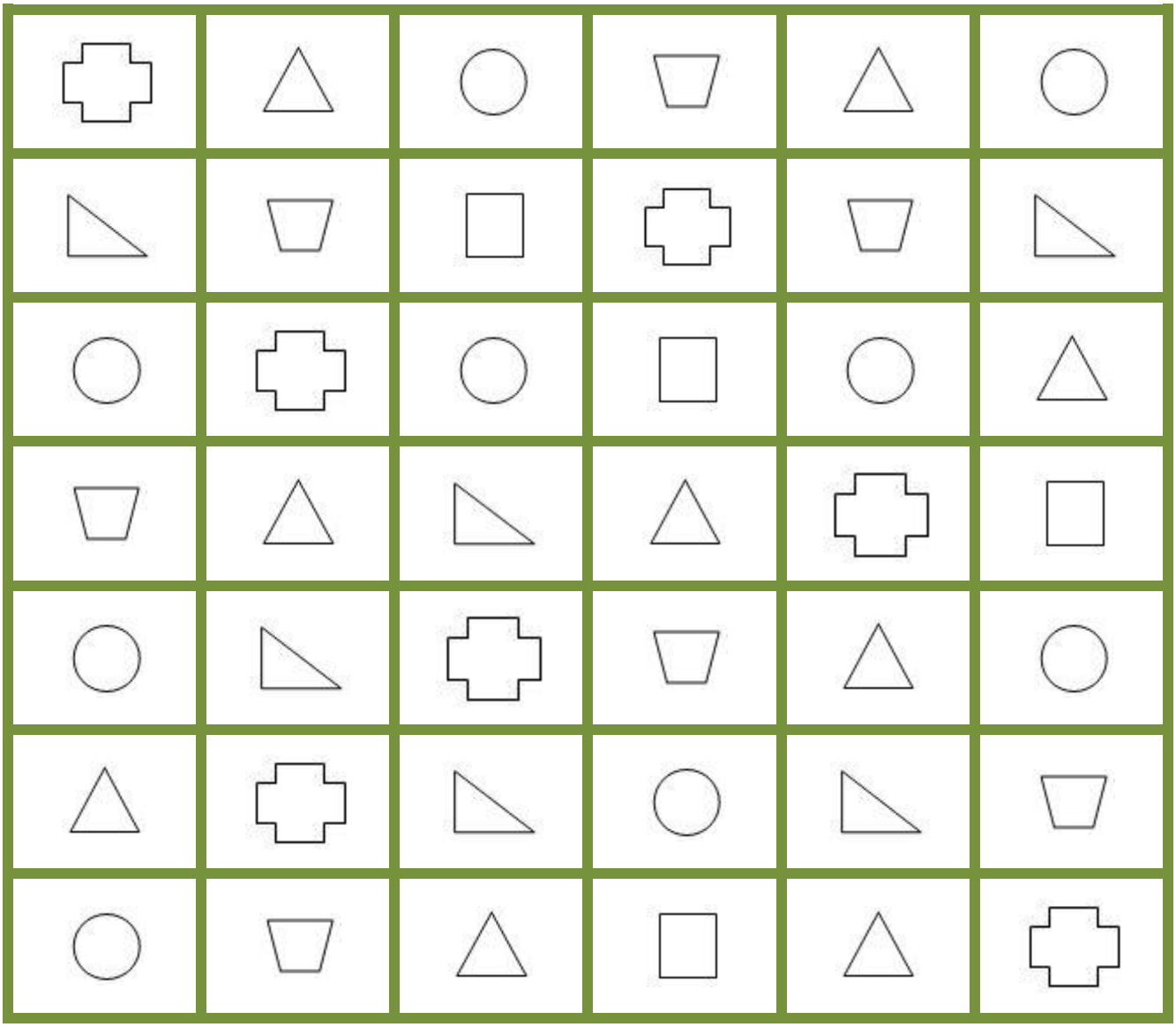

7	9	9	7	6	4

Kan du tælle hvor mange af hver figur?

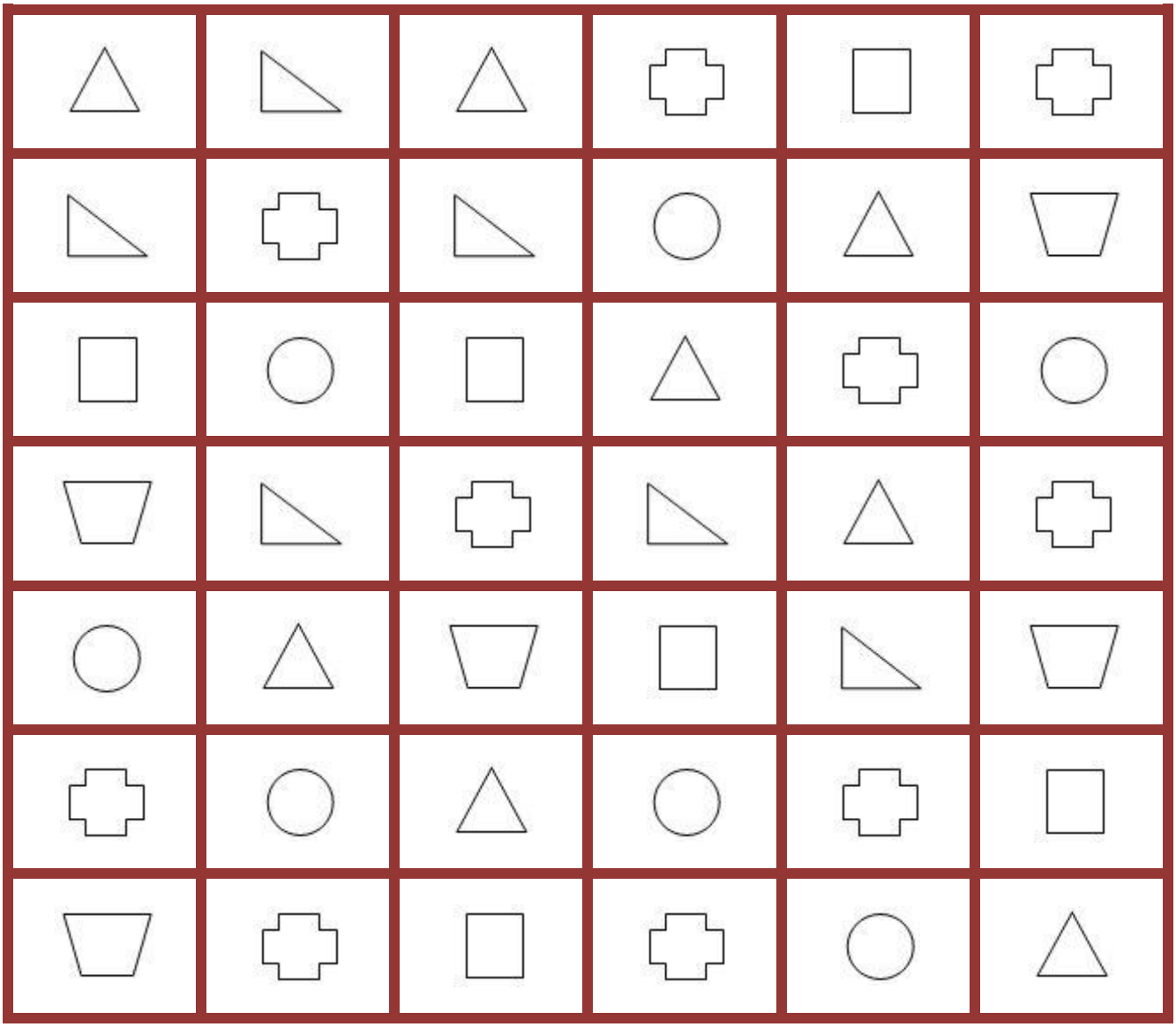

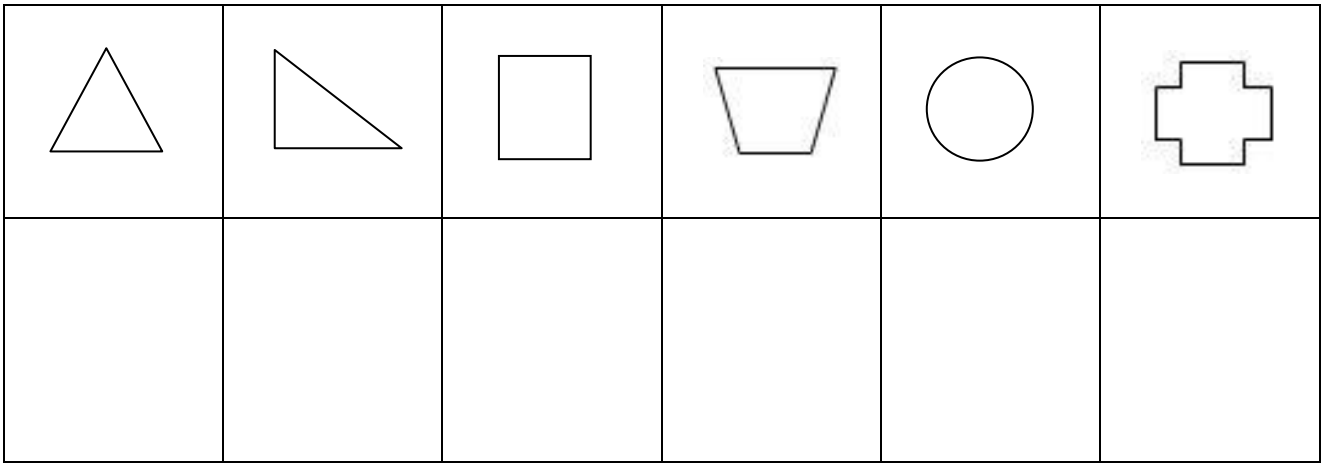

Kan du tælle hvor mange af hver figur? LØSNING

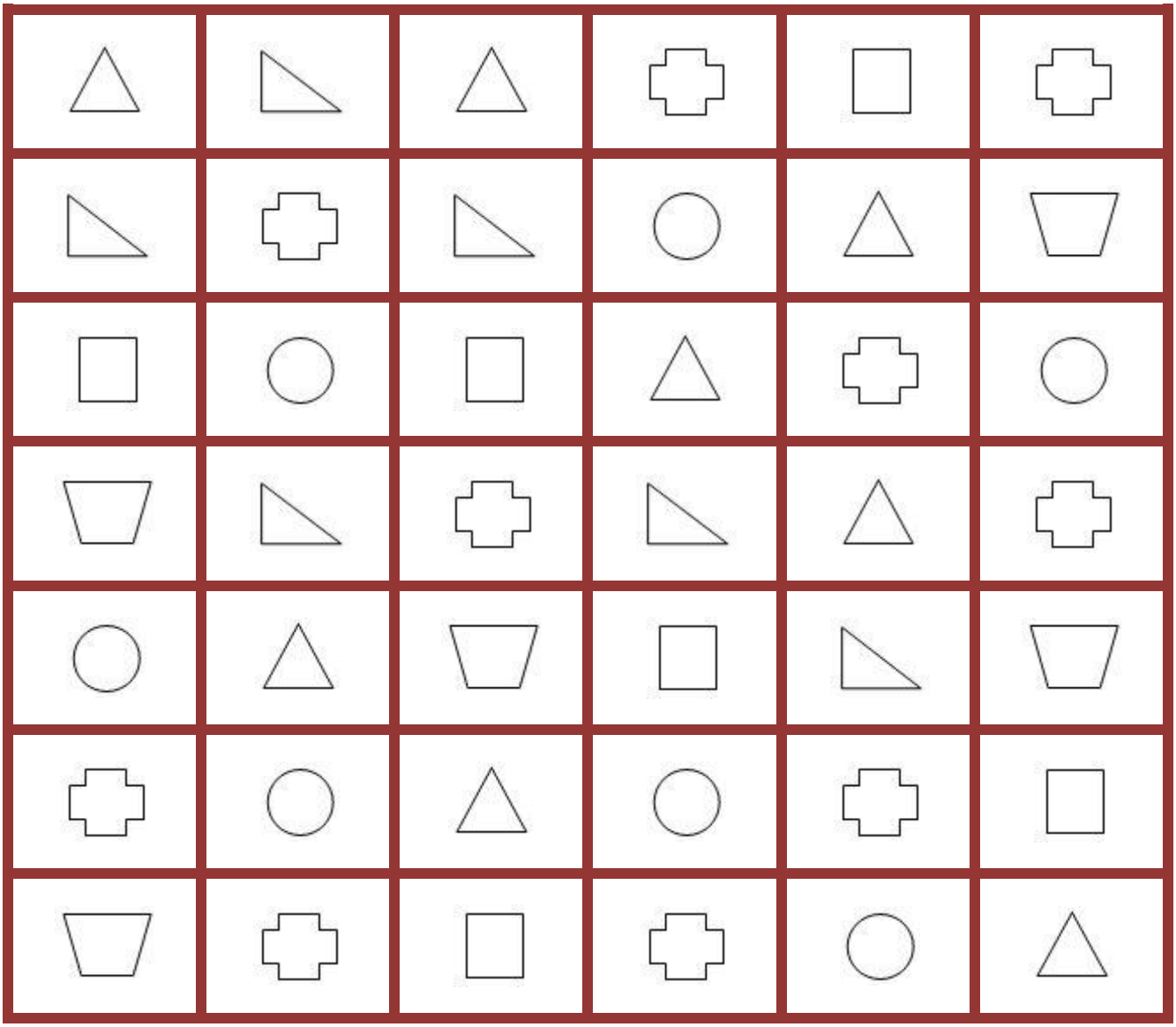

8	6	6	5	7	10

Kan du tælle hvor mange af hver figur?

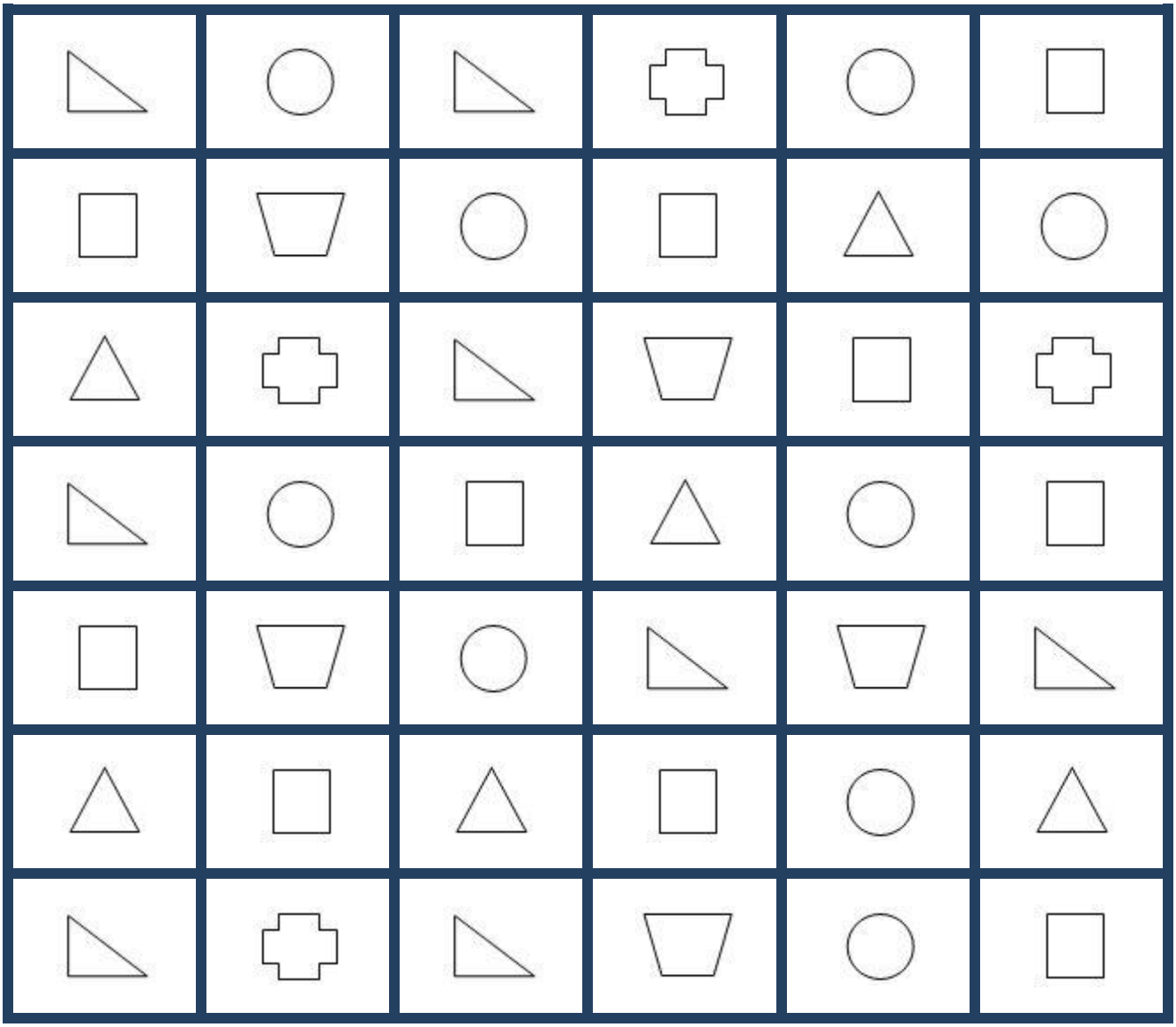

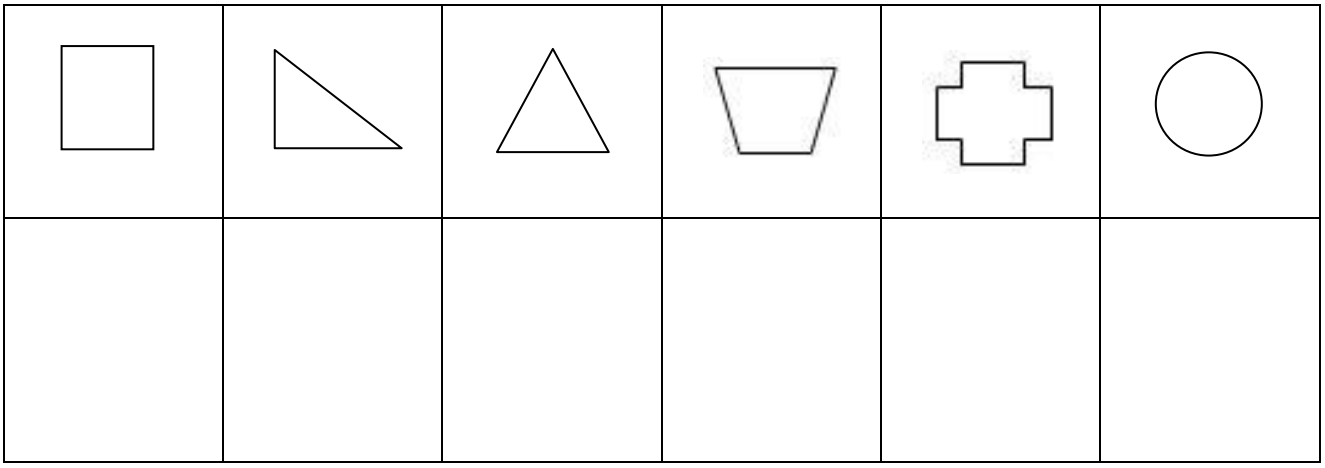

Kan du tælle hvor mange af hver figur? LØSNING

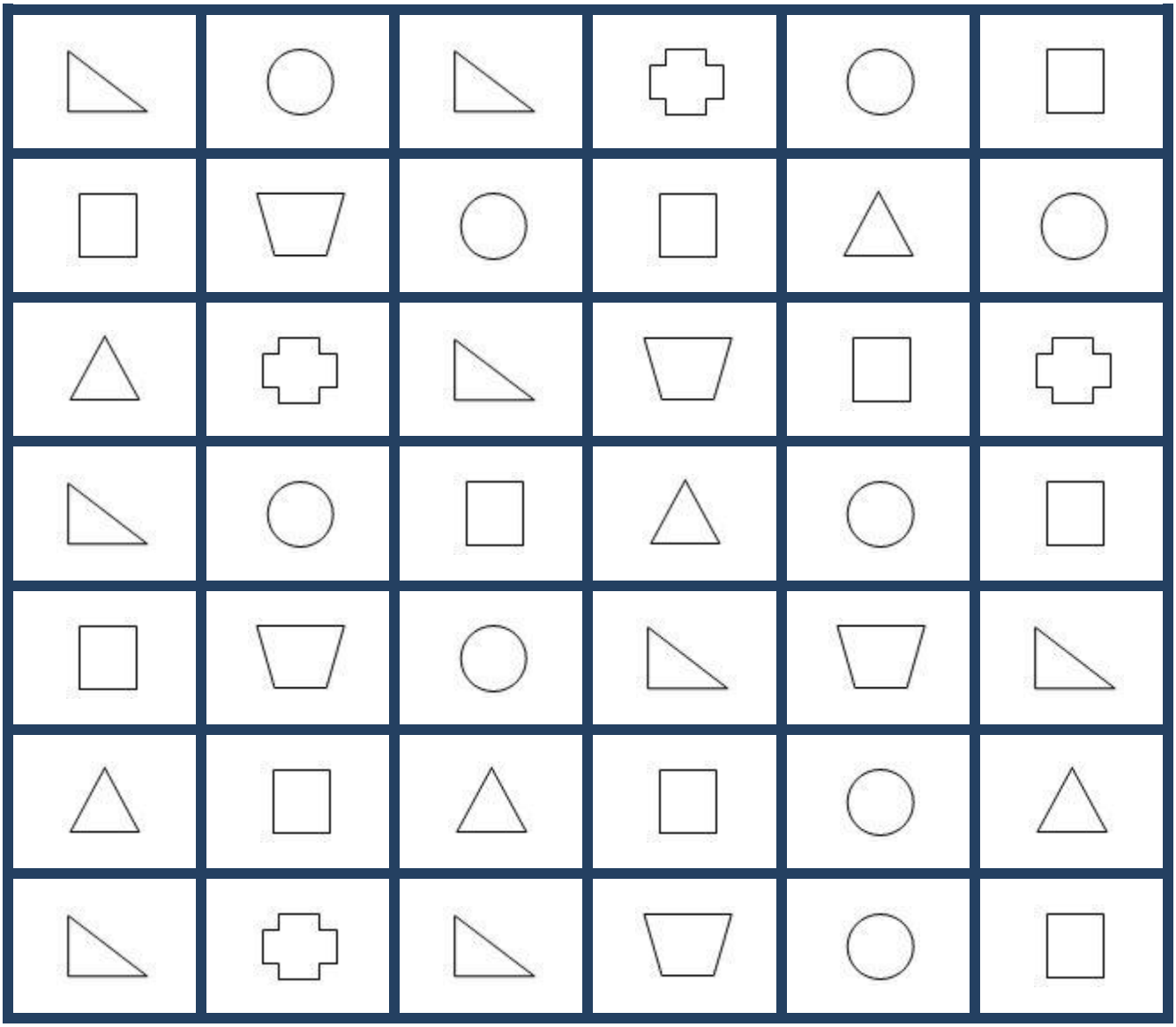

10	8	6	5	4	9

Kan du tælle hvor mange af hver figur?

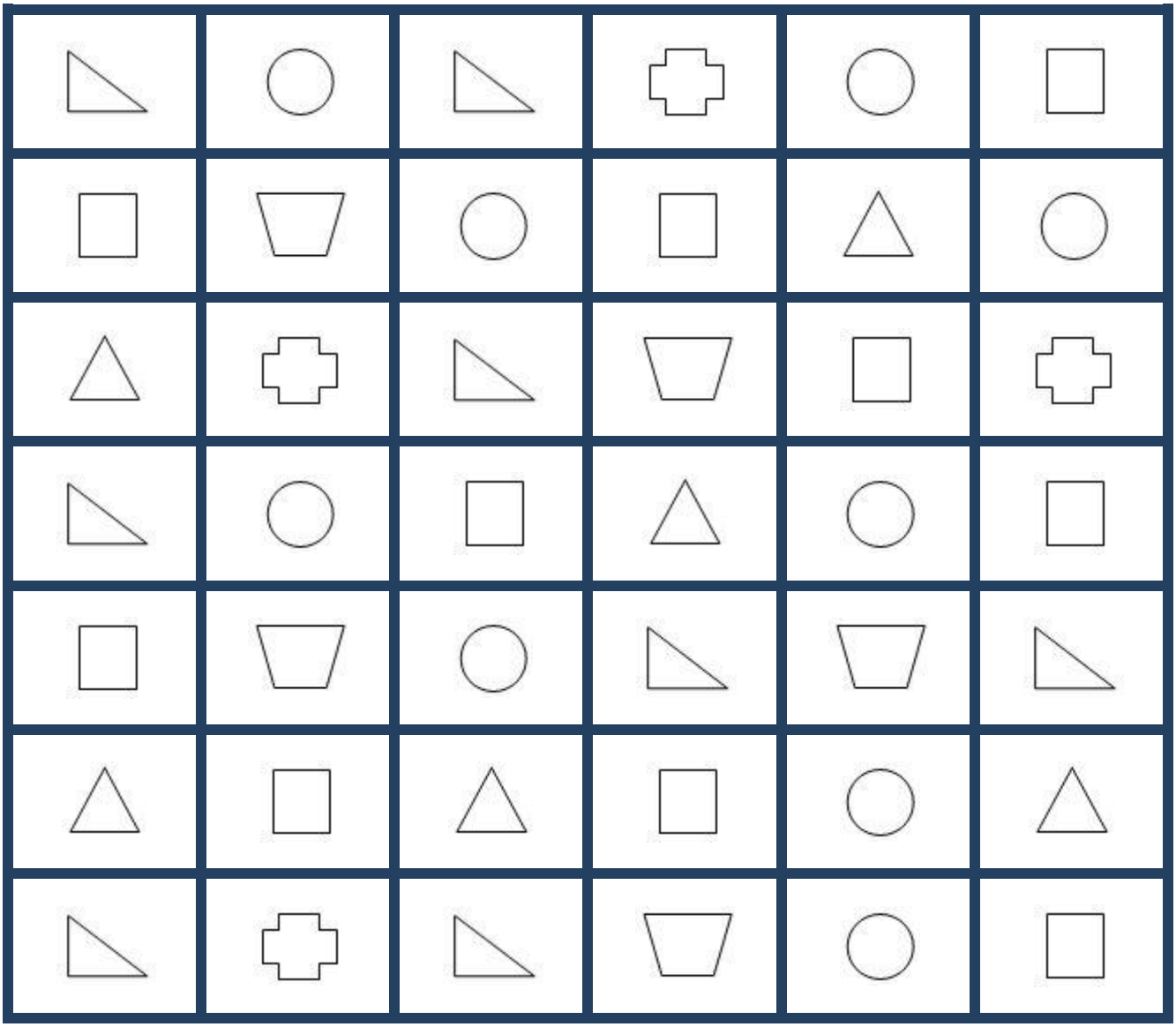

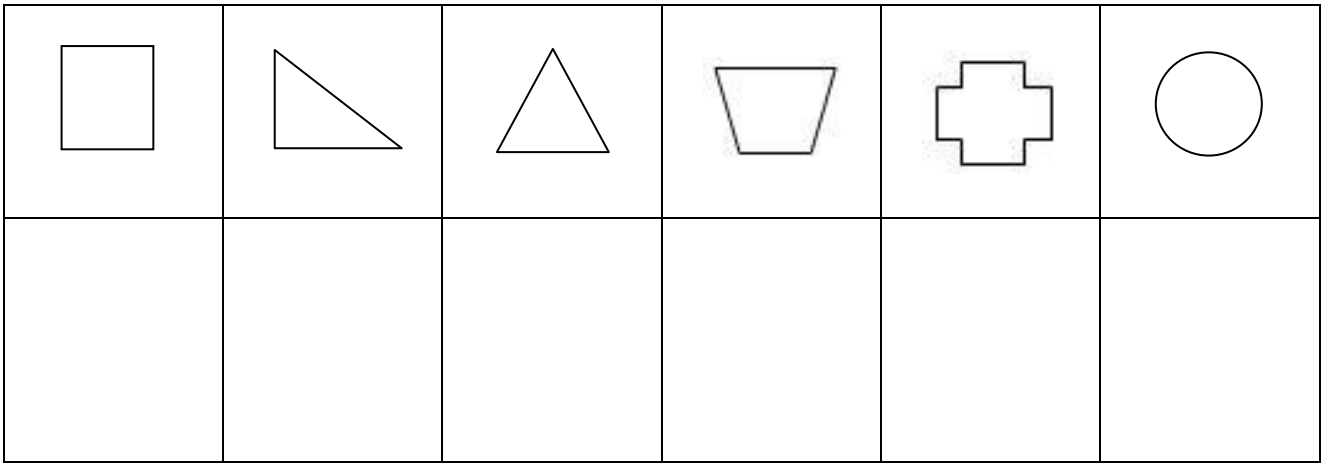

Kan du tælle hvor mange af hver figur? LØSNING

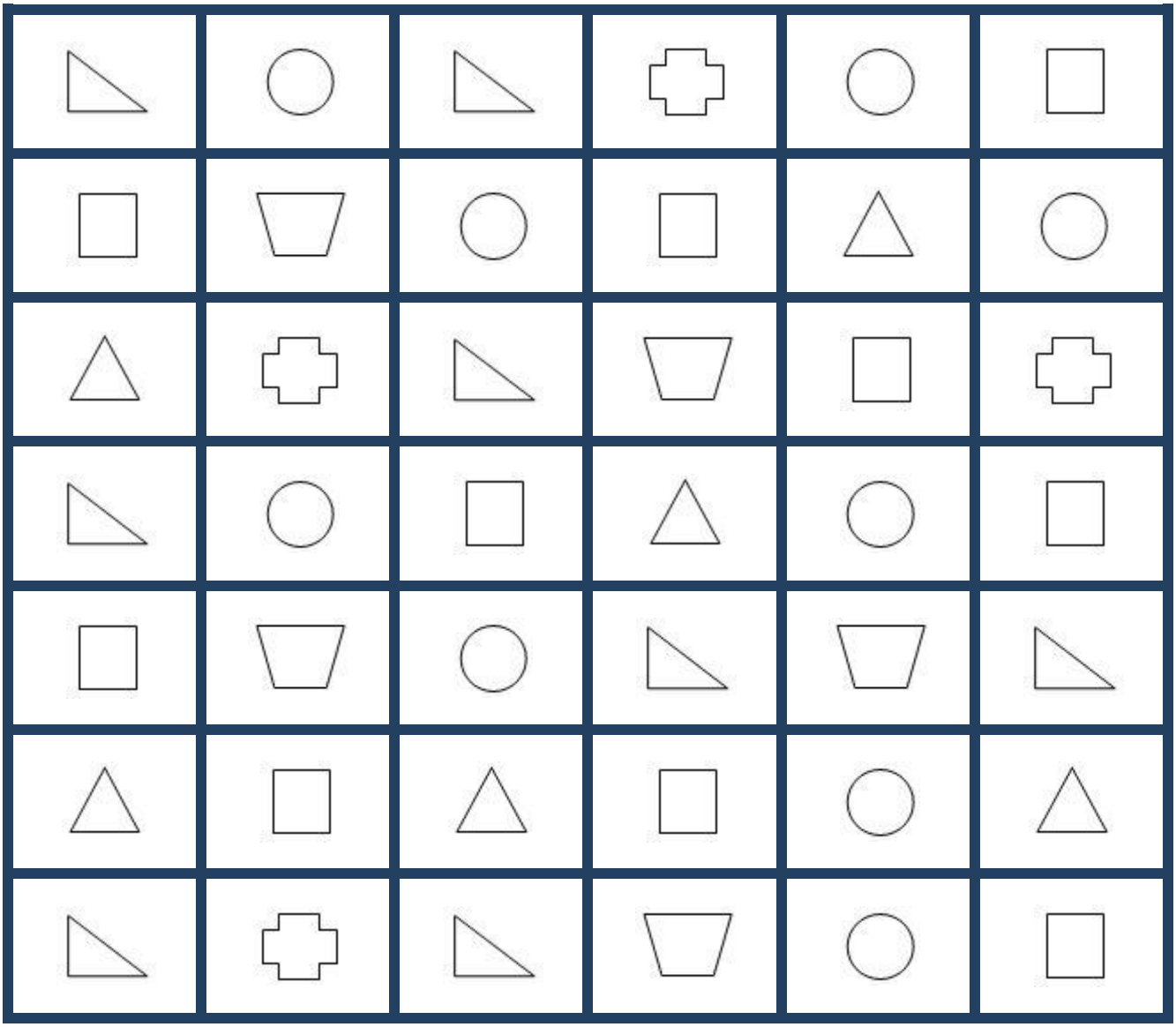

10	8	6	5	4	9

Kan du tælle hvor mange af hver figur?

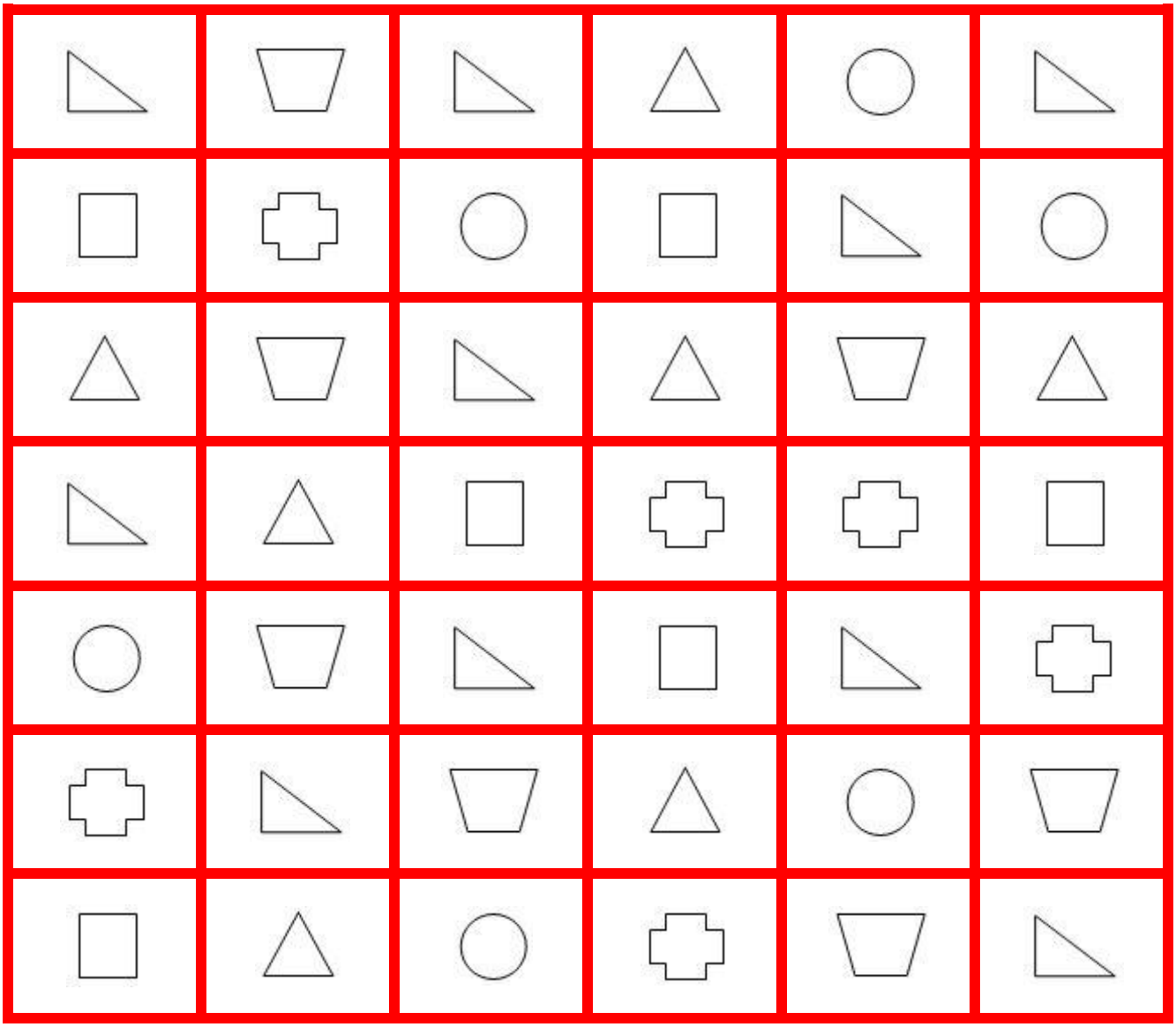

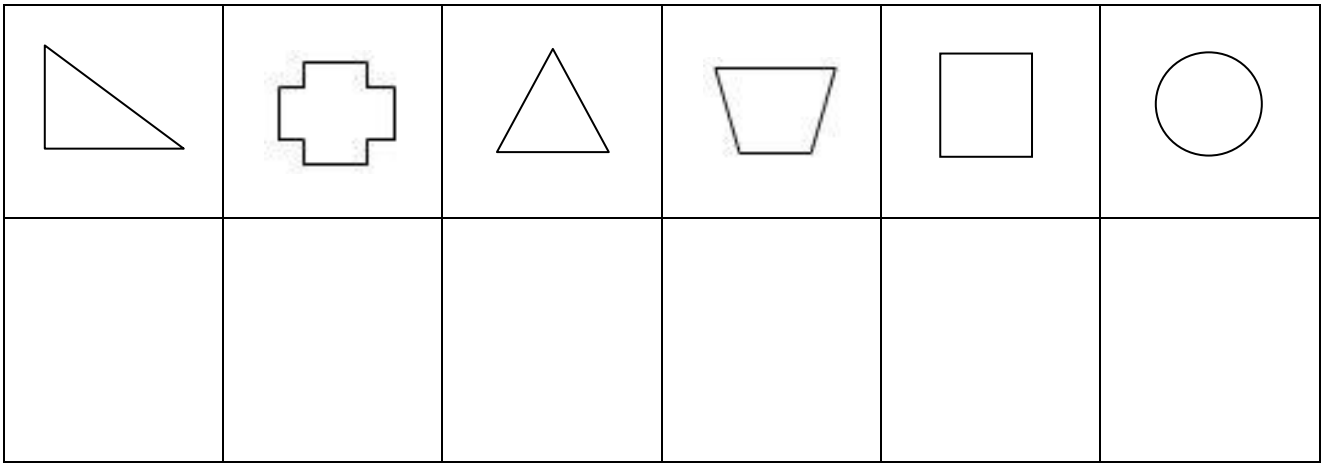

Kan du tælle hvor mange af hver figur? LØSNING

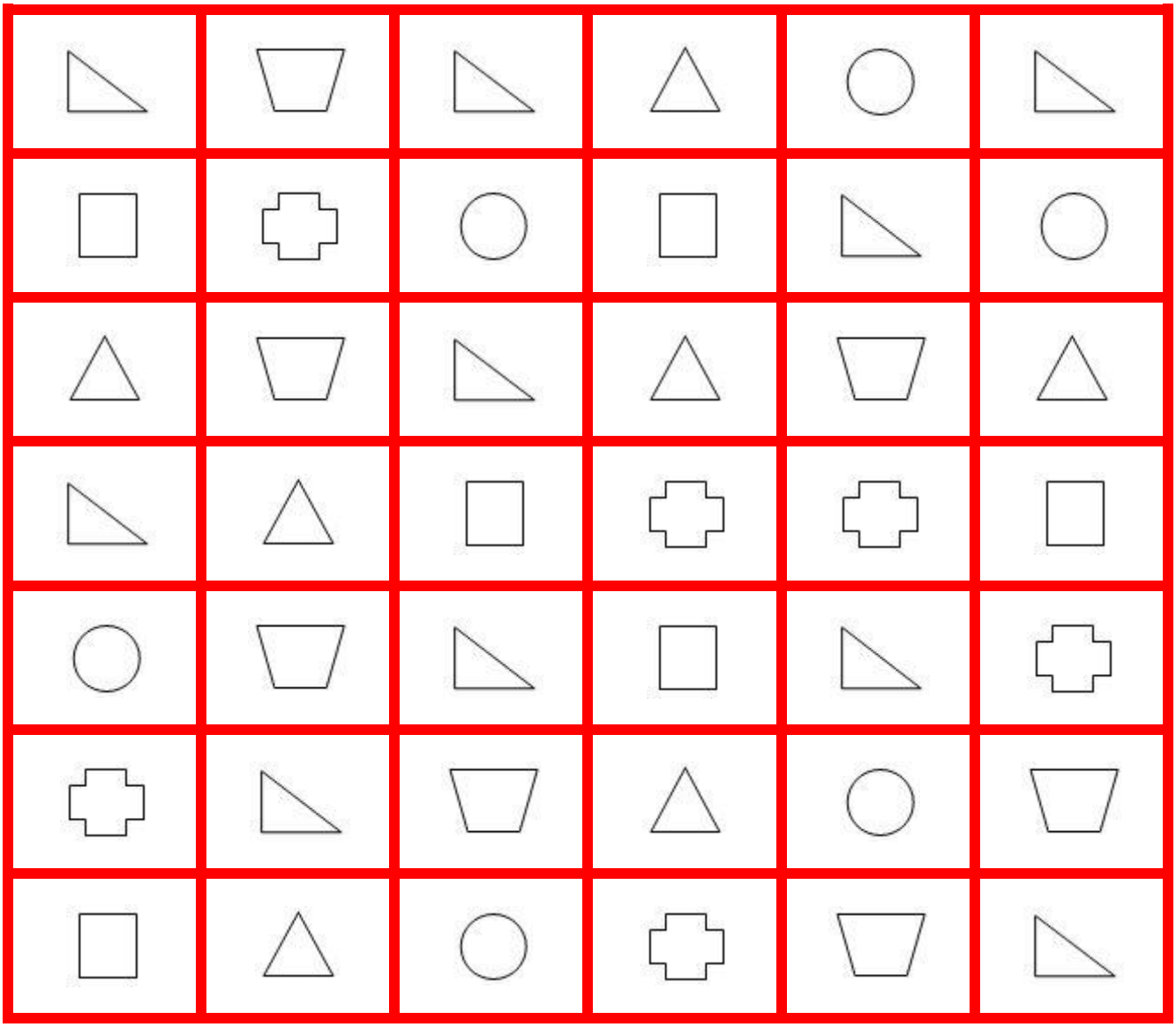

10	6	7	7	6	6

Kan du tælle hvor mange af hver figur?

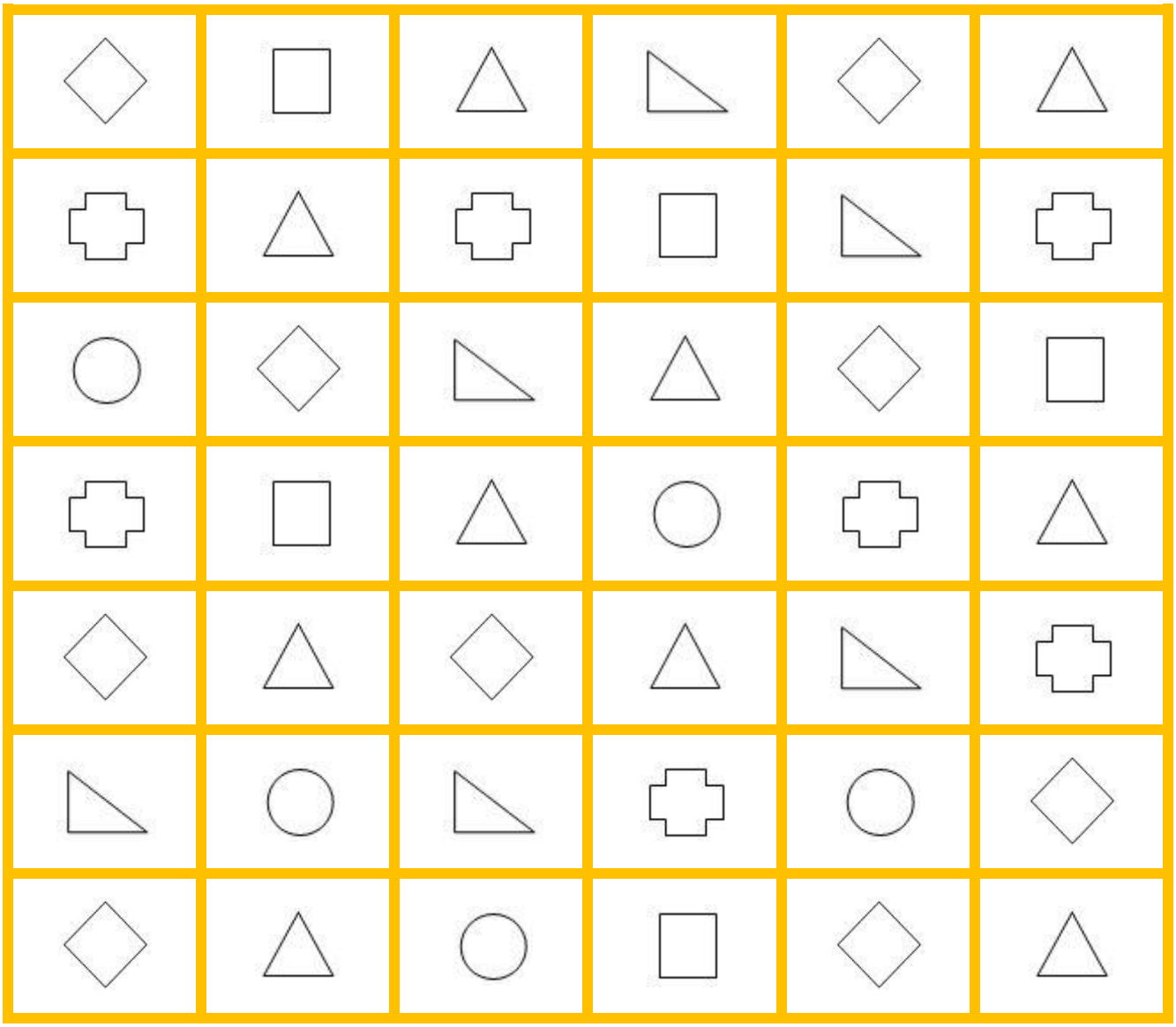

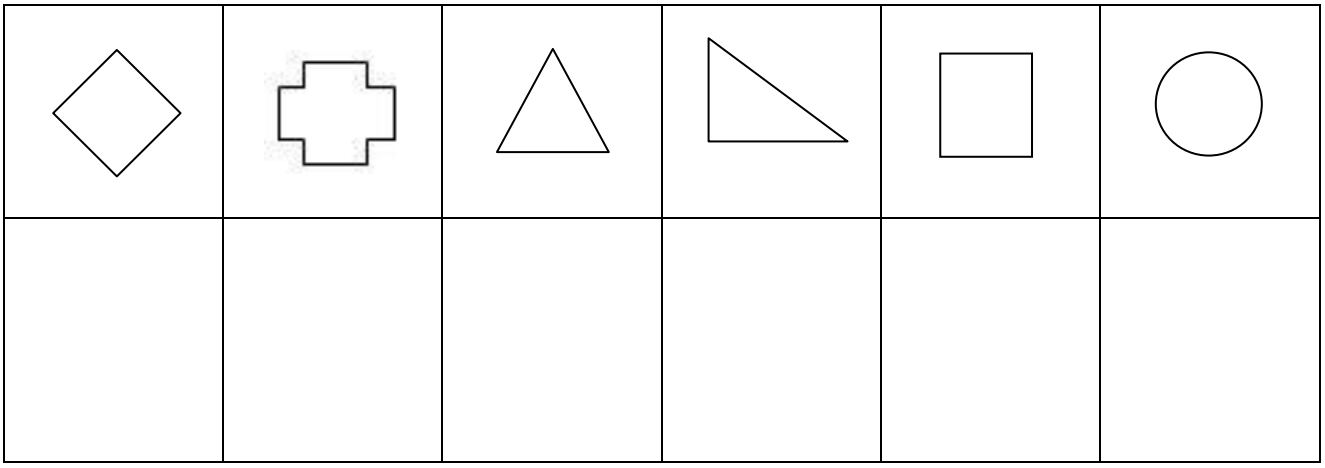

Kan du tælle hvor mange af hver figur? LØSNING

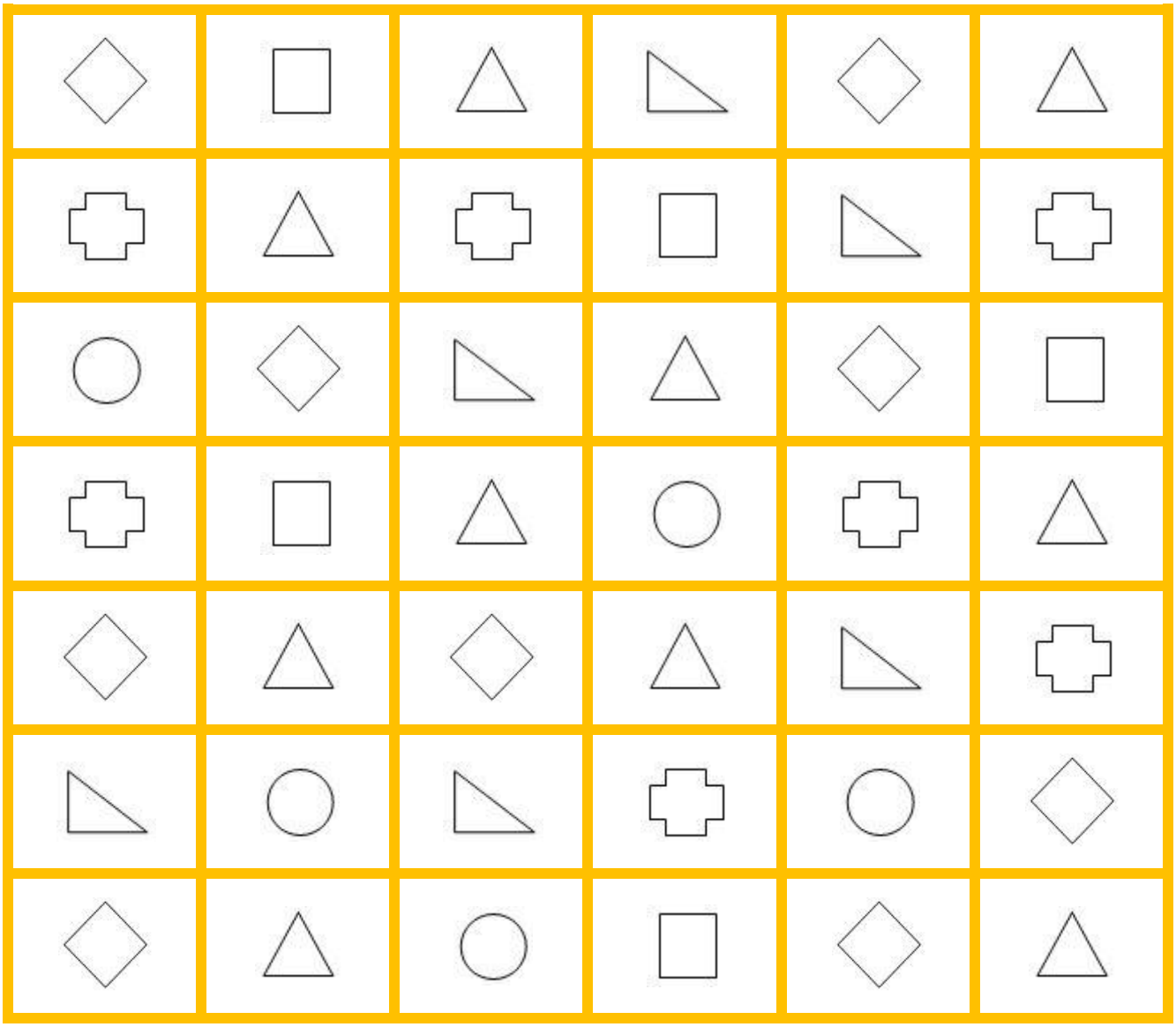

◇	✚	△	◺	□	○
9	7	10	6	5	5

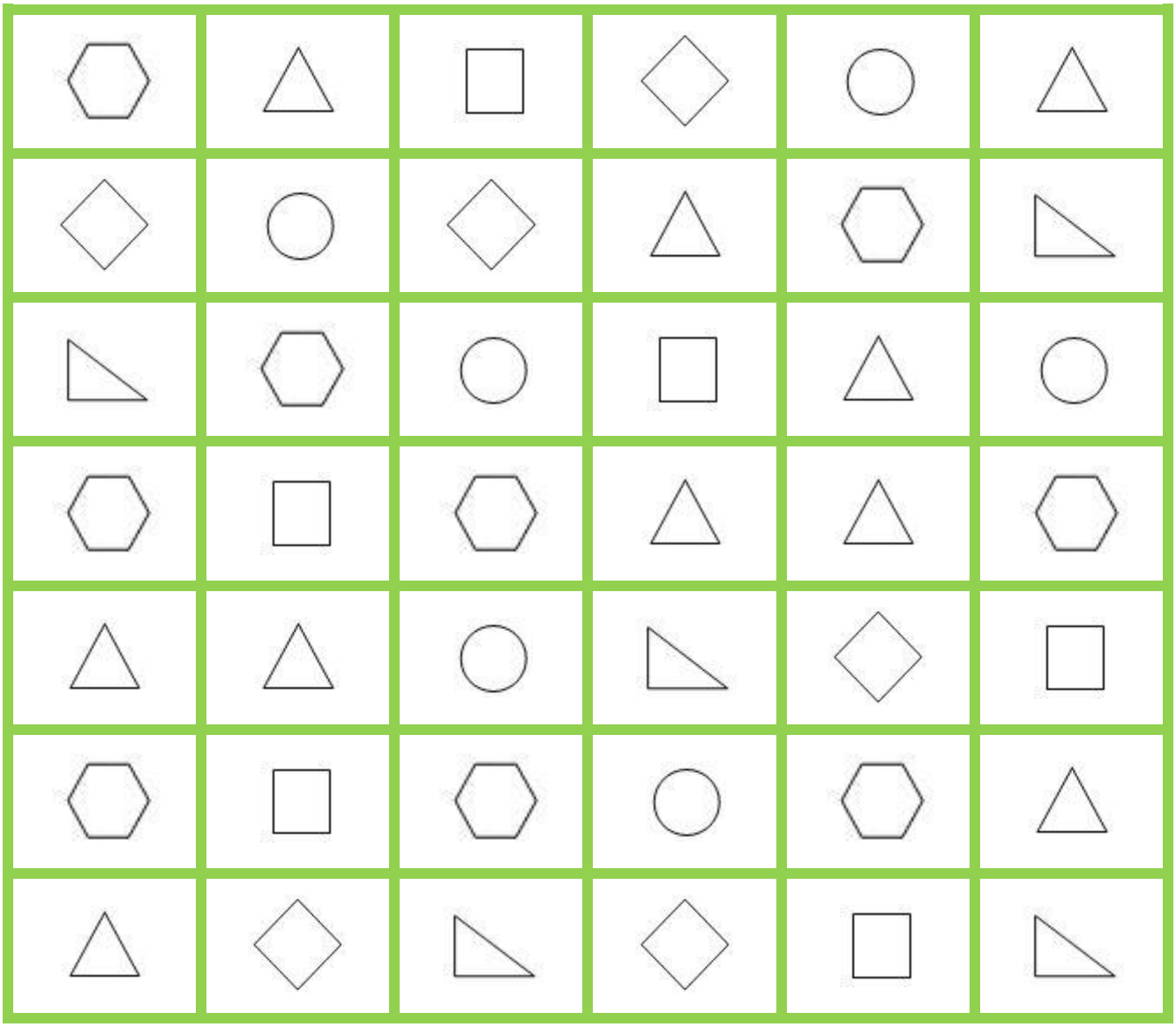

Kan du tælle hvor mange af hver figur?

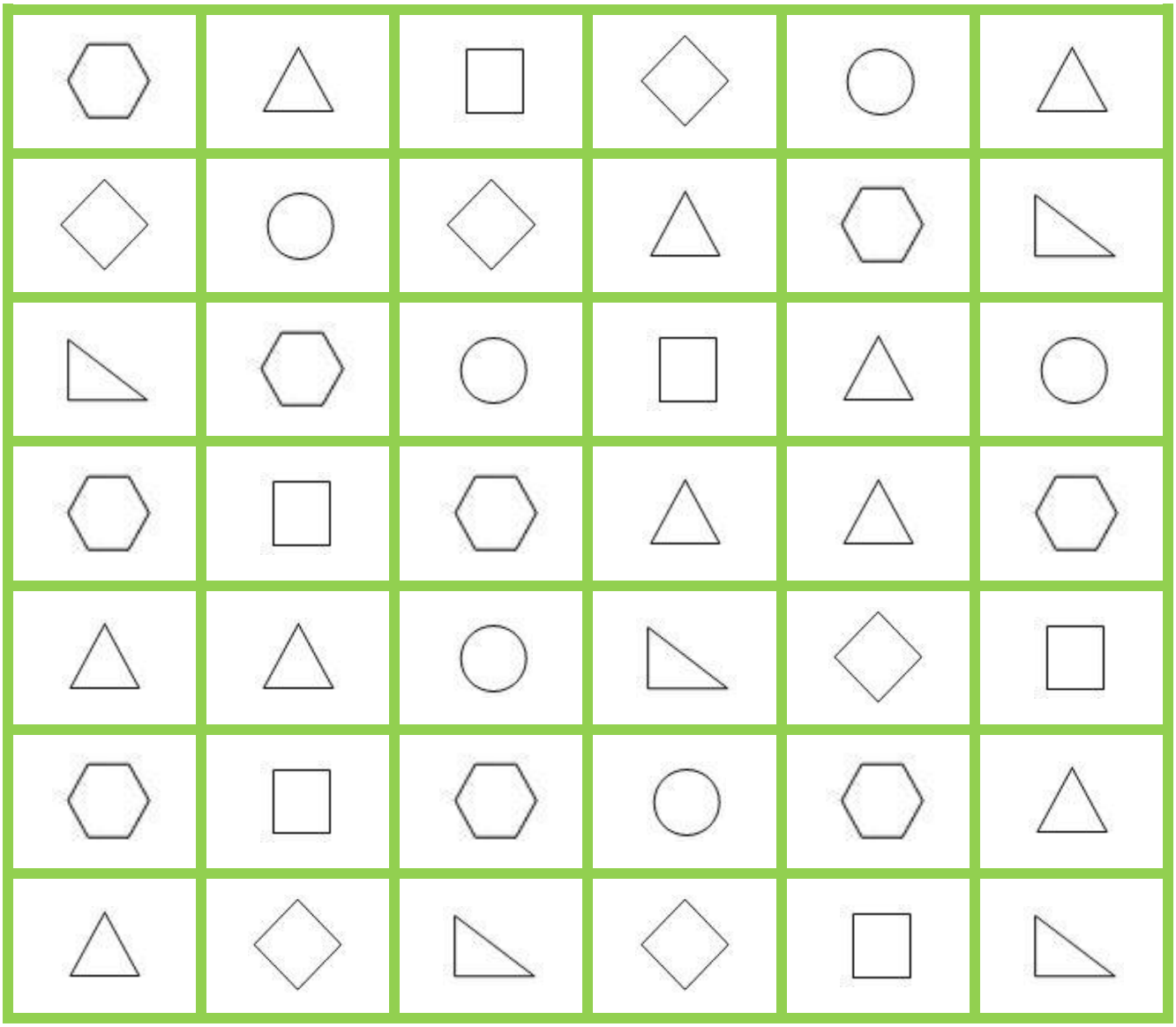

Kan du tælle hvor mange af hver figur? LØSNING

9	6	10	5	6	6