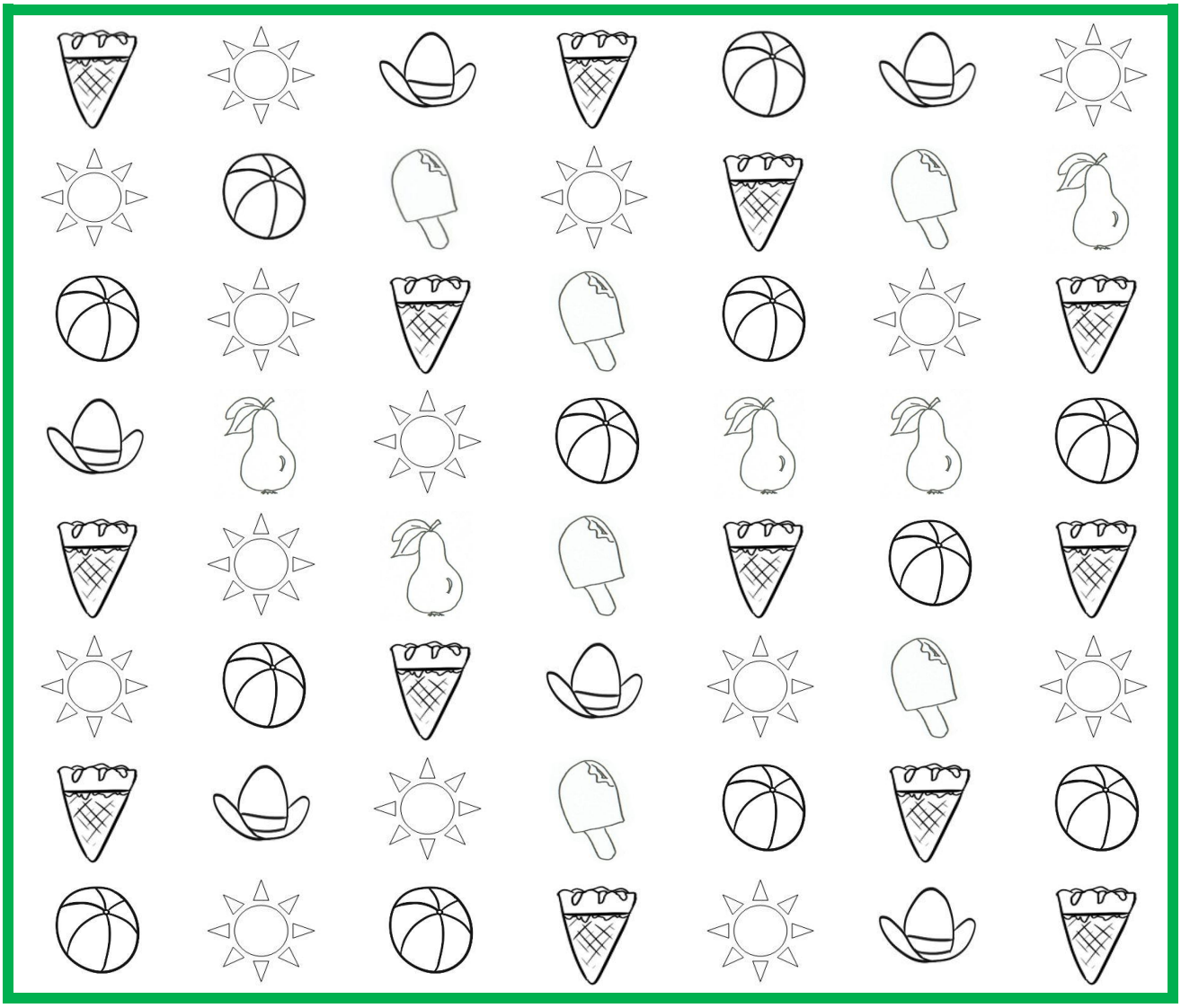

Kan du tælle hvor mange af hver figur?

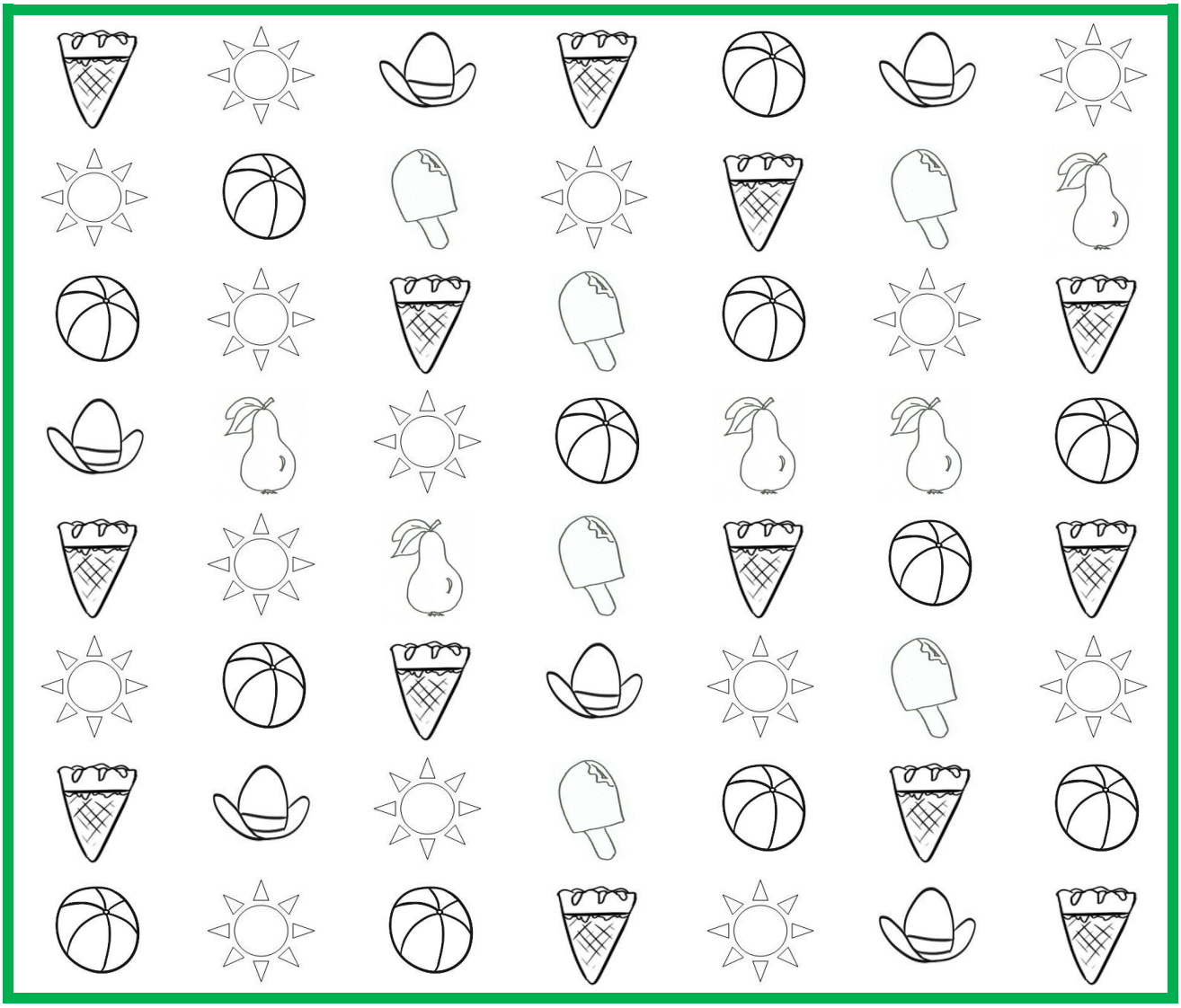

Kan du tælle hvor mange af hver figur?

12	6	13	6	5	14